Math 8-MLK Name_____ ID: 1

© 2017 Kuta Software LLC. All rights reserved.

Graphing Using Intercepts

Date_____ HW# 8____

(1) Graph each ODD problem by rewriting in Slope-Intercept Form.
(2) Graph each EVEN problem by finding the 'x' and 'y'--Intercepts.

1)

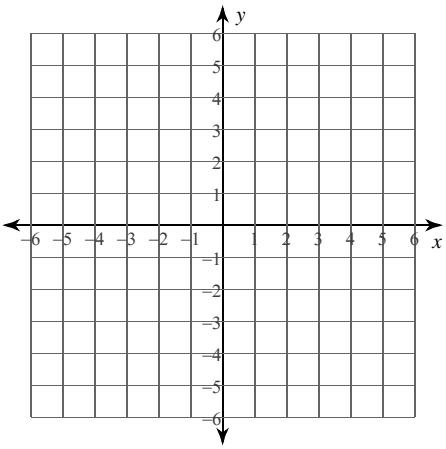

$3x + y = 5$

2)

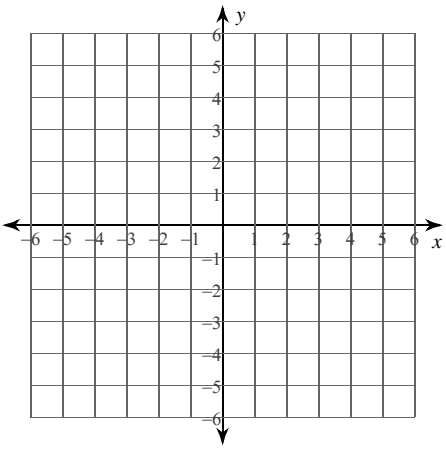

$4x + 3y = 9$

3)

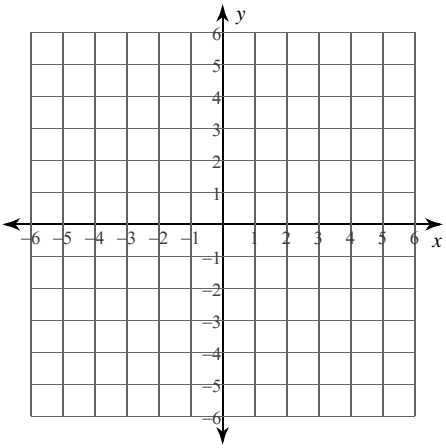

$x - 3y = 12$

4)

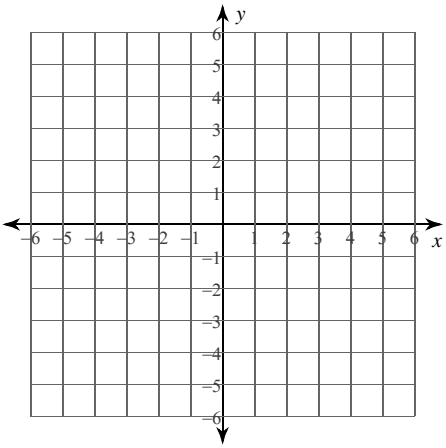

$x + y = 1$

5)

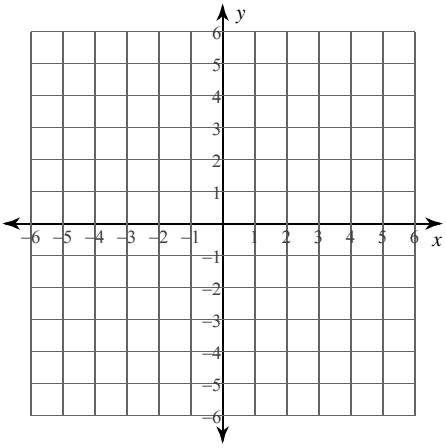

$7x - 3y = -6$

6)

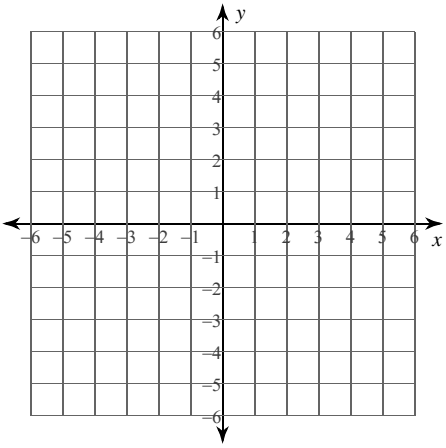

$x + 5y = -25$

© 2017 Kuta Software LLC. All rights reserved. Made with Infinite Algebra 1.

7)

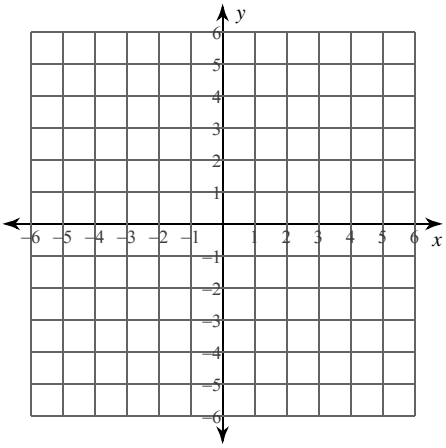

$5x + y = 5$

8)

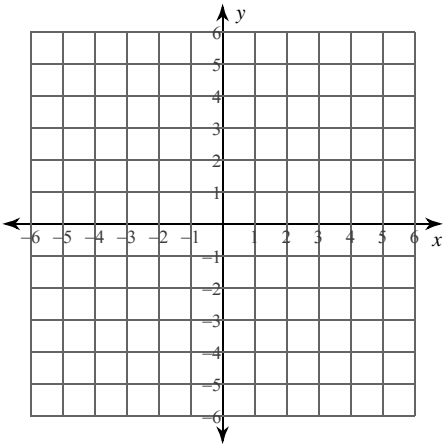

$y = -2$

9)

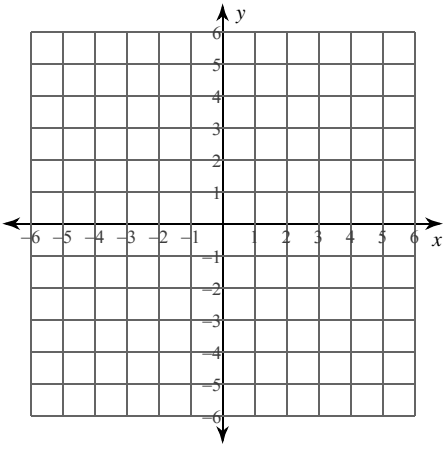

$y = -1$

10)

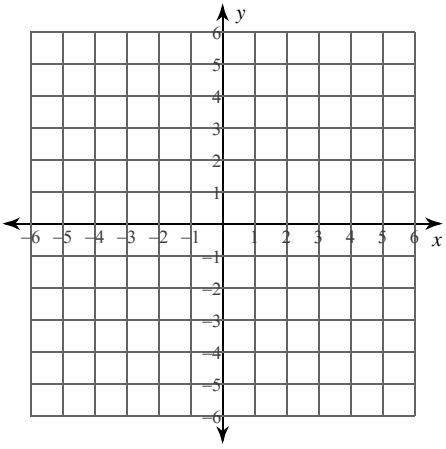

$7x - 5y = 25$

11)

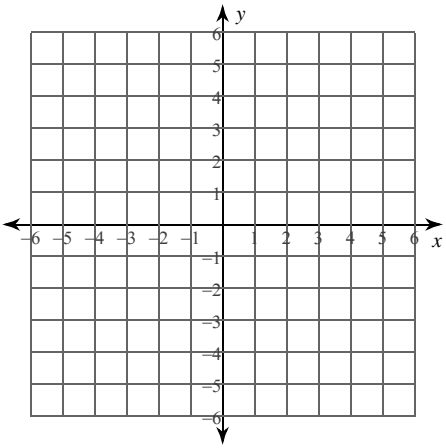

$2x - y = -2$

12)

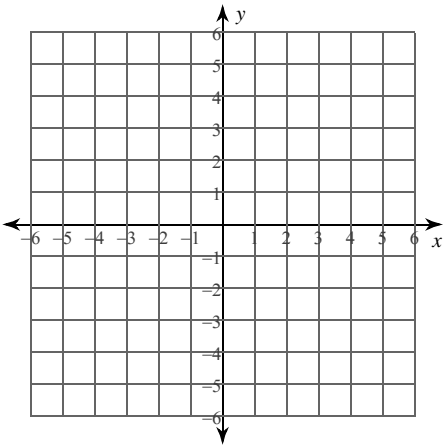

$3x - 2y = -4$

© 2017 Kuta Software LLC. All rights reserved. Made with Infinite Algebra 1.

Math 8-MLK Name_____ ID: 2

© 2017 Kuta Software LLC. All rights reserved.

Graphing Using Intercepts

Date_____ HW# 8____

(1) Graph each ODD problem by rewriting in Slope-Intercept Form.
(2) Graph each EVEN problem by finding the 'x' and 'y'--Intercepts.

1)

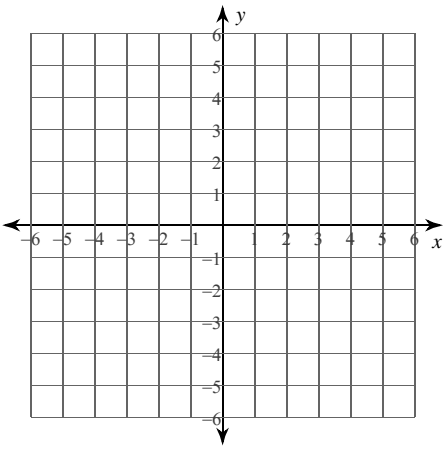

$x = 5$

2)

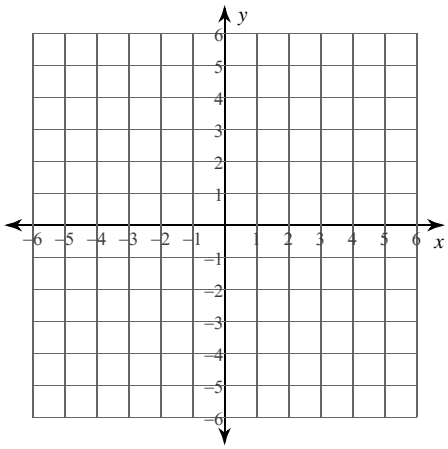

$5x - 4y = 8$

3)

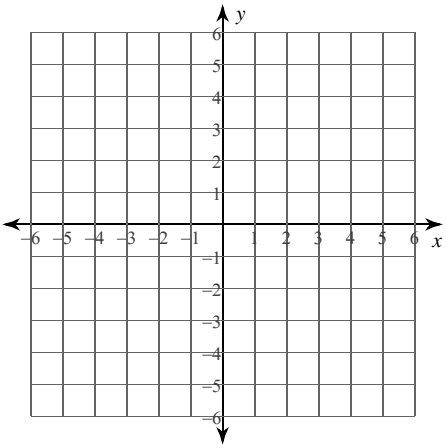

$5x + 2y = -10$

4)

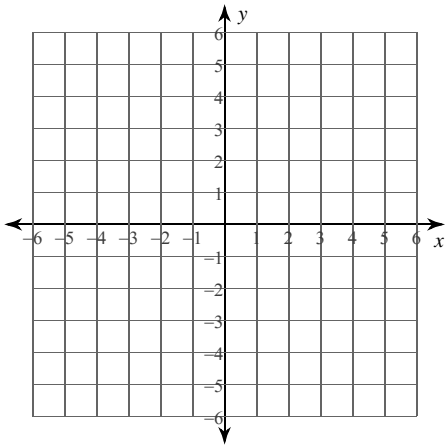

$2x - y = -4$

5)

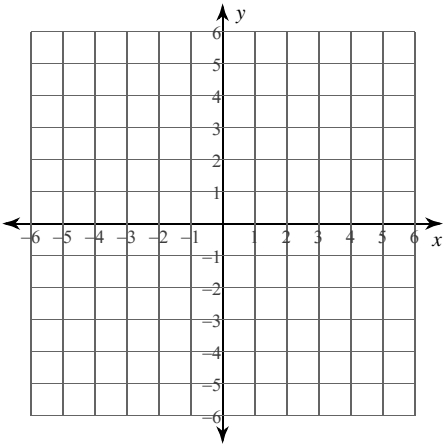

$x - y = -5$

6)

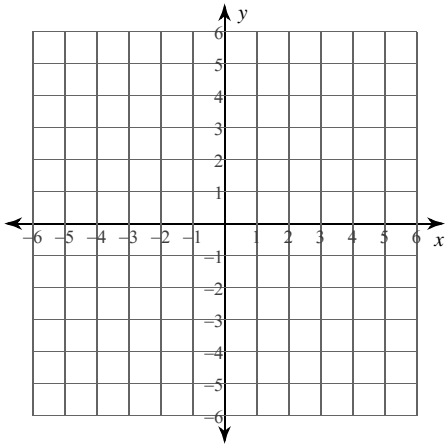

$y = 3$

© 2017 Kuta Software LLC. All rights reserved. Made with Infinite Algebra 1.

7)

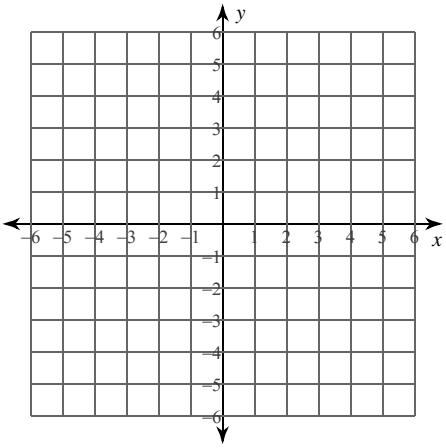

$x - 2y = 6$

8)

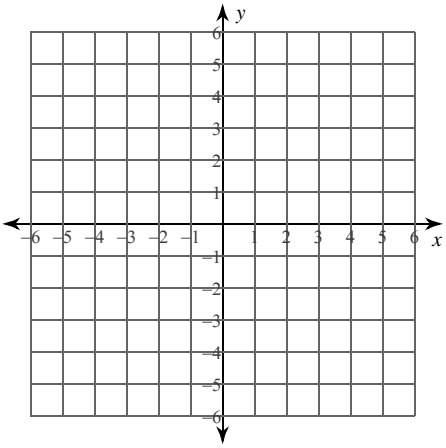

$x + y = 0$

9)

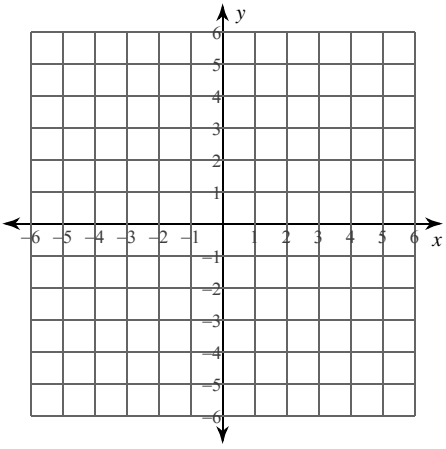

$x + 2y = -8$

10)

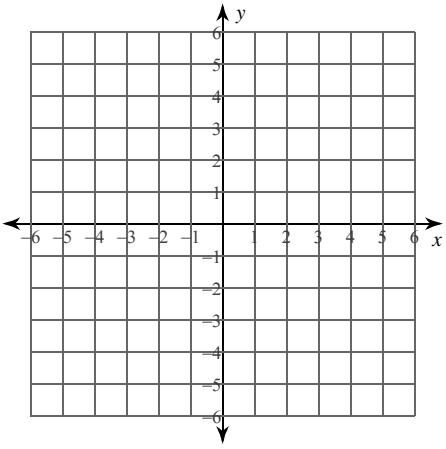

$8x - 3y = 15$

11)

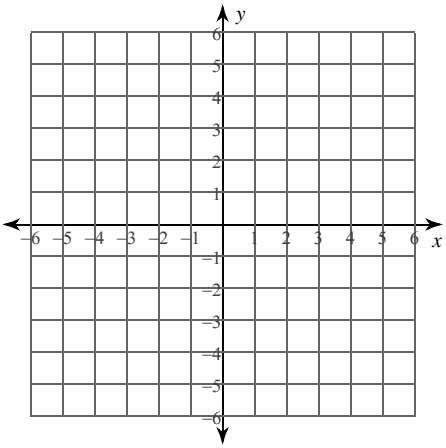

$x + 2y = 2$

12)

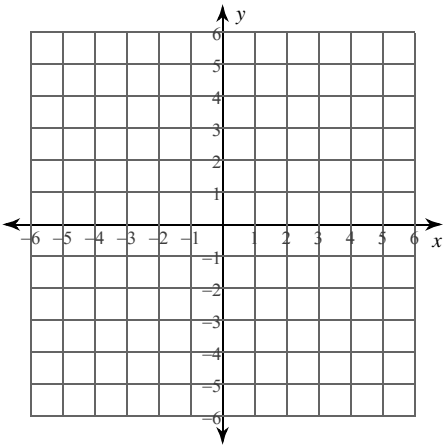

$x = -4$

© 2017 Kuta Software LLC. All rights reserved. Made with Infinite Algebra 1.

Math 8-MLK Name_____ ID: 3

© 2017 Kuta Software LLC. All rights reserved.

Graphing Using Intercepts

Date_____ HW# 8____

(1) Graph each ODD problem by rewriting in Slope-Intercept Form.
(2) Graph each EVEN problem by finding the 'x' and 'y'--Intercepts.

1)

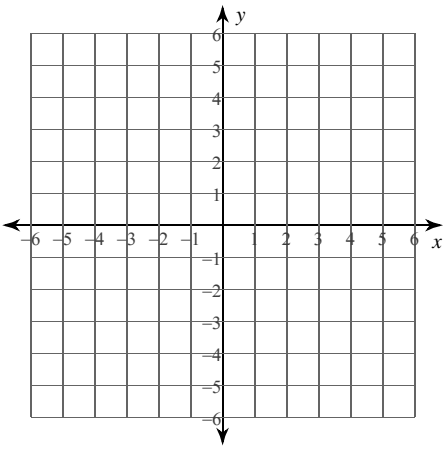

$2x - y = -4$

2)

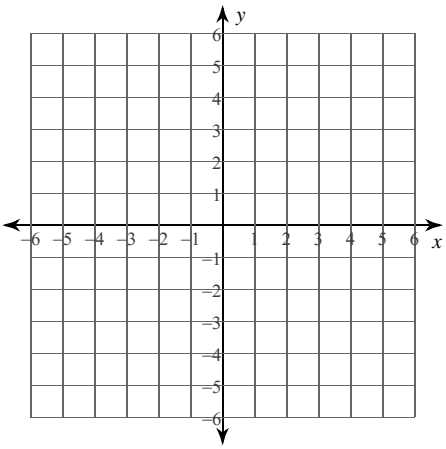

$3x - 2y = 10$

3)

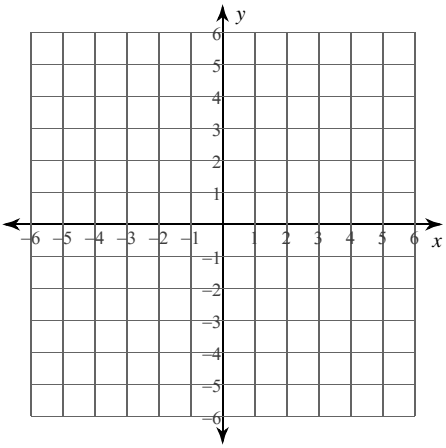

$4x - 5y = -20$

4)

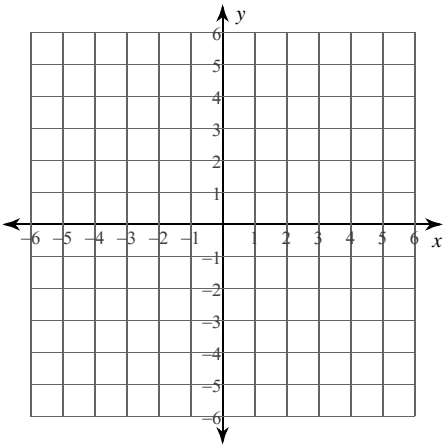

$7x + 2y = 8$

5)

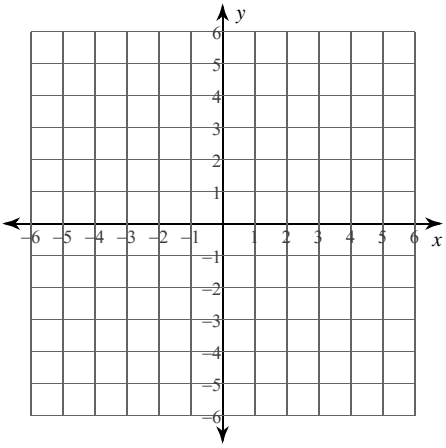

$3x - 4y = 0$

6)

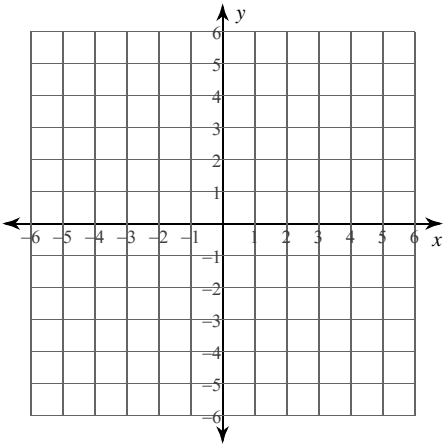

$4x - y = -1$

© 2017 Kuta Software LLC. All rights reserved. Made with Infinite Algebra 1.

7)

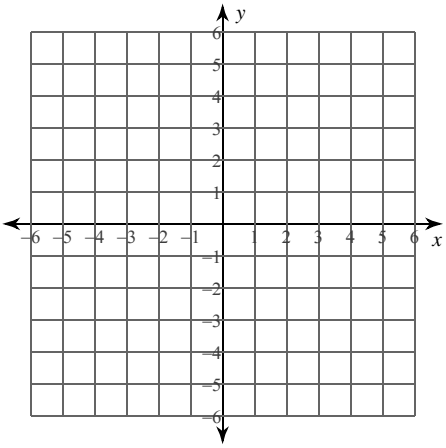

$2x - y = 5$

8)

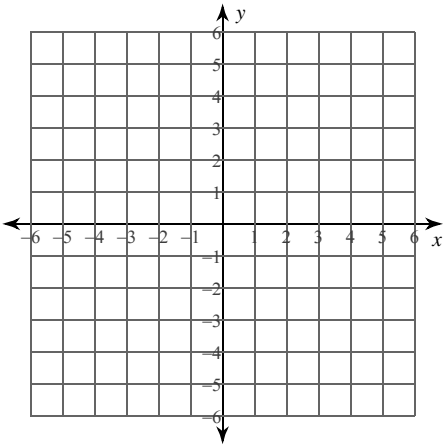

$x + y = 4$

9)

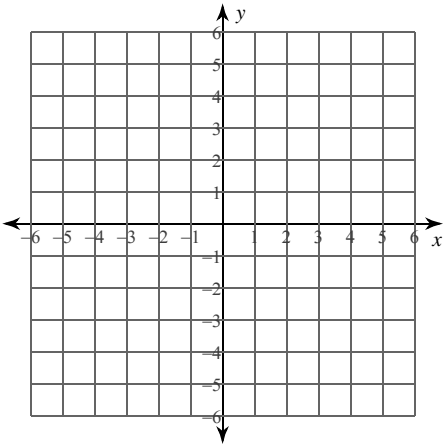

$4x - y = -3$

10)

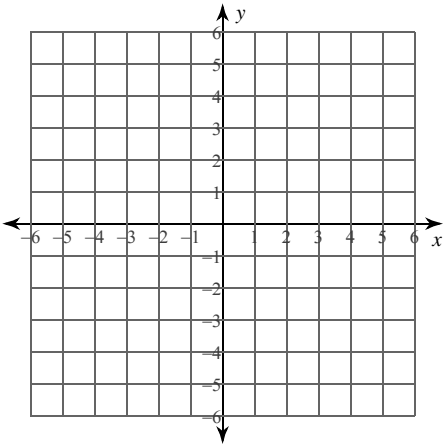

$x - 3y = -12$

11)

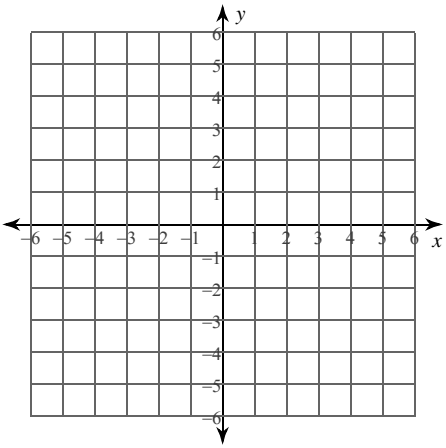

$x + 2y = 4$

12)

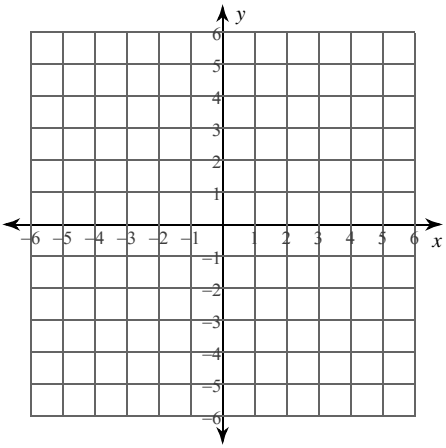

$8x - 3y = -15$

© 2017 Kuta Software LLC. All rights reserved. Made with Infinite Algebra 1.

Math 8-MLK Name_____ ID: 4

© 2017 Kuta Software LLC. All rights reserved.

Graphing Using Intercepts

Date_____ HW# 8____

(1) Graph each ODD problem by rewriting in Slope-Intercept Form.
(2) Graph each EVEN problem by finding the 'x' and 'y'--Intercepts.

1)

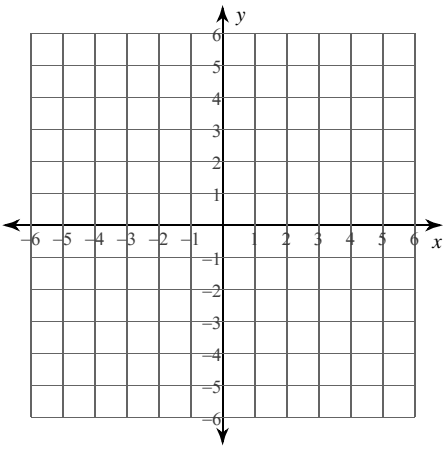

$x - y = 1$

2)

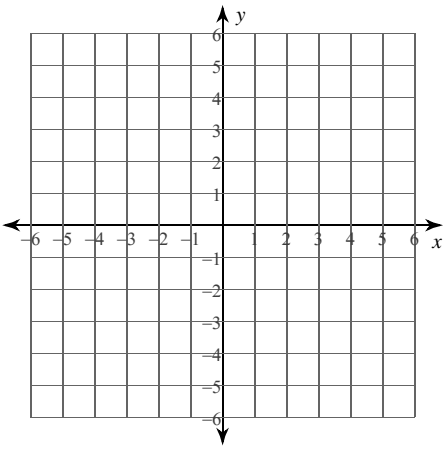

$10x - 3y = 15$

3)

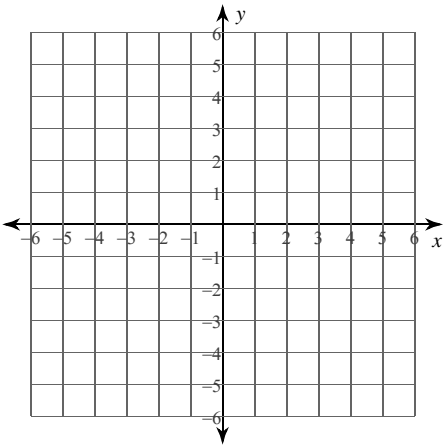

$x - 2y = -2$

4)

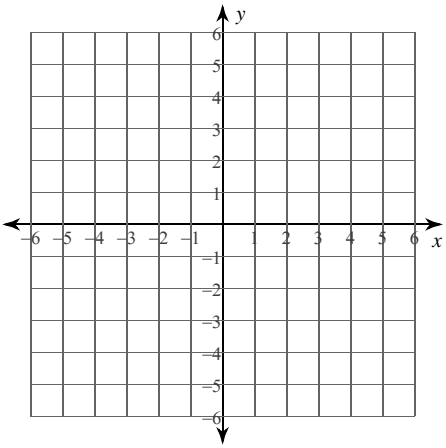

$x - 2y = 4$

5)

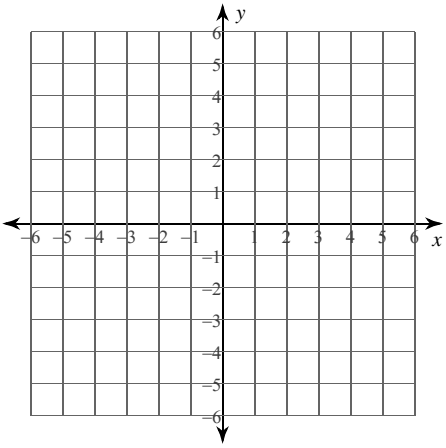

$x - 4y = 12$

6)

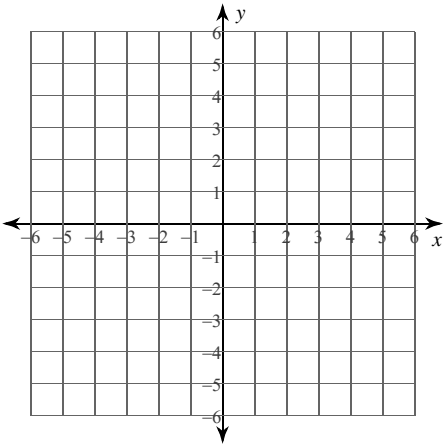

$5x - 2y = 0$

© 2017 Kuta Software LLC. All rights reserved. Made with Infinite Algebra 1.

7)

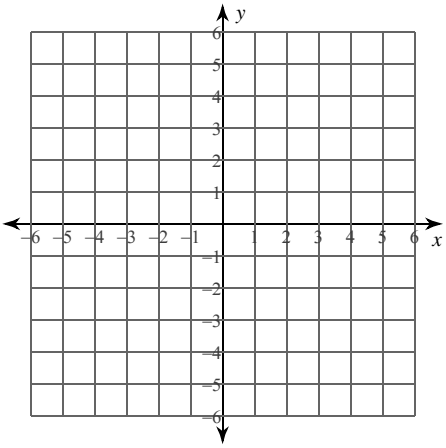

$7x - 5y = -20$

8)

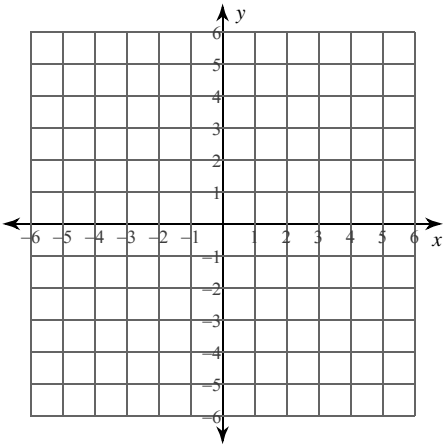

$3x + 4y = 8$

9)

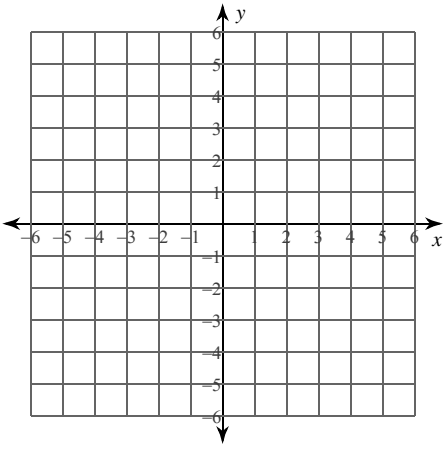

$3x + y = -4$

10)

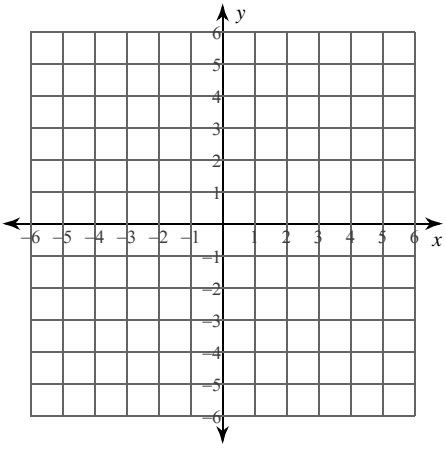

$3x + 2y = 8$

11)

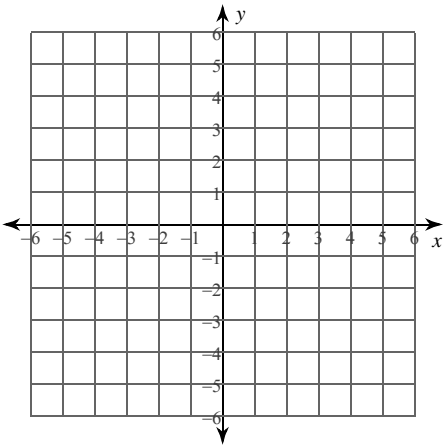

$3x + 5y = -20$

12)

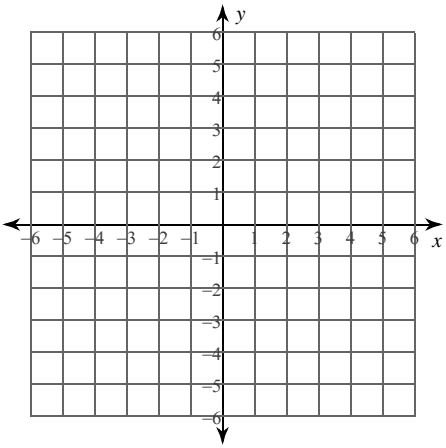

$x - 2y = -10$

© 2017 Kuta Software LLC. All rights reserved. Made with Infinite Algebra 1.

Math 8-MLK Name_____ ID: 5

© 2017 Kuta Software LLC. All rights reserved.

Graphing Using Intercepts

Date_____ HW# 8____

(1) Graph each ODD problem by rewriting in Slope-Intercept Form.
(2) Graph each EVEN problem by finding the 'x' and 'y'--Intercepts.

1)

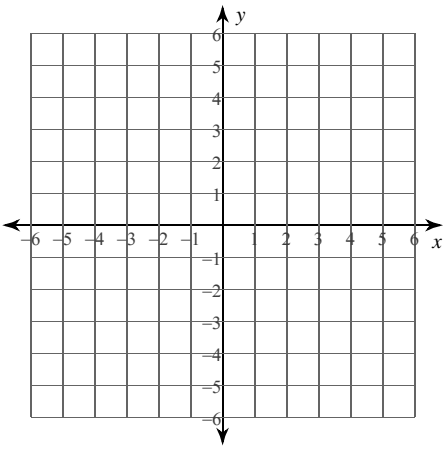

$9x - 5y = -25$

2)

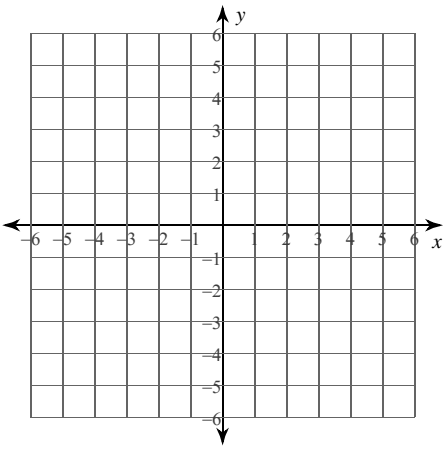

$x - 3y = -12$

3)

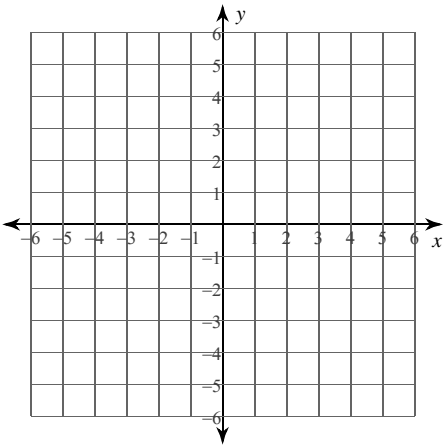

$x + 2y = 2$

4)

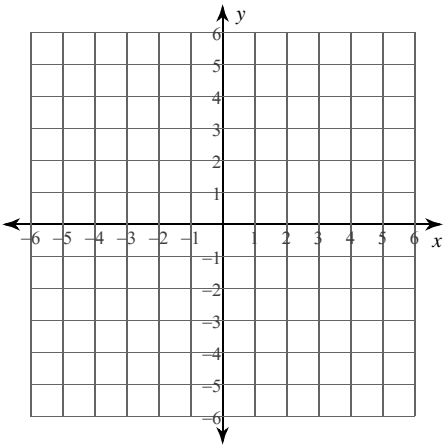

$x + y = -3$

5)

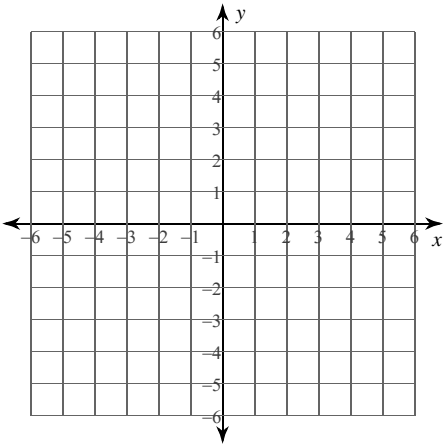

$x - 3y = 6$

6)

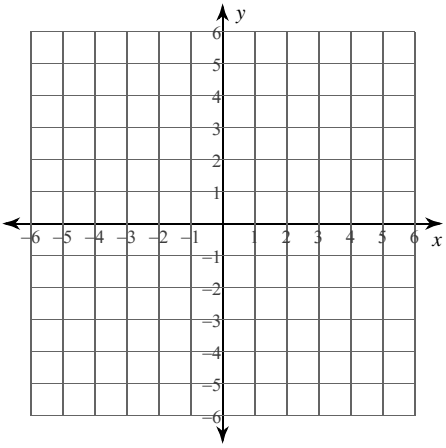

$x + y = 1$

© 2017 Kuta Software LLC. All rights reserved. Made with Infinite Algebra 1.

7)

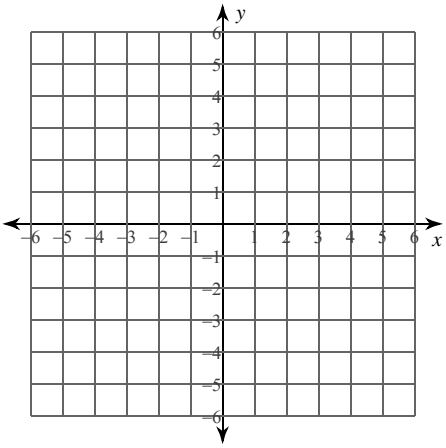

$2x + y = 5$

8)

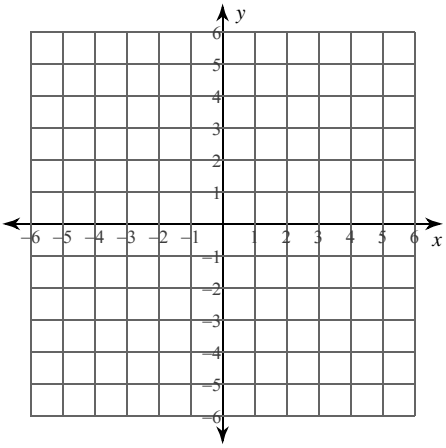

$y = 2$

9)

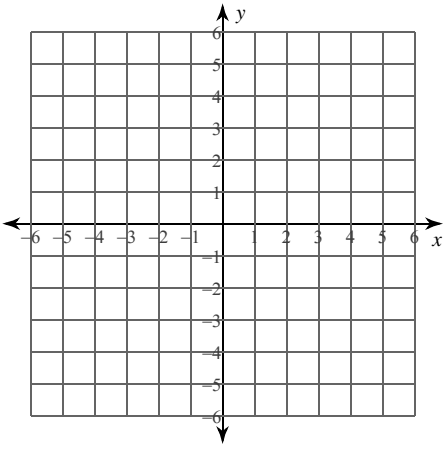

$3x - 4y = 0$

10)

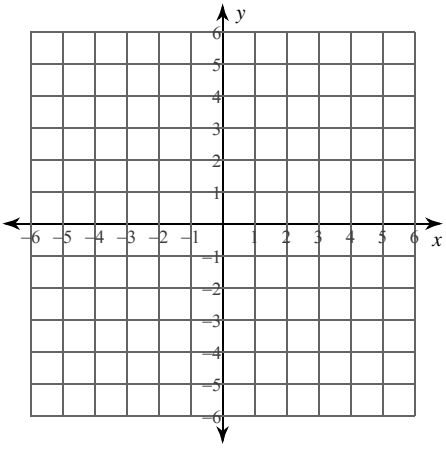

$7x + 2y = 10$

11)

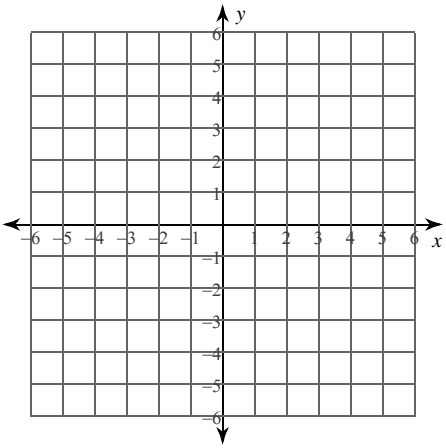

$x - y = -2$

12)

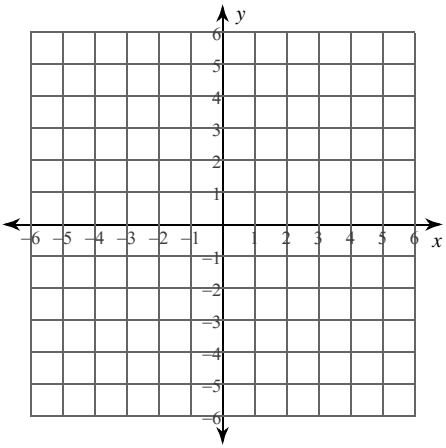

$y = -4$

© 2017 Kuta Software LLC. All rights reserved. Made with Infinite Algebra 1.

Math 8-MLK Name_____ ID: 6

© 2017 Kuta Software LLC. All rights reserved.

Graphing Using Intercepts

Date_____ HW# 8____

(1) Graph each ODD problem by rewriting in Slope-Intercept Form.
(2) Graph each EVEN problem by finding the 'x' and 'y'--Intercepts.

1)

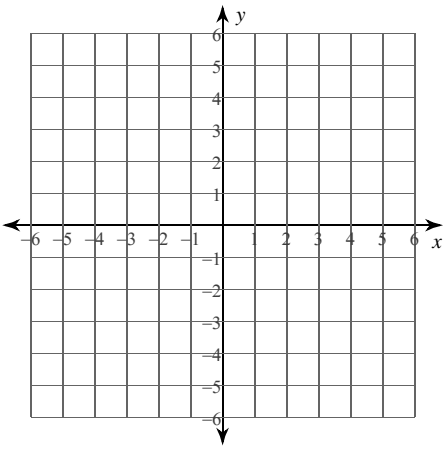

$4x - 3y = 12$

2)

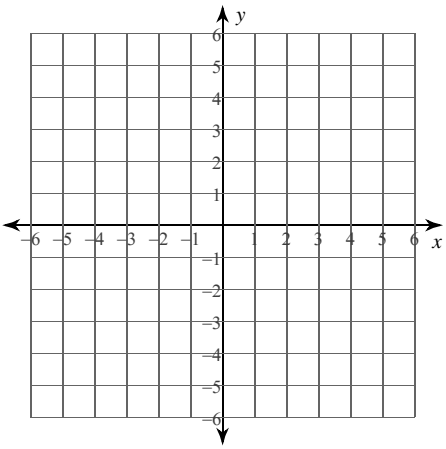

$x - 5y = -5$

3)

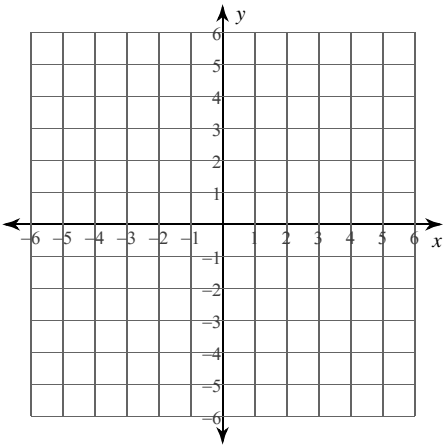

$4x - 5y = -15$

4)

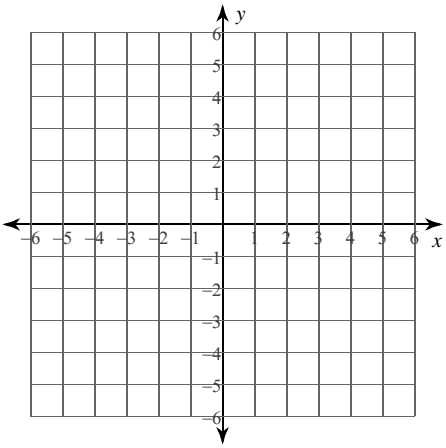

$7x - 2y = 8$

5)

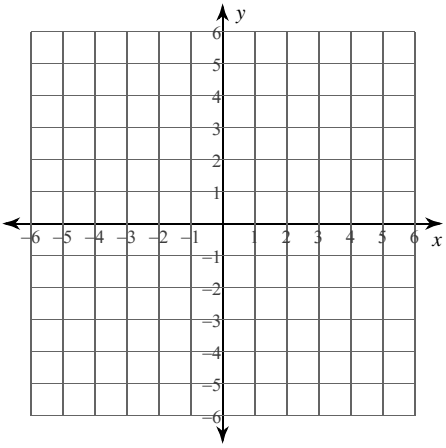

$x + y = 4$

6)

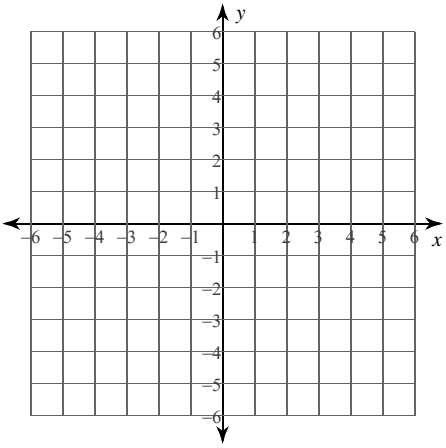

$2x - y = 1$

© 2017 Kuta Software LLC. All rights reserved. Made with Infinite Algebra 1.

7)

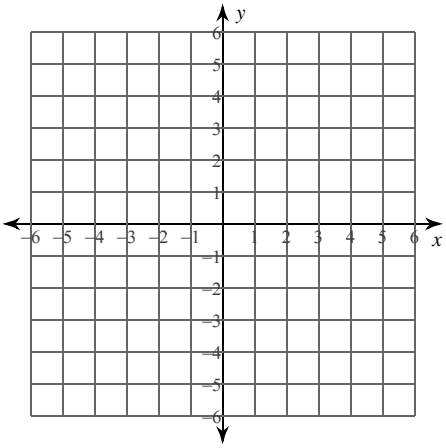

$x + 4y = -12$

8)

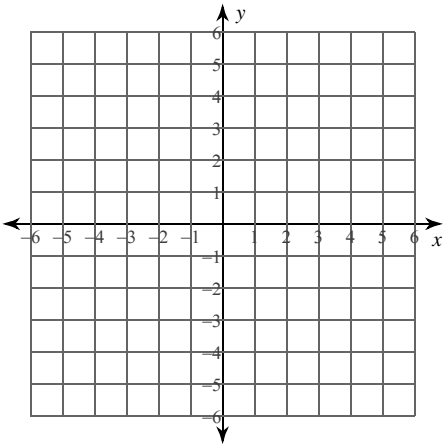

$2x - y = -4$

9)

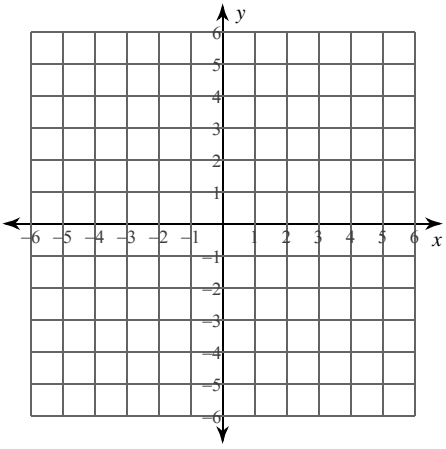

$10x + y = 5$

10)

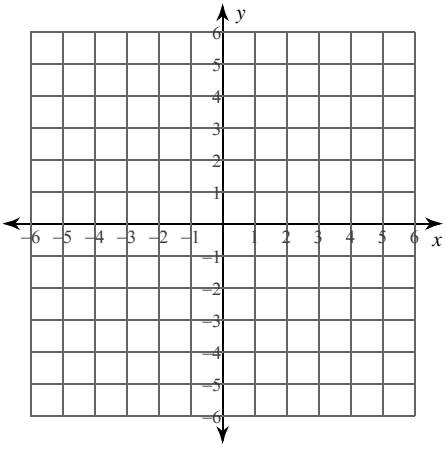

$3x + 4y = -8$

11)

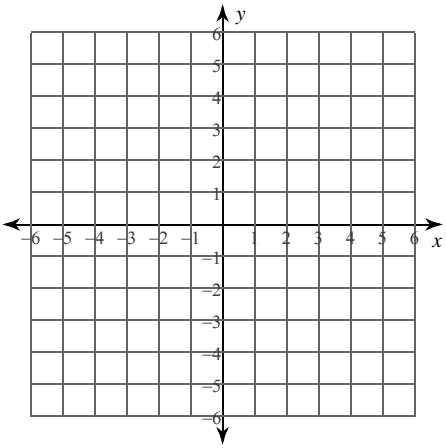

$x + 2y = -4$

12)

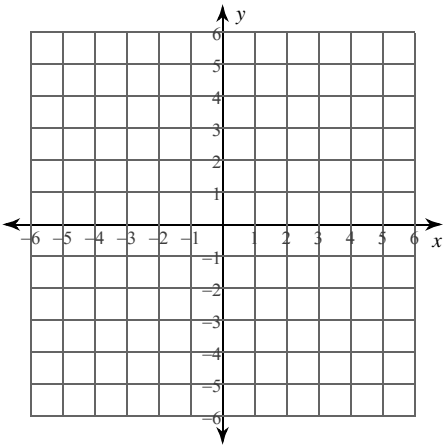

$x + y = -5$

© 2017 Kuta Software LLC. All rights reserved. Made with Infinite Algebra 1.

Math 8-MLK Name_____ ID: 7

© 2017 Kuta Software LLC. All rights reserved.

Graphing Using Intercepts

Date_____ HW# 8____

(1) Graph each ODD problem by rewriting in Slope-Intercept Form.
(2) Graph each EVEN problem by finding the 'x' and 'y'--Intercepts.

1)

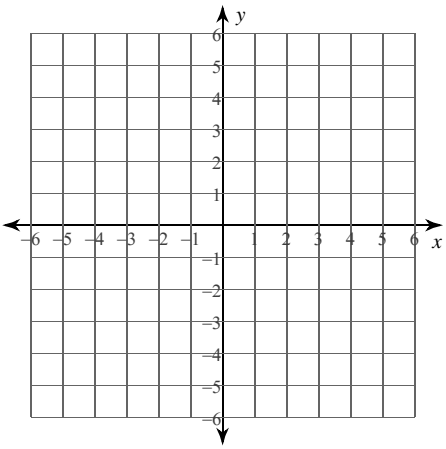

$3x - 2y = 4$

2)

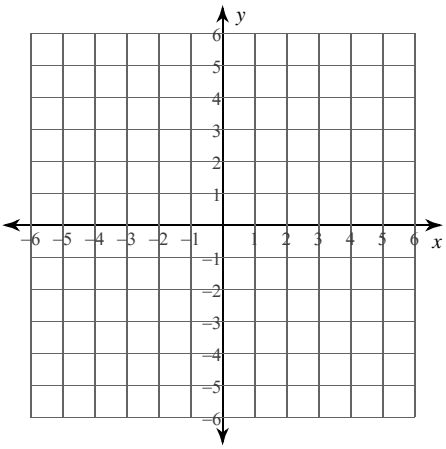

$5x + y = -5$

3)

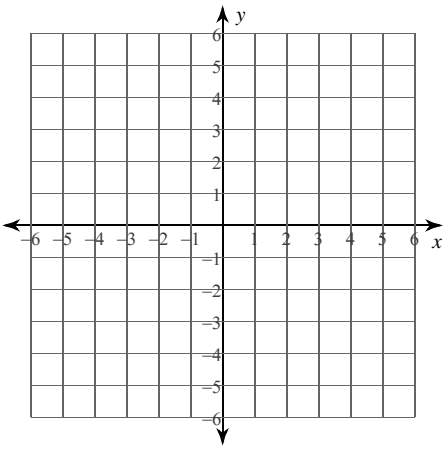

$x + 3y = -3$

4)

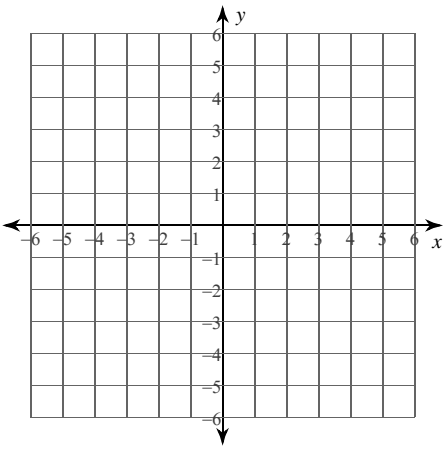

$x = -5$

5)

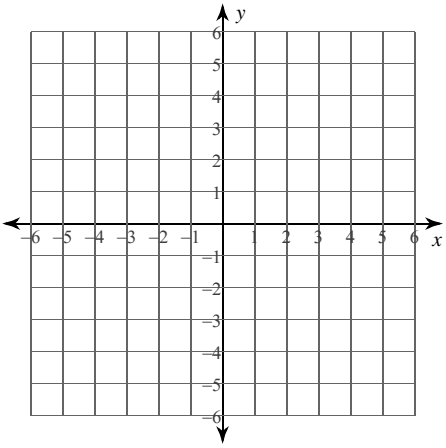

$2x + y = 2$

6)

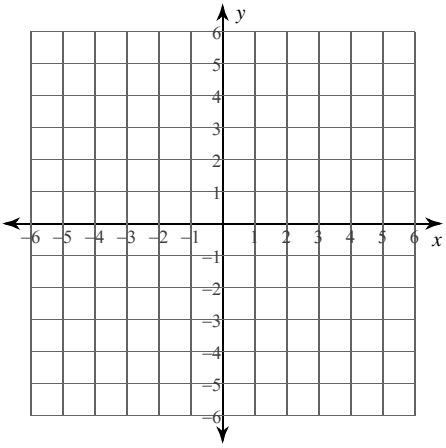

$5x - 4y = 8$

© 2017 Kuta Software LLC. All rights reserved. Made with Infinite Algebra 1.

7)

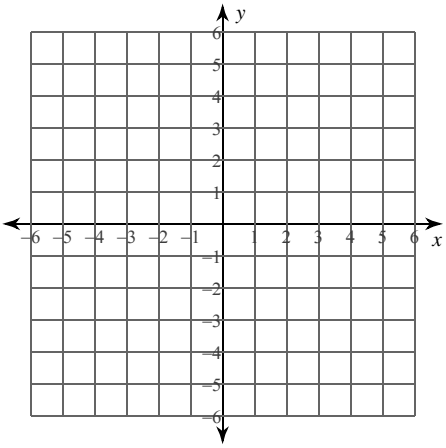

$3x + y = 0$

8)

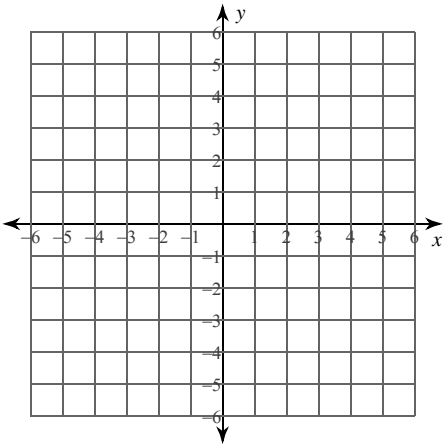

$x + 5y = -25$

9)

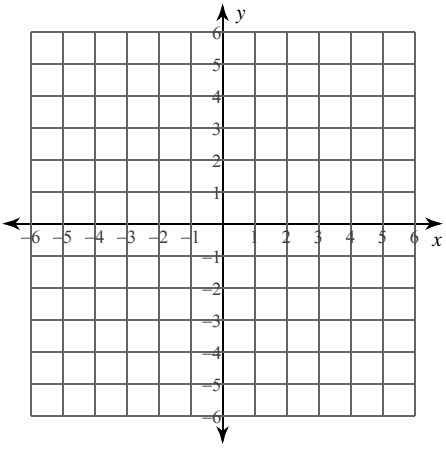

$3x + y = -3$

10)

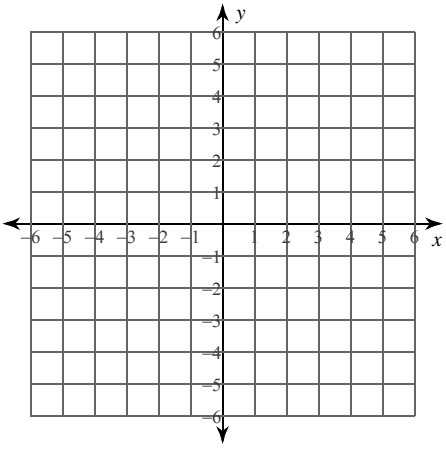

$3x - 4y = 4$

11)

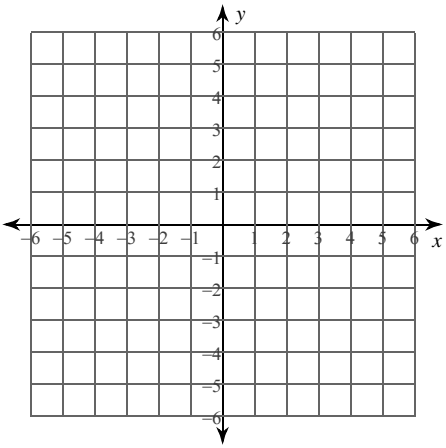

$2x + y = 5$

12)

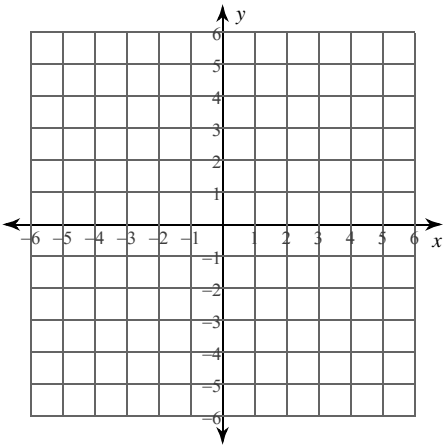

$x + 2y = 0$

© 2017 Kuta Software LLC. All rights reserved. Made with Infinite Algebra 1.

Math 8-MLK Name_____ ID: 8

© 2017 Kuta Software LLC. All rights reserved.

Graphing Using Intercepts

Date_____ HW# 8____

(1) Graph each ODD problem by rewriting in Slope-Intercept Form.
(2) Graph each EVEN problem by finding the 'x' and 'y'--Intercepts.

1)

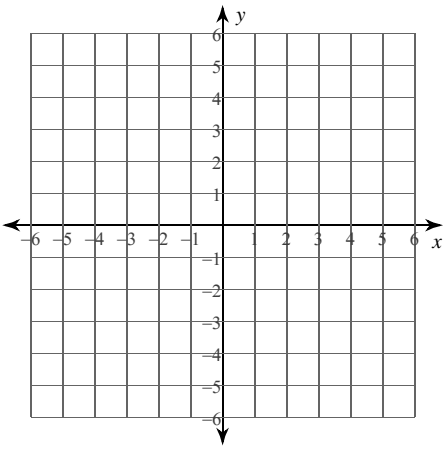

$3x - 2y = -8$

2)

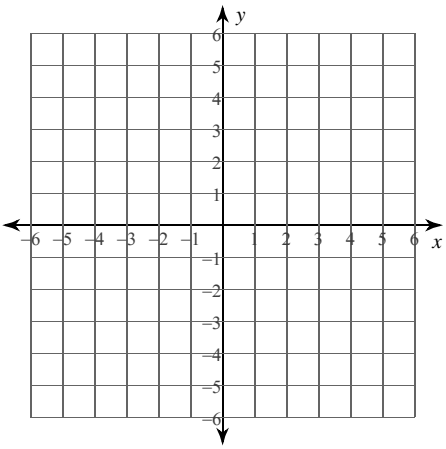

$x - y = 0$

3)

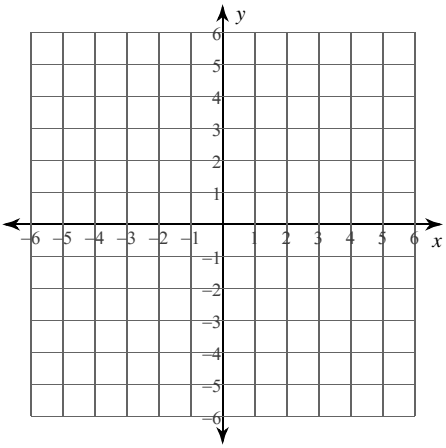

$7x - 3y = -9$

4)

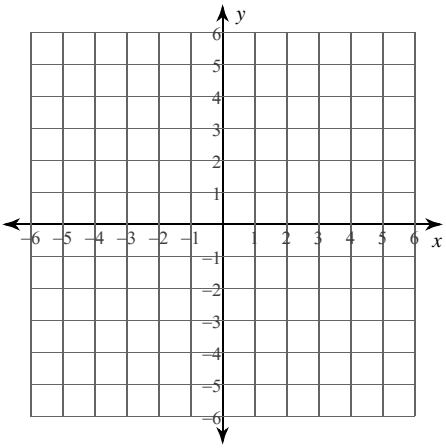

$x + y = -2$

5)

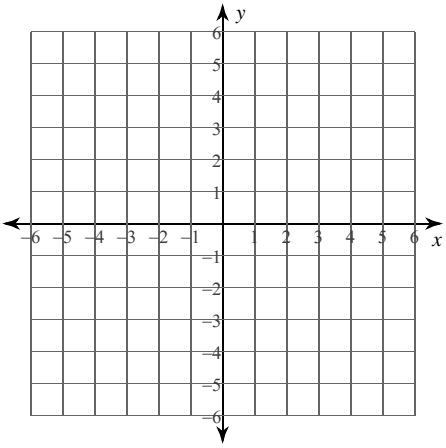

$2x - y = 2$

6)

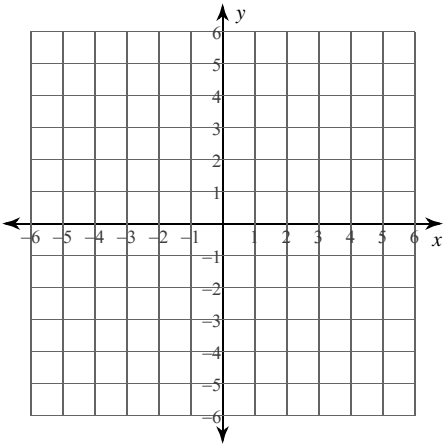

$2x - y = -5$

© 2017 Kuta Software LLC. All rights reserved. Made with Infinite Algebra 1.

7)

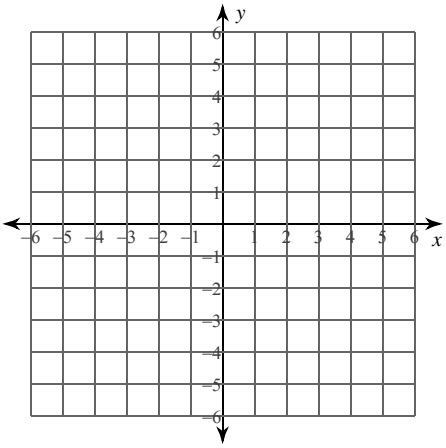

$x + 5y = 0$

8)

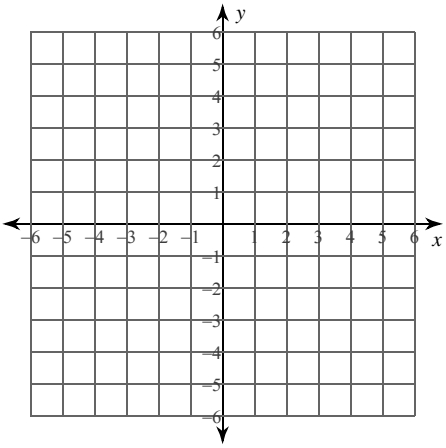

$x + y = -4$

9)

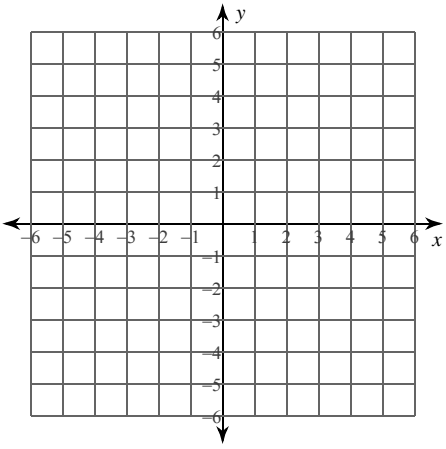

$x - y = 4$

10)

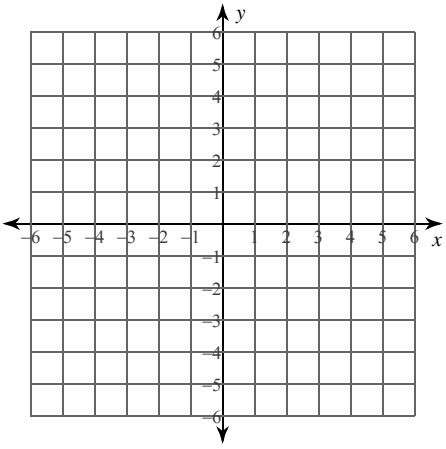

$x + 3y = 9$

11)

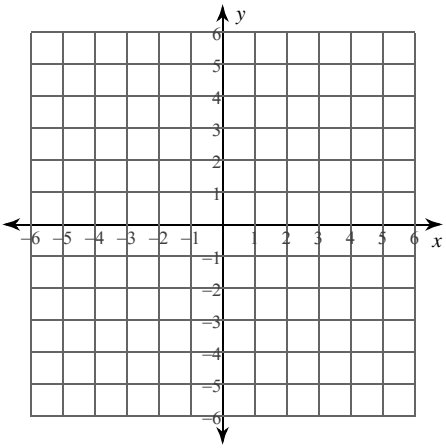

$9x - y = 5$

12)

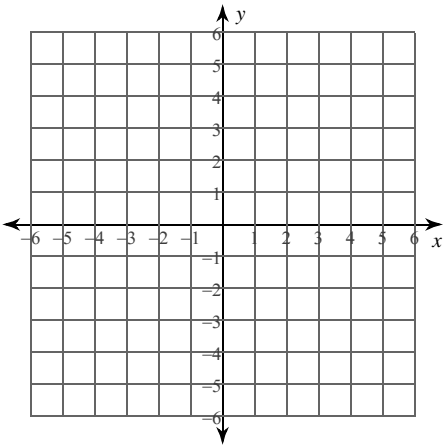

$4x + 3y = -3$

© 2017 Kuta Software LLC. All rights reserved. Made with Infinite Algebra 1.

Math 8-MLK Name_____ ID: 9

© 2017 Kuta Software LLC. All rights reserved.

Graphing Using Intercepts

Date_____ HW# 8____

(1) Graph each ODD problem by rewriting in Slope-Intercept Form.
(2) Graph each EVEN problem by finding the 'x' and 'y'--Intercepts.

1)

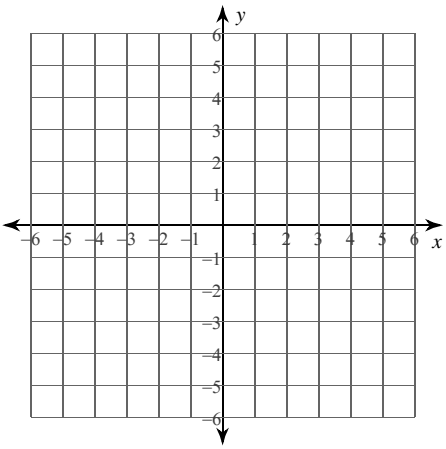

$3x + 2y = 2$

2)

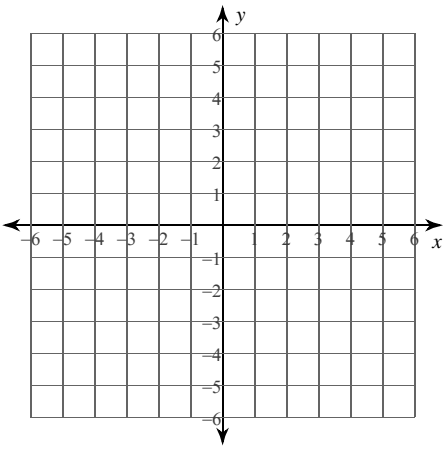

$x = -1$

3)

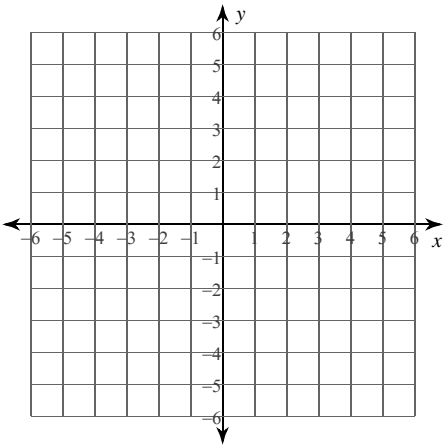

$4x + 5y = -5$

4)

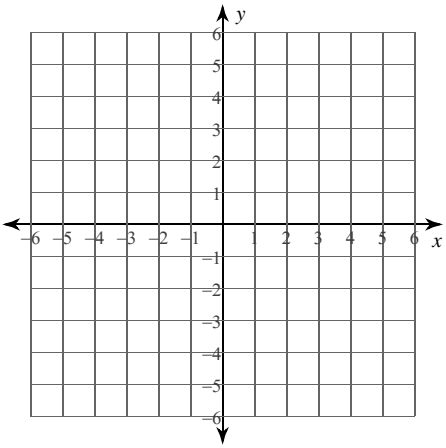

$5x + 3y = -12$

5)

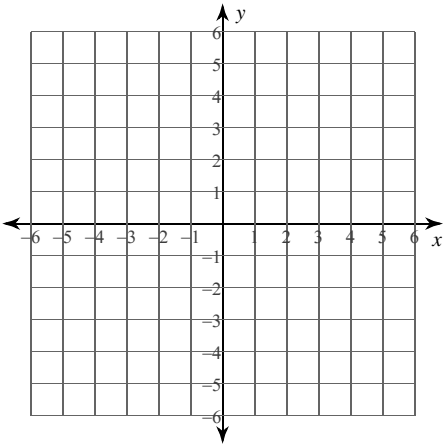

$7x + y = 5$

6)

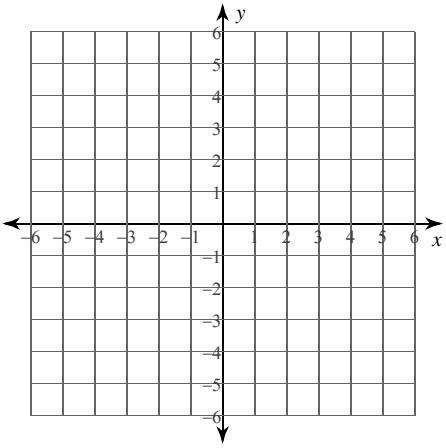

$x + y = -5$

© 2017 Kuta Software LLC. All rights reserved. Made with Infinite Algebra 1.

7)

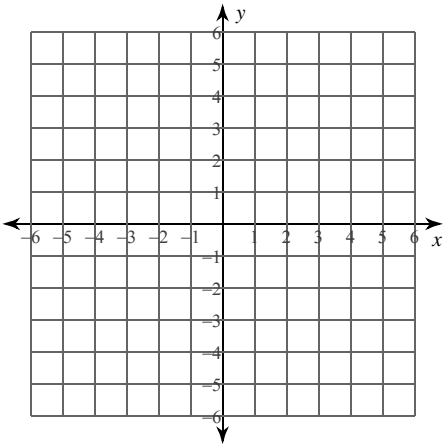

$2x + 3y = -9$

8)

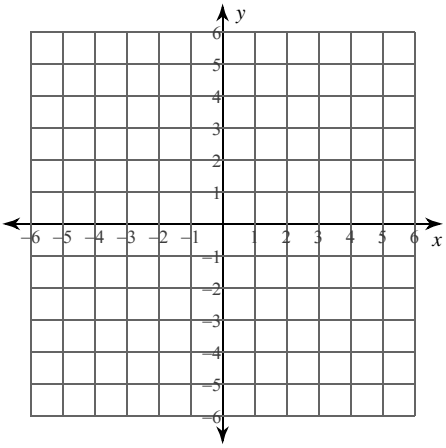

$3x - 5y = 10$

9)

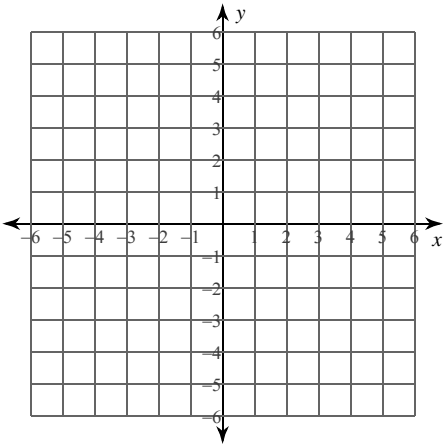

$3x + 5y = -15$

10)

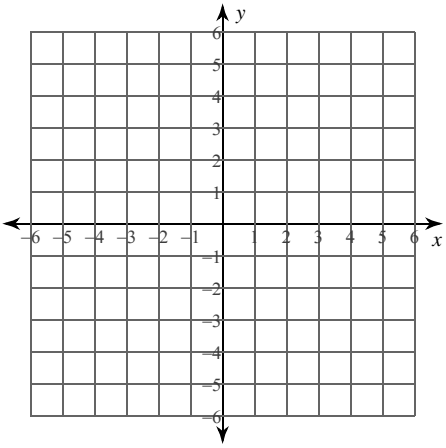

$x + y = -2$

11)

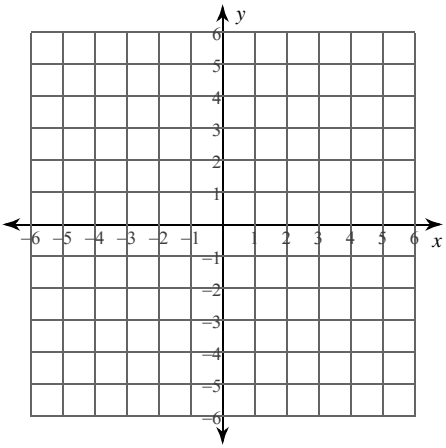

$9x + 4y = 16$

12)

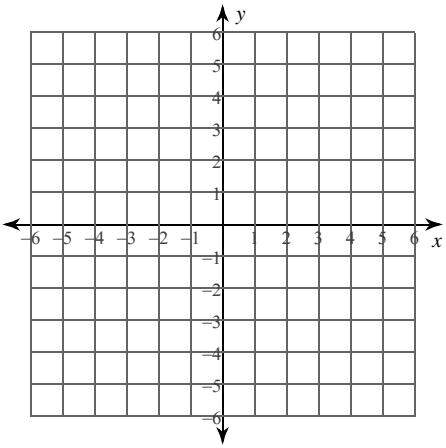

$x = 5$

© 2017 Kuta Software LLC. All rights reserved. Made with Infinite Algebra 1.

Math 8-MLK Name_____ ID: 10

© 2017 Kuta Software LLC. All rights reserved.

Graphing Using Intercepts

Date_____ HW# 8____

(1) Graph each ODD problem by rewriting in Slope-Intercept Form.
(2) Graph each EVEN problem by finding the 'x' and 'y'--Intercepts.

1)

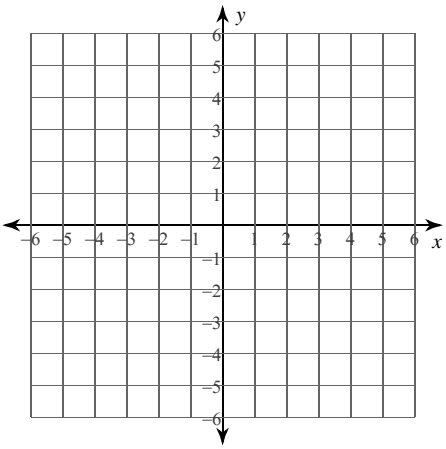

$2x + y = 3$

2)

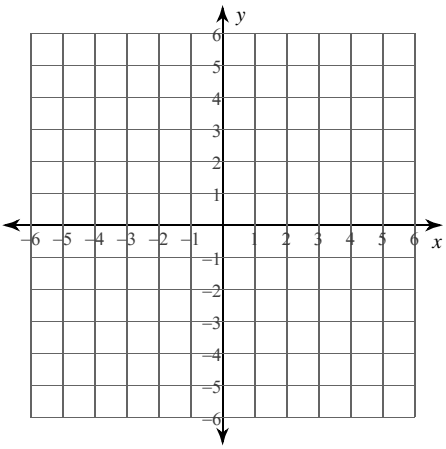

$2x - 3y = 6$

3)

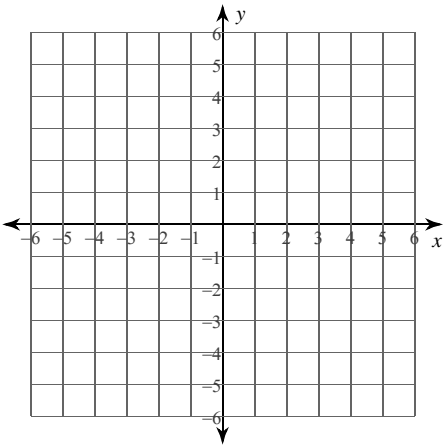

$4x + 3y = 12$

4)

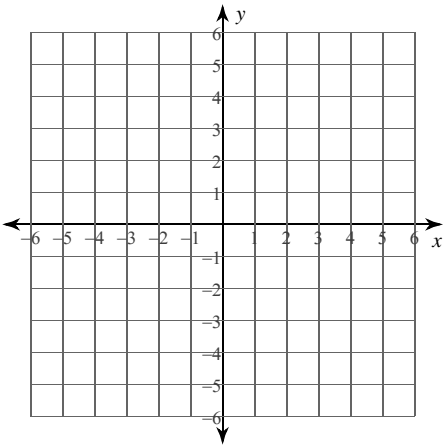

$9x - 2y = -8$

5)

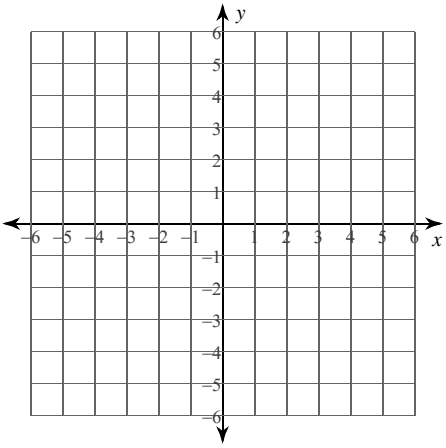

$x + 4y = 16$

6)

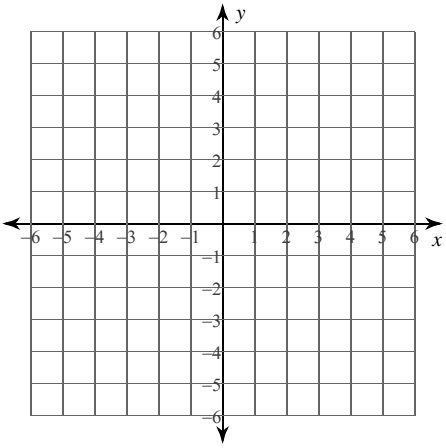

$3x - y = -4$

© 2017 Kuta Software LLC. All rights reserved. Made with Infinite Algebra 1.

7)

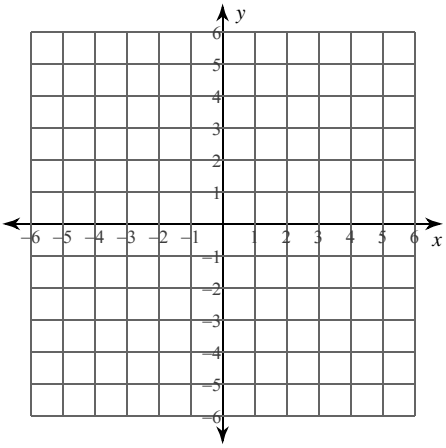

$y = -3$

8)

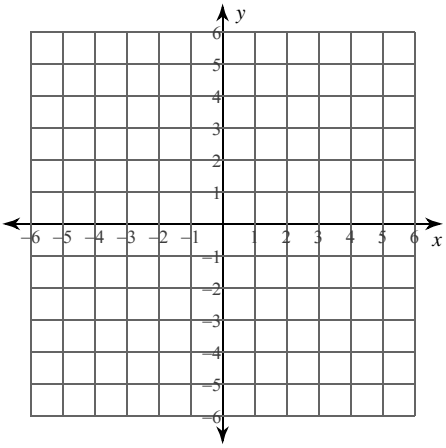

$3x - y = -1$

9)

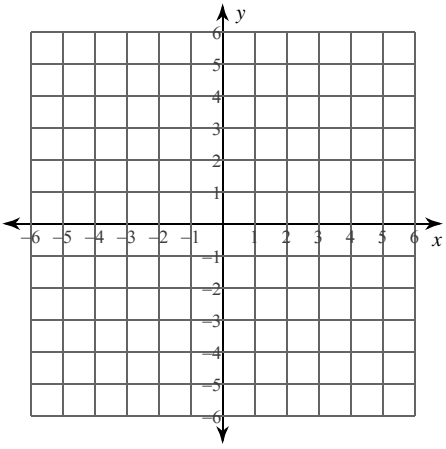

$3x - 2y = -6$

10)

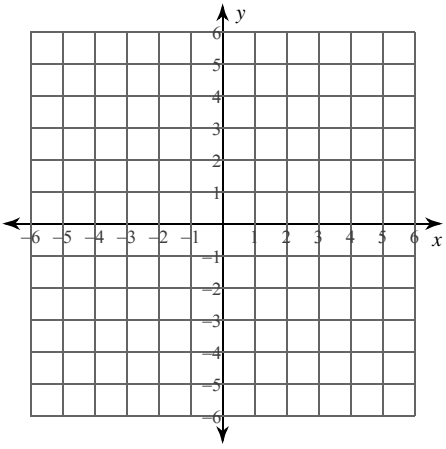

$x - y = -1$

11)

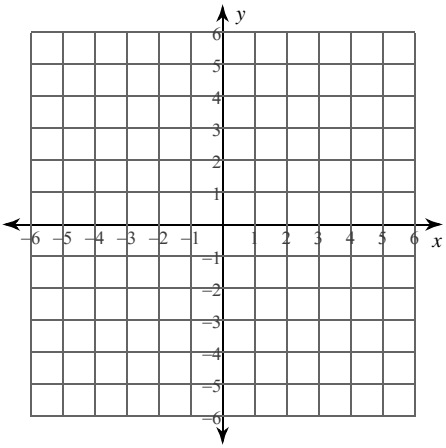

$3x - 2y = 8$

12)

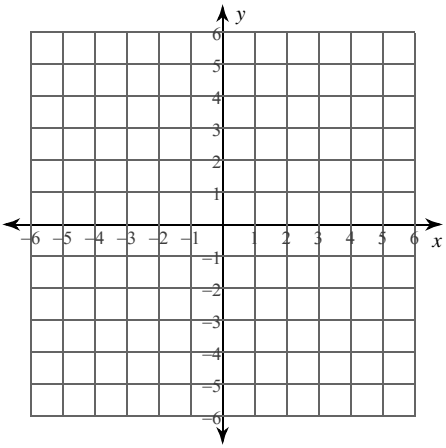

$9x - 4y = -20$

© 2017 Kuta Software LLC. All rights reserved. Made with Infinite Algebra 1.

Math 8-MLK Name_____ ID: 11

© 2017 Kuta Software LLC. All rights reserved.

Graphing Using Intercepts

Date_____ HW# 8____

(1) Graph each ODD problem by rewriting in Slope-Intercept Form.
(2) Graph each EVEN problem by finding the 'x' and 'y'--Intercepts.

1)

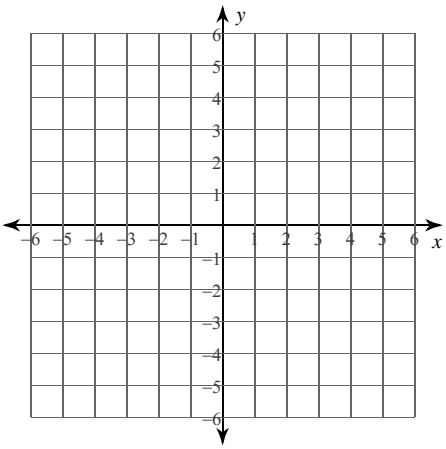

$7x + 3y = 12$

2)

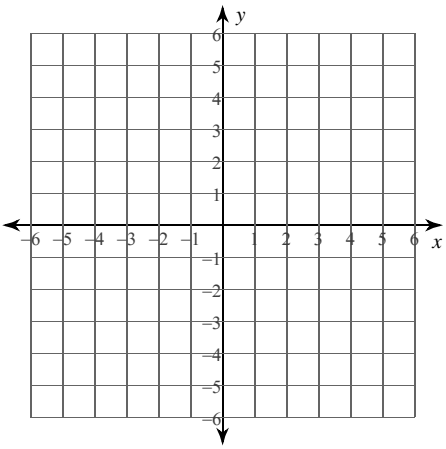

$3x - 4y = 16$

3)

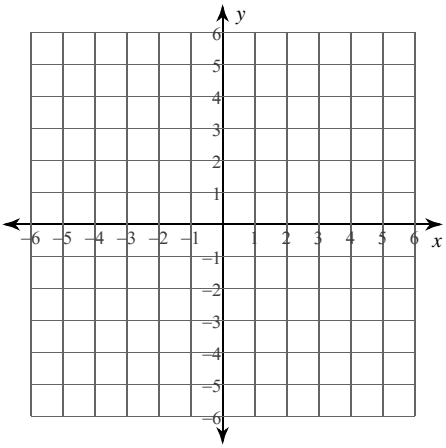

$3x + 2y = -8$

4)

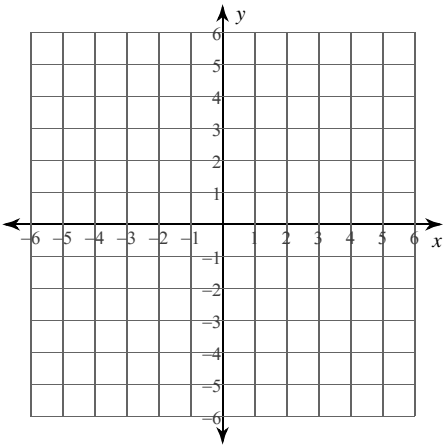

$7x - 4y = -8$

5)

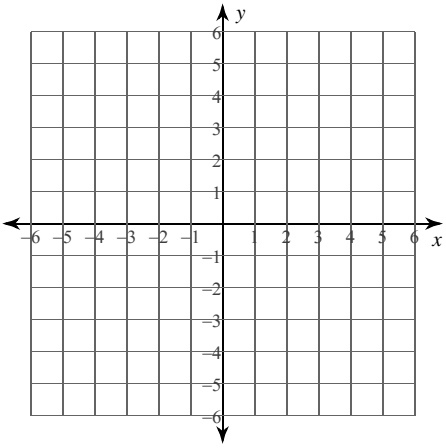

$2x - y = -5$

6)

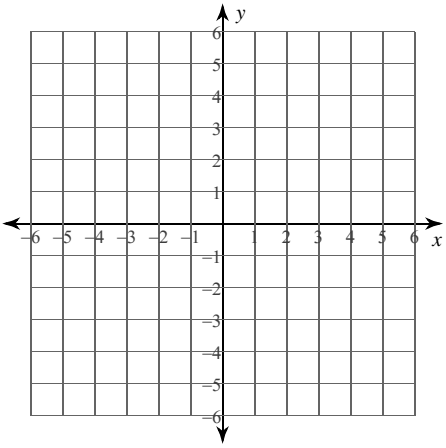

$3x - 2y = 10$

© 2017 Kuta Software LLC. All rights reserved. Made with Infinite Algebra 1.

7)

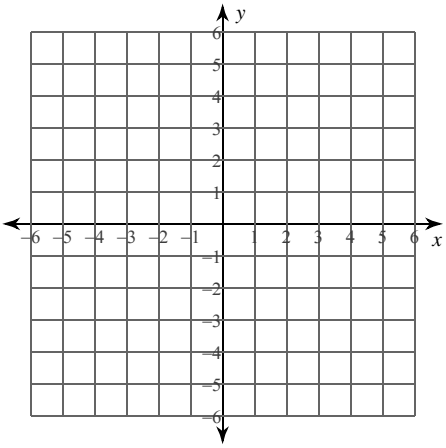

$5x + y = 0$

8)

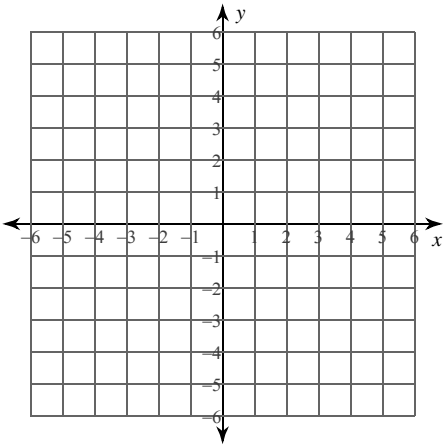

$x = 4$

9)

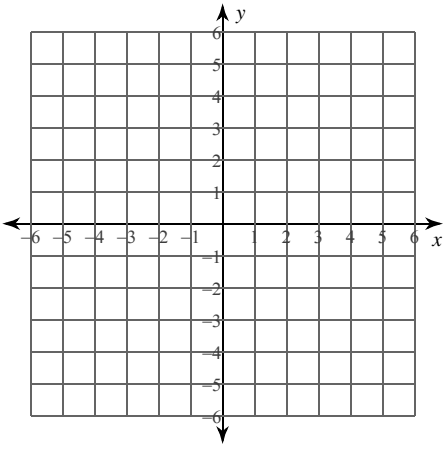

$4x - 5y = -20$

10)

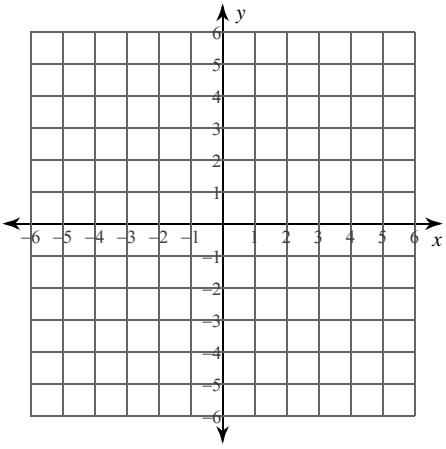

$2x - 5y = 10$

11)

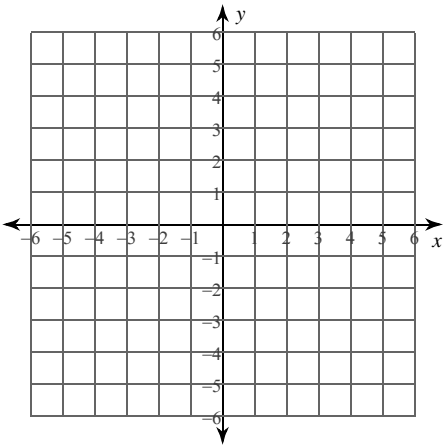

$x + 2y = 4$

12)

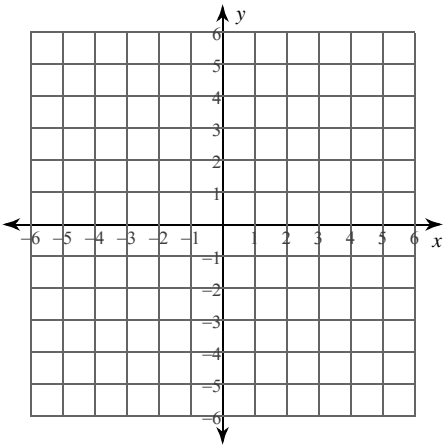

$x - y = -2$

© 2017 Kuta Software LLC. All rights reserved. Made with Infinite Algebra 1.

Math 8-MLK Name_____ ID: 12

© 2017 Kuta Software LLC. All rights reserved.

Graphing Using Intercepts

Date_____ HW# 8____

(1) Graph each ODD problem by rewriting in Slope-Intercept Form.
(2) Graph each EVEN problem by finding the 'x' and 'y'--Intercepts.

1)

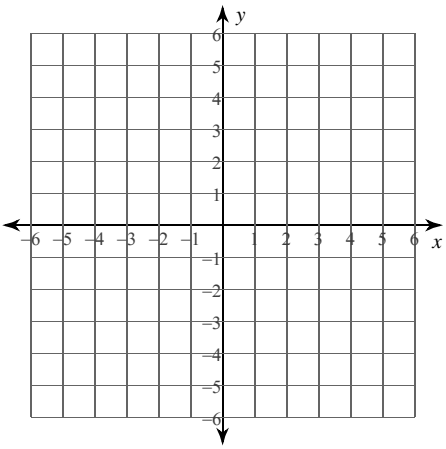

$4x - y = -4$

2)

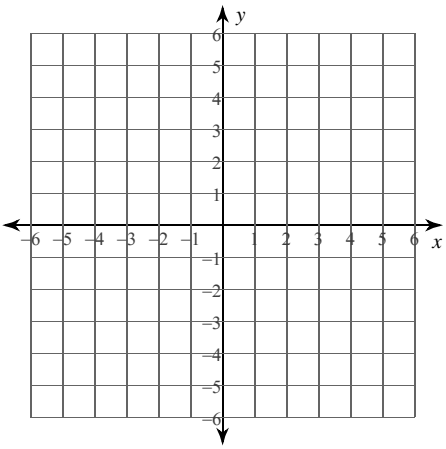

$x = 1$

3)

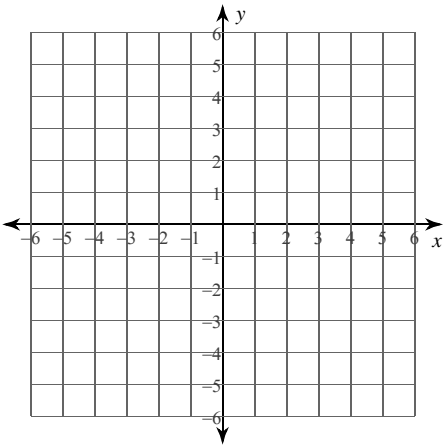

$x + 5y = -15$

4)

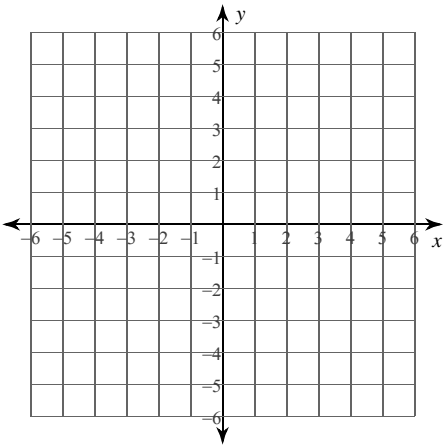

$4x + y = 0$

5)

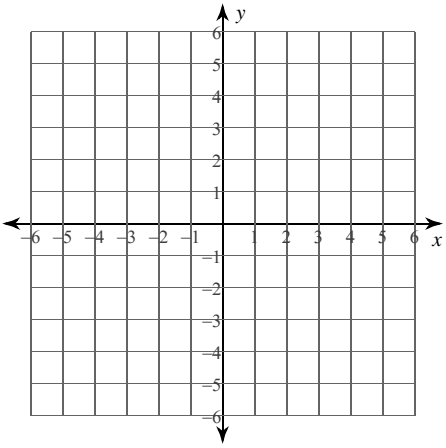

$x + y = -4$

6)

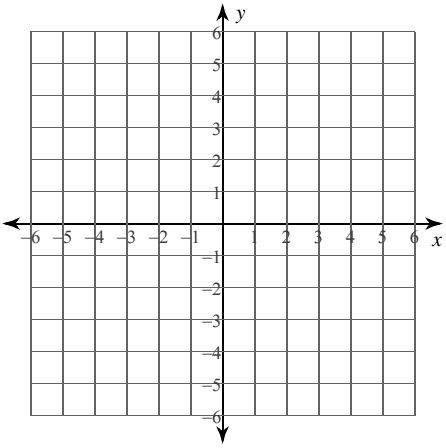

$6x - 5y = 15$

© 2017 Kuta Software LLC. All rights reserved. Made with Infinite Algebra 1.

7)

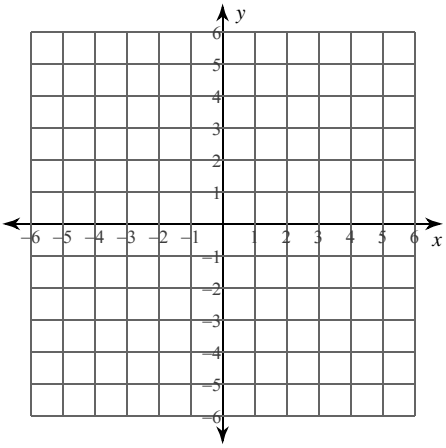

$3x + 2y = -4$

8)

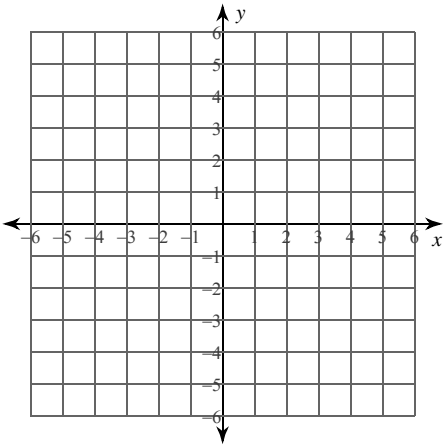

$5x - y = 2$

9)

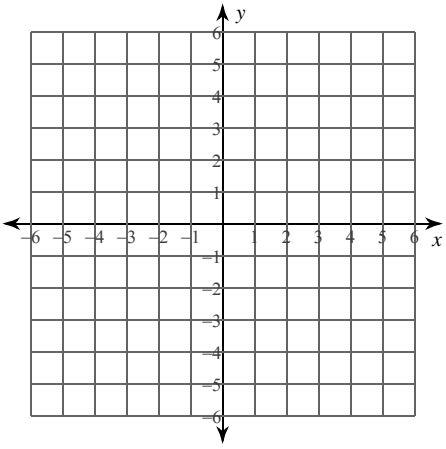

$5x + 4y = 20$

10)

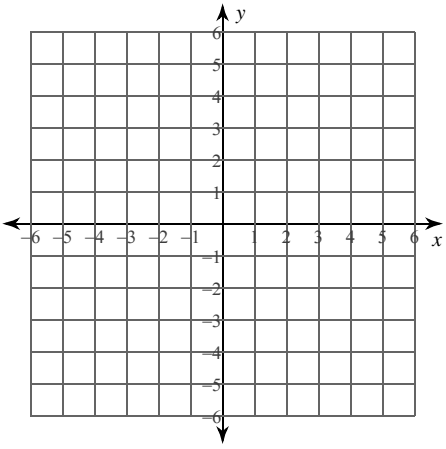

$4x + y = -1$

11)

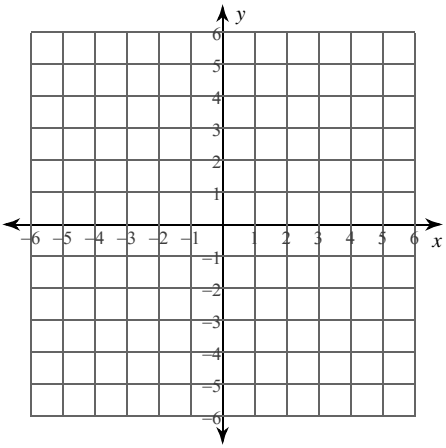

$y = -4$

12)

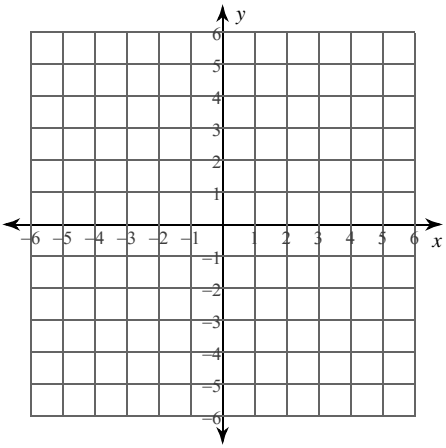

$7x - y = 5$

© 2017 Kuta Software LLC. All rights reserved. Made with Infinite Algebra 1.

Math 8-MLK Name_____ ID: 13

© 2017 Kuta Software LLC. All rights reserved.

Graphing Using Intercepts

Date_____ HW# 8____

(1) Graph each ODD problem by rewriting in Slope-Intercept Form.
(2) Graph each EVEN problem by finding the 'x' and 'y'--Intercepts.

1)

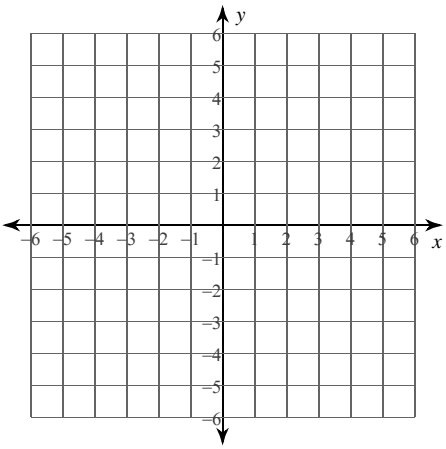

$7x + 3y = -12$

2)

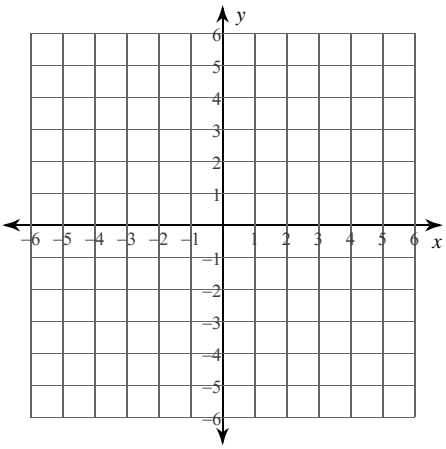

$x + y = 0$

3)

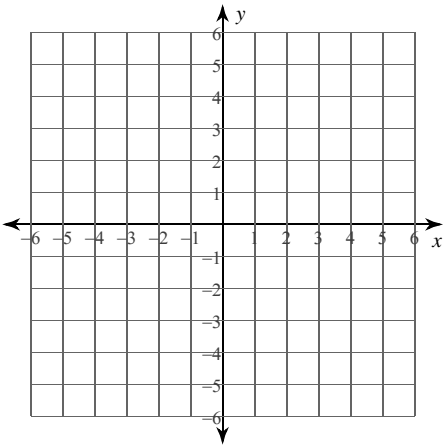

$2x + y = 1$

4)

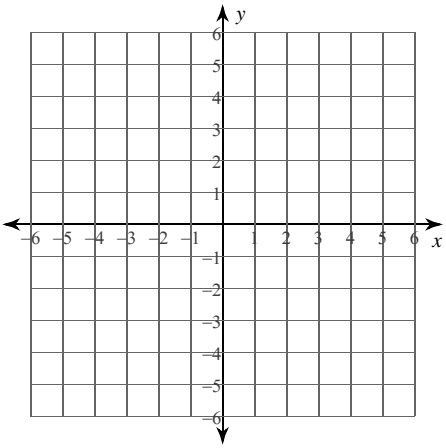

$y = 0$

5)

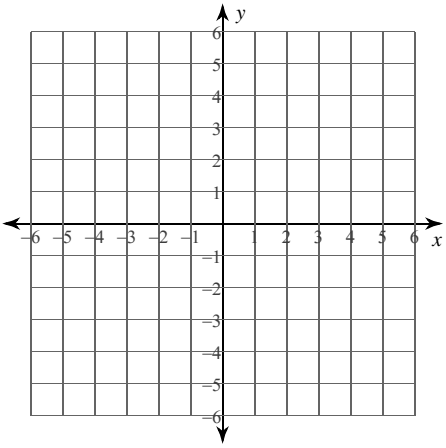

$2x - 5y = 15$

6)

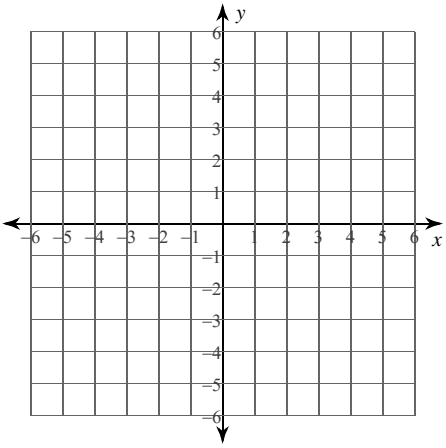

$3x - 2y = 8$

© 2017 Kuta Software LLC. All rights reserved. Made with Infinite Algebra 1.

7)

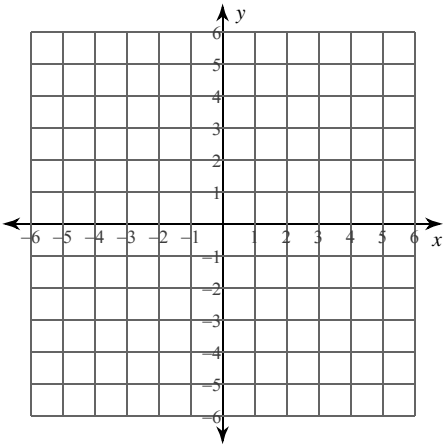

$4x + 5y = 20$

8)

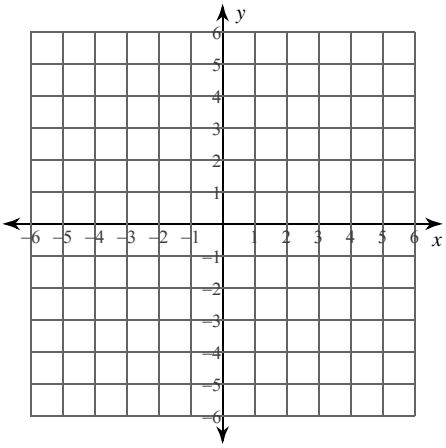

$2x - 3y = -3$

9)

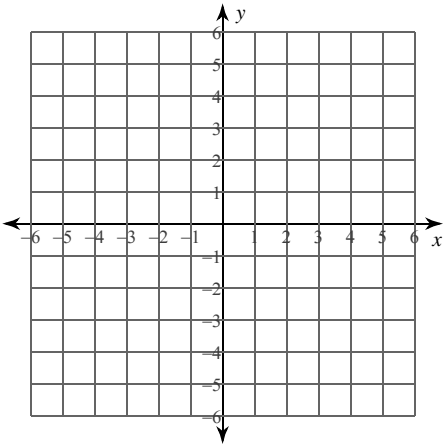

$5x - 2y = 4$

10)

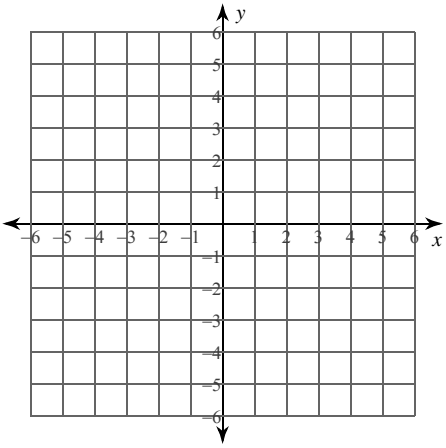

$2x - y = -2$

11)

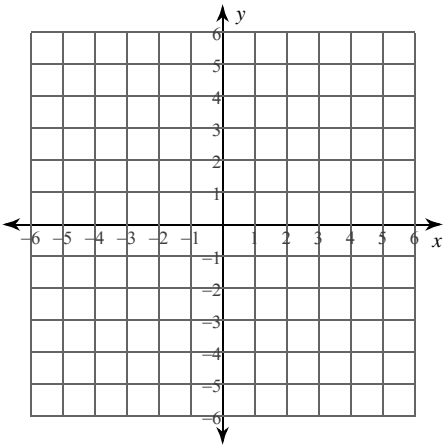

$3x + 2y = -8$

12)

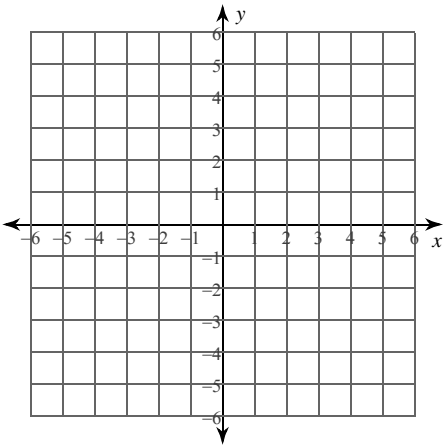

$x + y = 4$

© 2017 Kuta Software LLC. All rights reserved. Made with Infinite Algebra 1.

Math 8-MLK Name_____ ID: 14

© 2017 Kuta Software LLC. All rights reserved.

Graphing Using Intercepts

Date_____ HW# 8____

(1) Graph each ODD problem by rewriting in Slope-Intercept Form.
(2) Graph each EVEN problem by finding the 'x' and 'y'--Intercepts.

1)

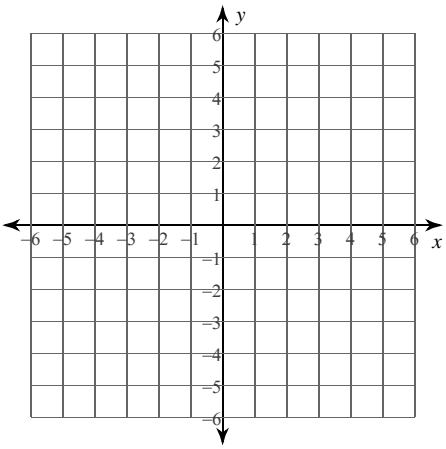

$7x + 2y = -8$

2)

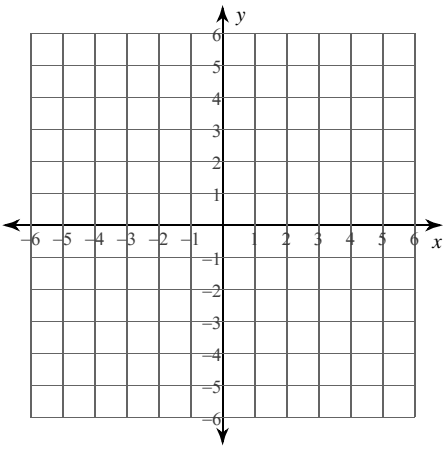

$x + 2y = -2$

3)

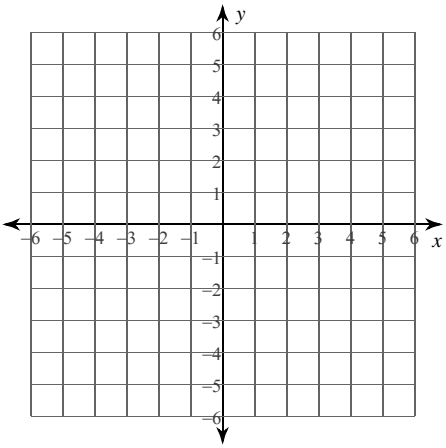

$3x - 2y = -6$

4)

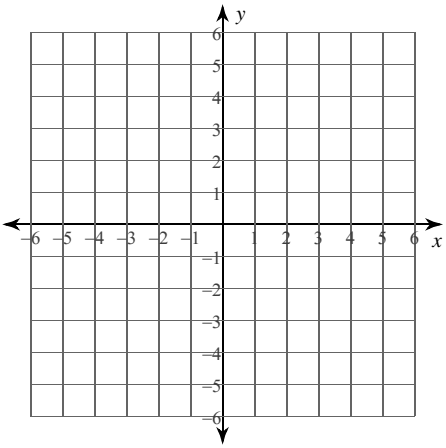

$5x + y = 0$

5)

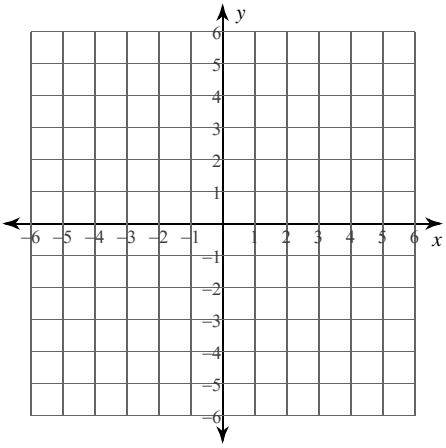

$3x - 4y = 4$

6)

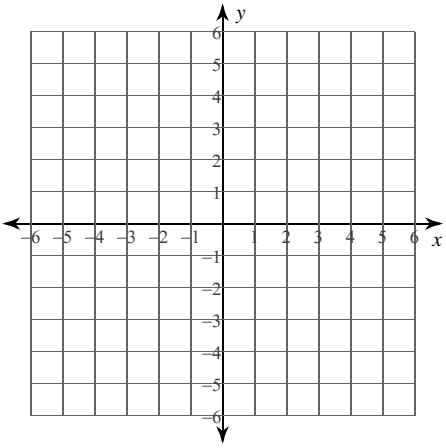

$7x + 3y = -9$

© 2017 Kuta Software LLC. All rights reserved. Made with Infinite Algebra1.

7)

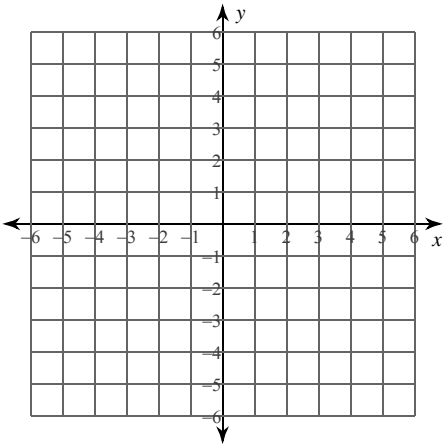

$3x + 4y = 0$

8)

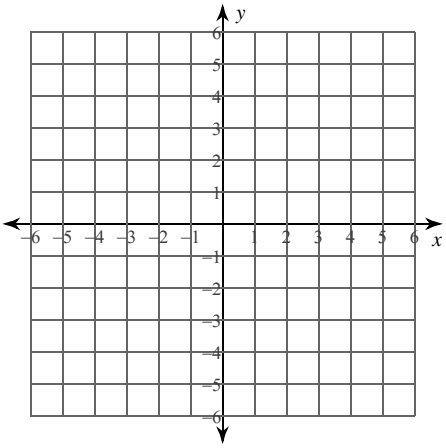

$x + y = 2$

9)

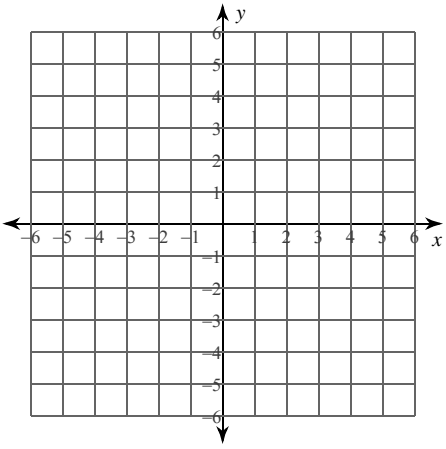

$3x - 2y = 2$

10)

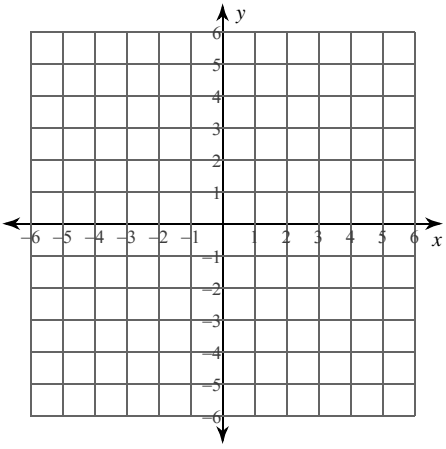

$3x + 2y = -4$

11)

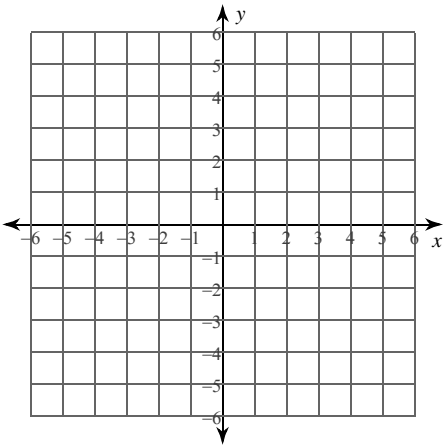

$7x + 5y = 15$

12)

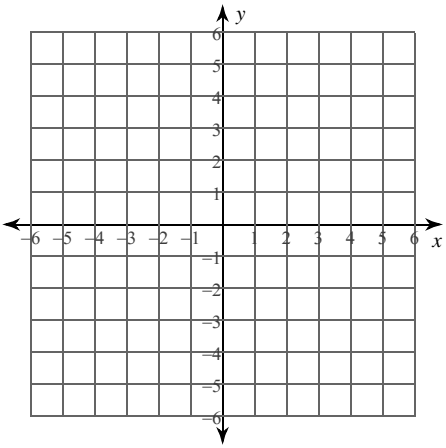

$2x - y = -4$

© 2017 Kuta Software LLC. All rights reserved. Made with Infinite Algebra 1.

Math 8-MLK Name_____ ID: 15

© 2017 Kuta Software LLC. All rights reserved.

Graphing Using Intercepts

Date_____ HW# 8____

(1) Graph each ODD problem by rewriting in Slope-Intercept Form.
(2) Graph each EVEN problem by finding the 'x' and 'y'--Intercepts.

1)

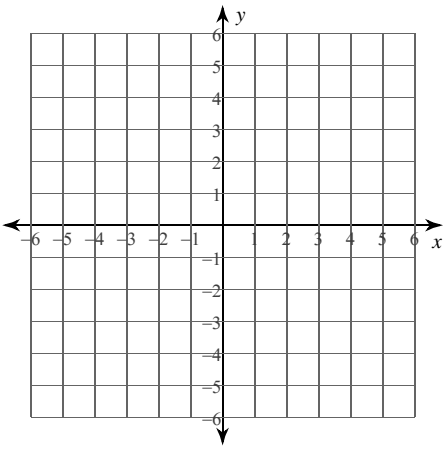

$4x - 5y = -25$

2)

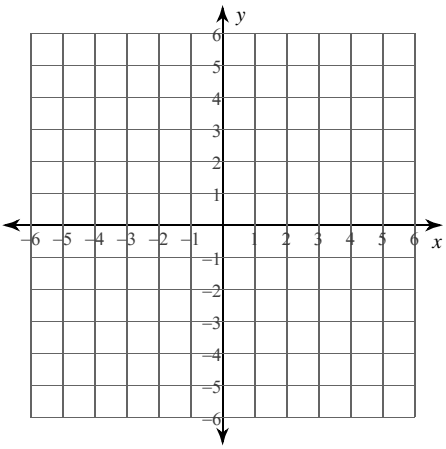

$x - y = -1$

3)

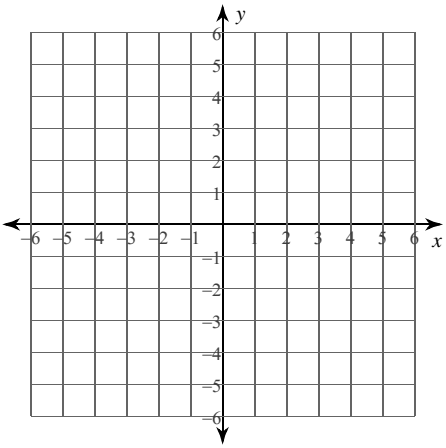

$3x - y = -4$

4)

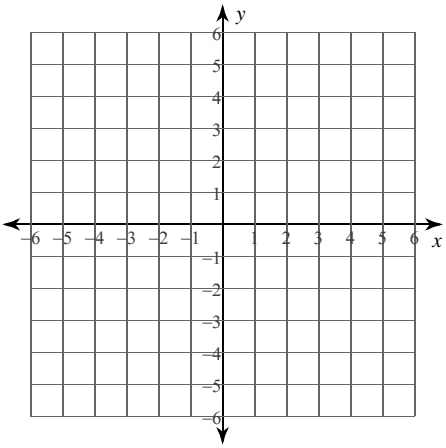

$x + y = -4$

5)

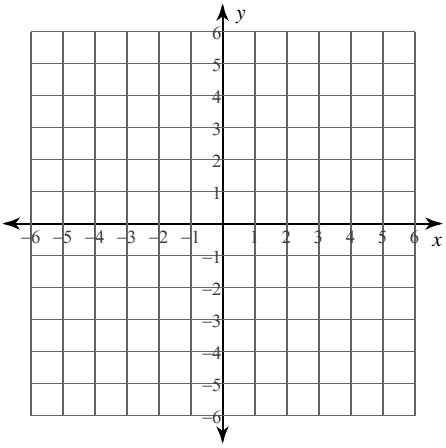

$8x - y = -3$

6)

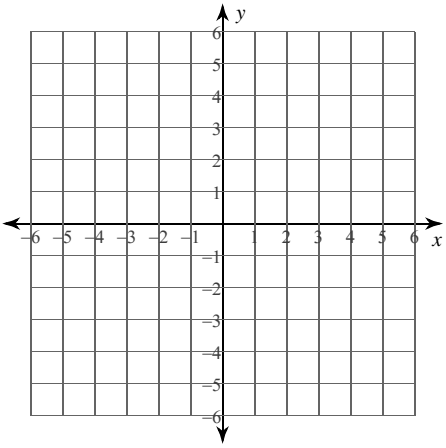

$x + 4y = 0$

© 2017 Kuta Software LLC. All rights reserved. Made with Infinite Algebra 1.

7)

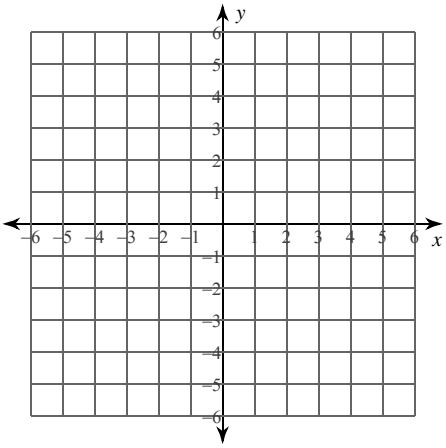

$x + y = 3$

8)

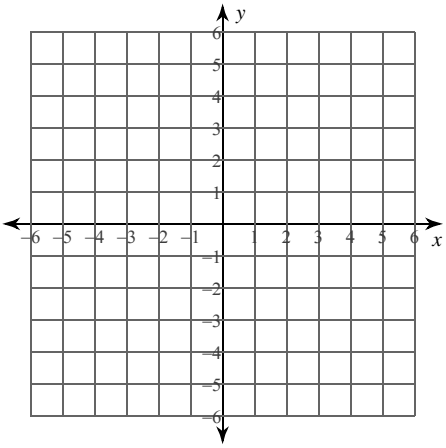

$9x - 5y = 25$

9)

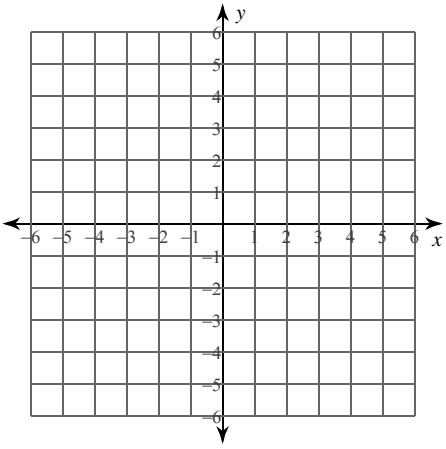

$5x - 4y = 20$

10)

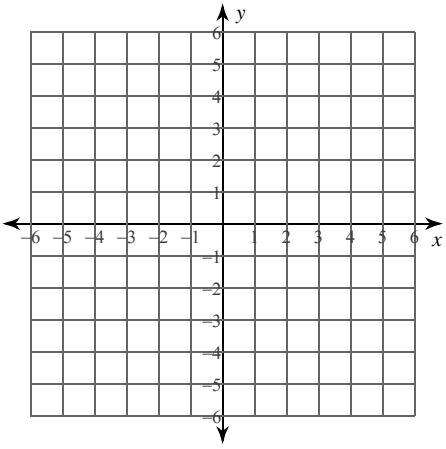

$4x + 5y = 25$

11)

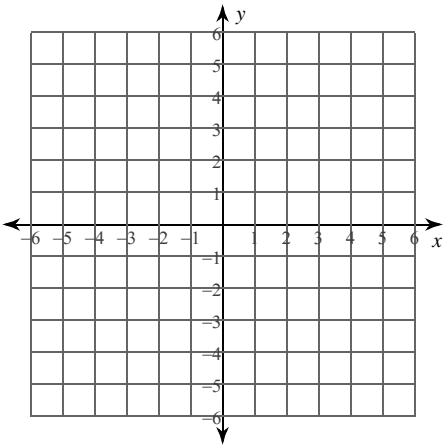

$8x + y = -5$

12)

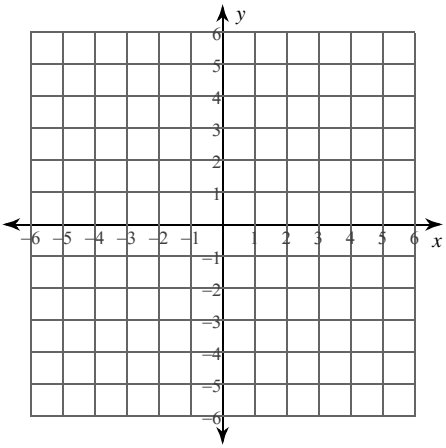

$x + y = -1$

© 2017 Kuta Software LLC. All rights reserved. Made with Infinite Algebra 1.

Math 8-MLK Name_____ ID: 16

© 2017 Kuta Software LLC. All rights reserved.

Graphing Using Intercepts

Date_____ HW# 8____

(1) Graph each ODD problem by rewriting in Slope-Intercept Form.
(2) Graph each EVEN problem by finding the 'x' and 'y'--Intercepts.

1)

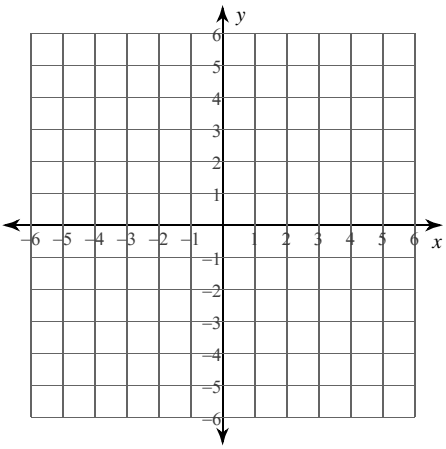

$2x + y = 0$

2)

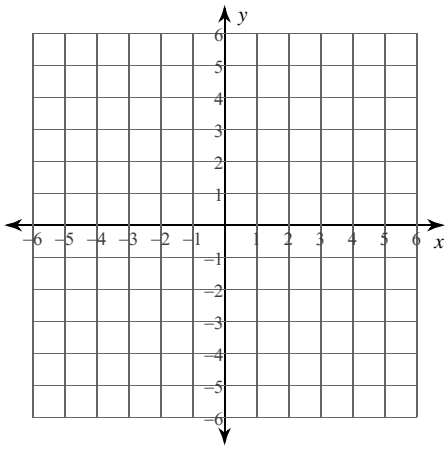

$2x + y = 1$

3)

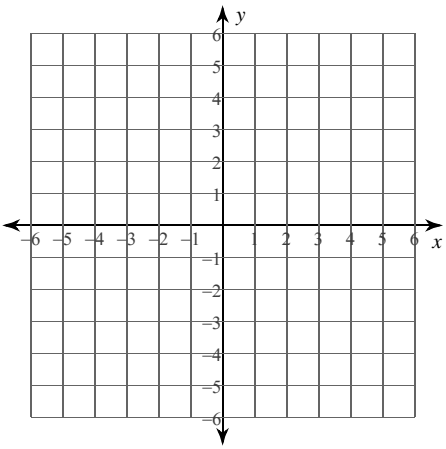

$6x + y = 5$

4)

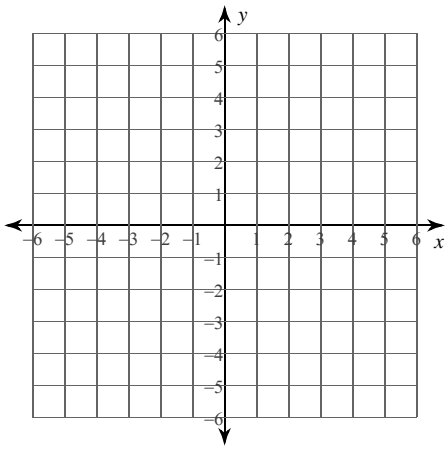

$4x + y = -3$

5)

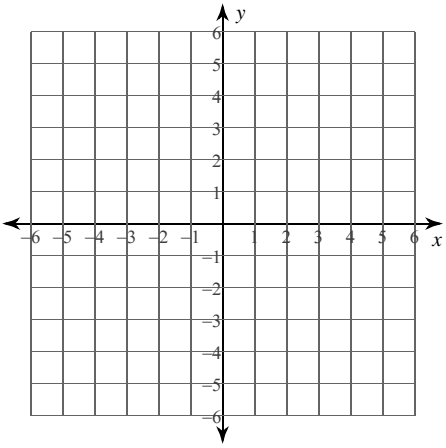

$4x - y = -5$

6)

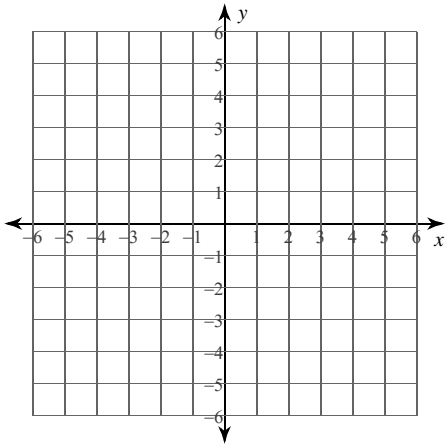

$x = -4$

© 2017 Kuta Software LLC. All rights reserved. Made with Infinite Algebra 1.

7)

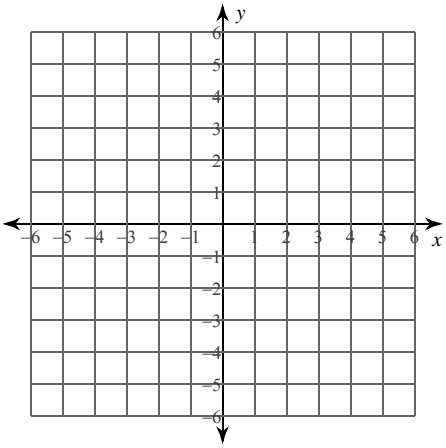

$7x - y = -3$

8)

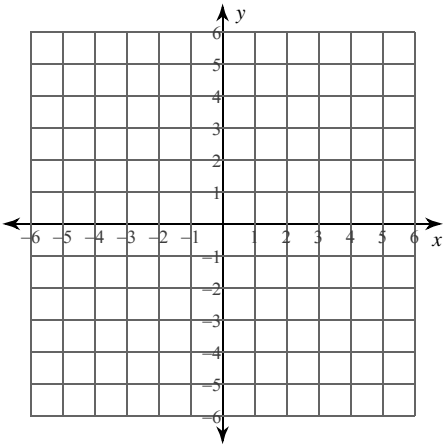

$8x + 3y = -9$

9)

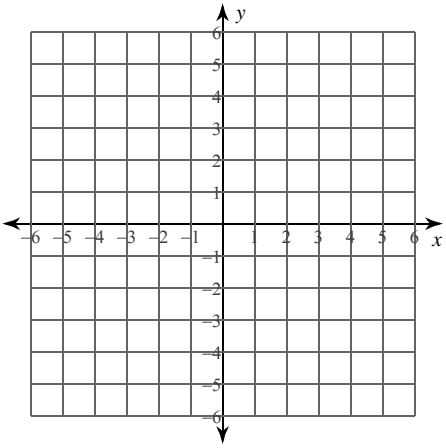

$4x + 5y = 5$

10)

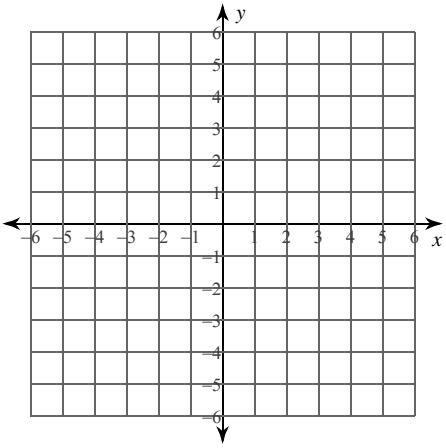

$9x - 4y = -16$

11)

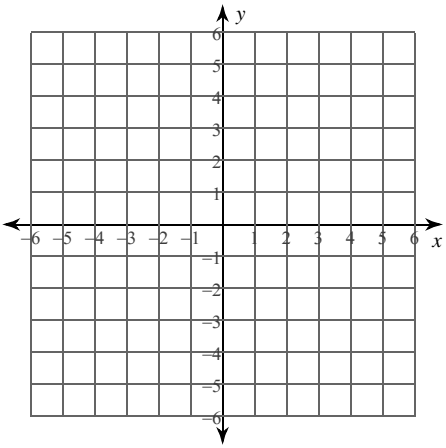

$x + 4y = 16$

12)

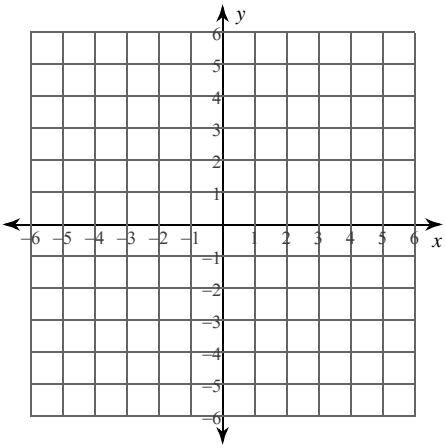

$3x + 2y = 2$

© 2017 Kuta Software LLC. All rights reserved. Made with Infinite Algebra 1.

Math 8-MLK Name_____ ID: 17

© 2017 Kuta Software LLC. All rights reserved.

Graphing Using Intercepts

Date_____ HW# 8____

(1) Graph each ODD problem by rewriting in Slope-Intercept Form.
(2) Graph each EVEN problem by finding the 'x' and 'y'--Intercepts.

1)

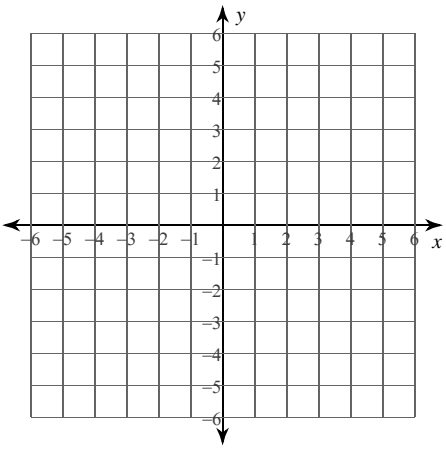

$3x + 4y = -16$

2)

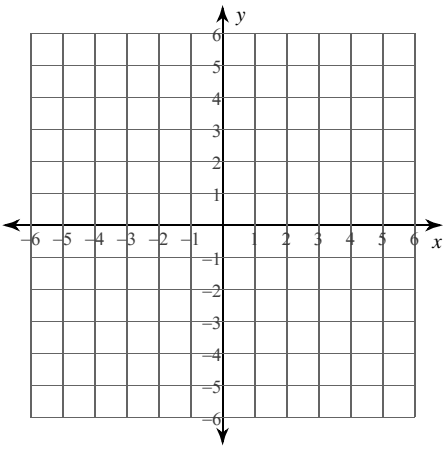

$3x - 4y = -4$

3)

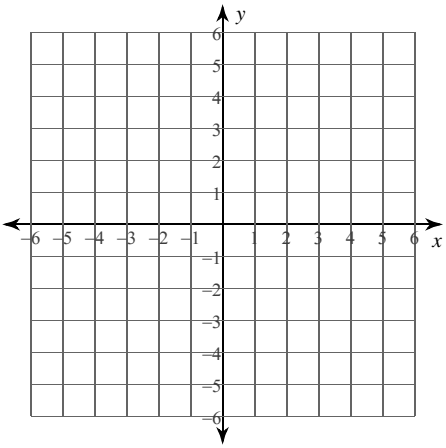

$10x + 3y = -15$

4)

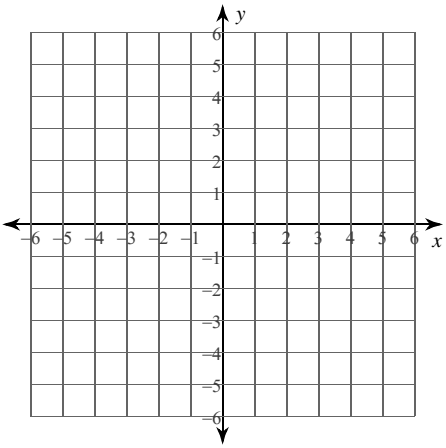

$3x + y = 5$

5)

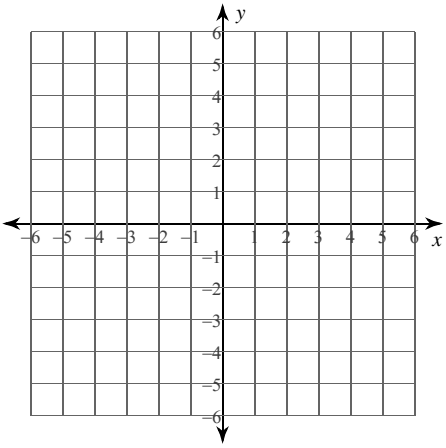

$x + 3y = -12$

6)

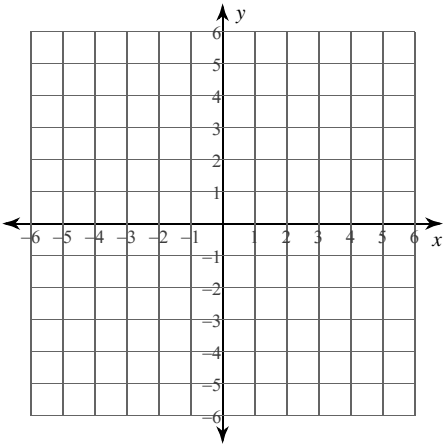

$8x + 3y = -15$

© 2017 Kuta Software LLC. All rights reserved. Made with Infinite Algebra 1.

7)

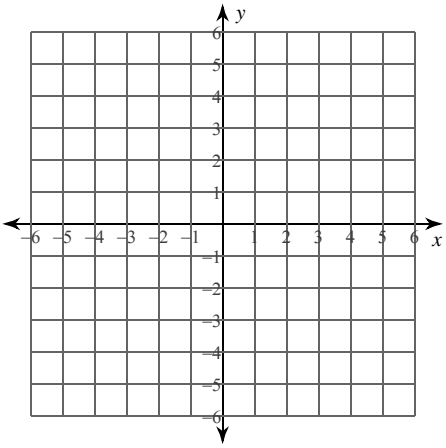

$4x - y = 1$

8)

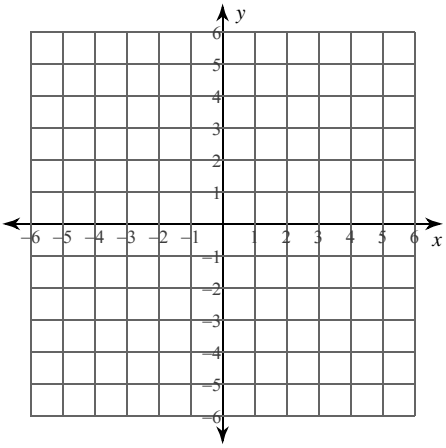

$6x - y = -2$

9)

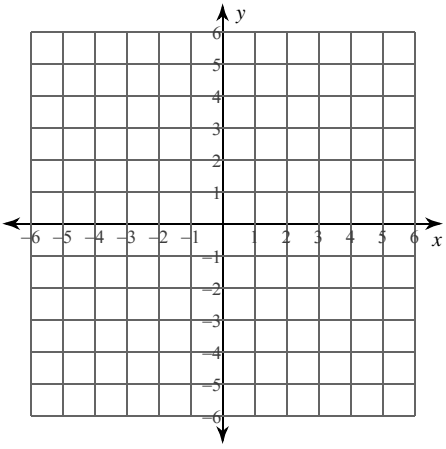

$2x - 5y = -10$

10)

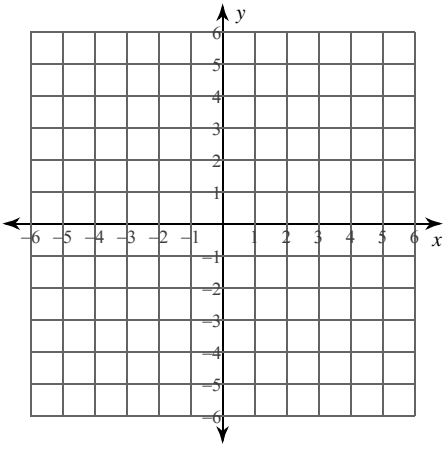

$x - 4y = 4$

11)

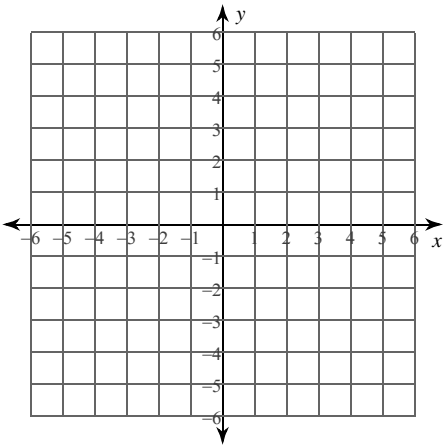

$3x - y = 4$

12)

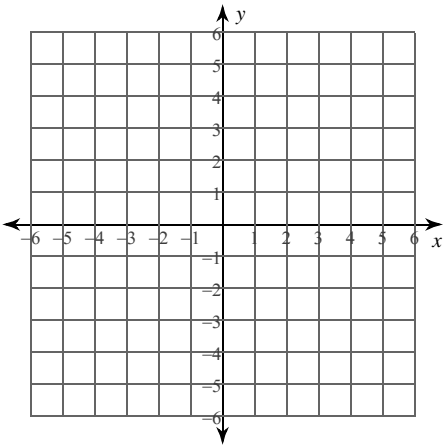

$x + 2y = -2$

© 2017 Kuta Software LLC. All rights reserved. Made with Infinite Algebra 1.

Math 8-MLK Name_____ ID: 18

© 2017 Kuta Software LLC. All rights reserved.

Graphing Using Intercepts

Date_____ HW# 8____

(1) Graph each ODD problem by rewriting in Slope-Intercept Form.
(2) Graph each EVEN problem by finding the 'x' and 'y'--Intercepts.

1)

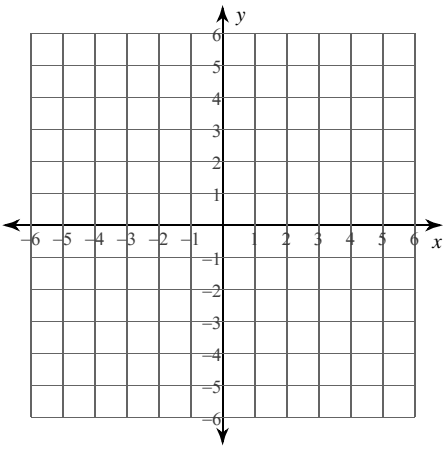

$10x + y = 5$

2)

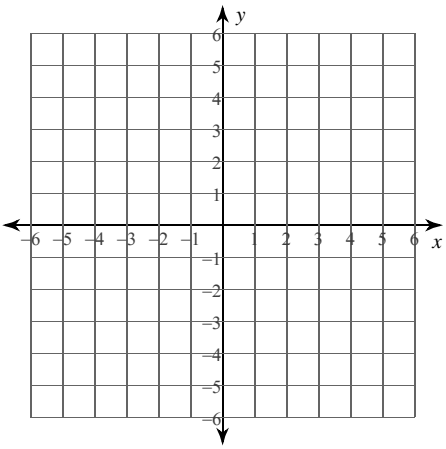

$3x + 2y = -4$

3)

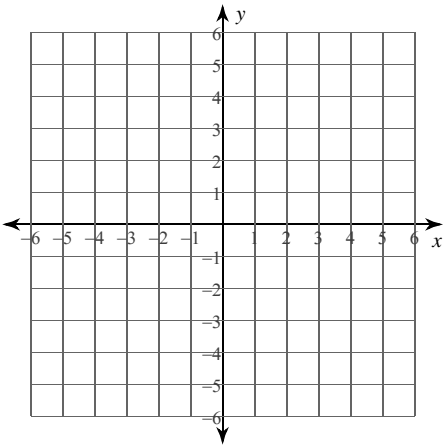

$6x + y = 2$

4)

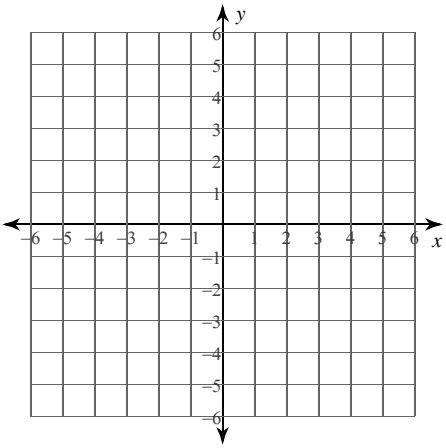

$4x + 3y = 0$

5)

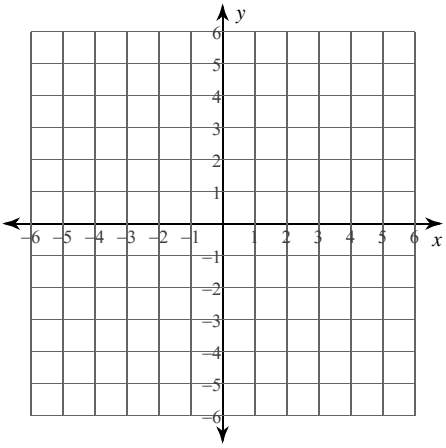

$x + y = -5$

6)

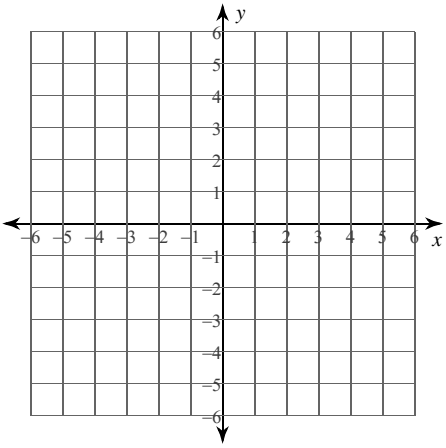

$4x + 5y = -15$

© 2017 Kuta Software LLC. All rights reserved. Made with Infinite Algebra 1.

7)

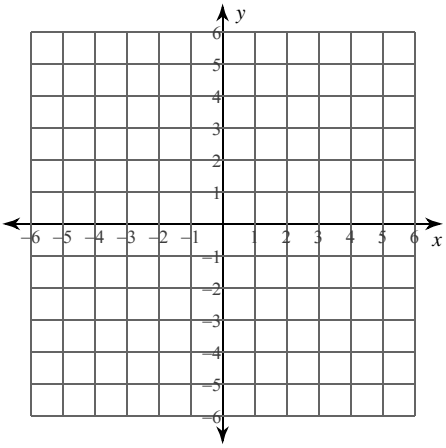

$5x + 2y = 8$

8)

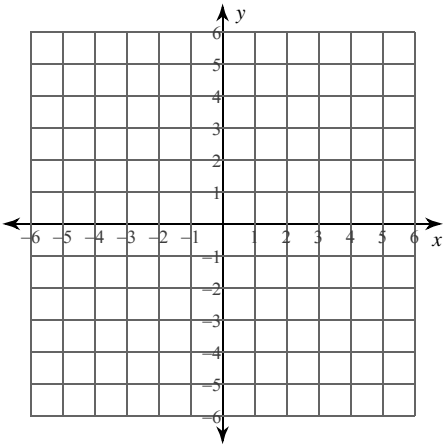

$2x - y = 5$

9)

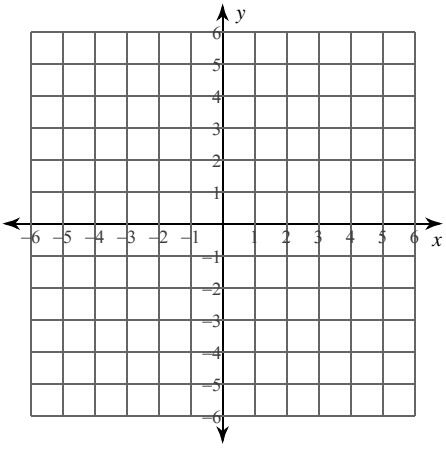

$7x + 5y = -10$

10)

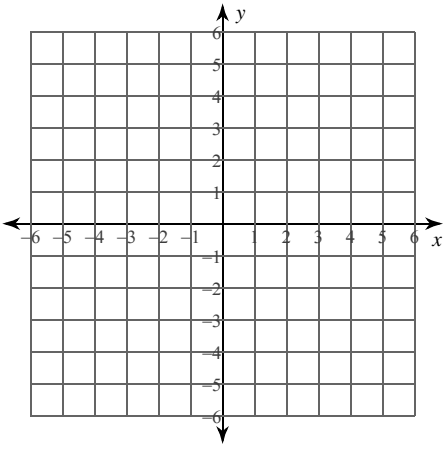

$2x + 3y = -6$

11)

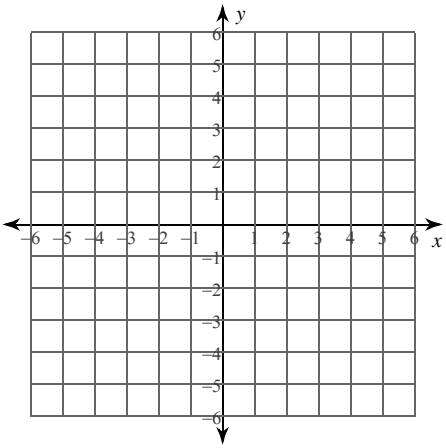

$4x + y = 0$

12)

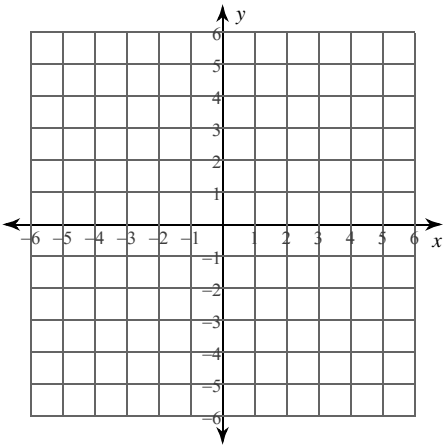

$3x + 2y = 0$

© 2017 Kuta Software LLC. All rights reserved. Made with Infinite Algebra 1.

Math 8-MLK Name_____ ID: 19

© 2017 Kuta Software LLC. All rights reserved.

Graphing Using Intercepts

Date_____ HW# 8____

(1) Graph each ODD problem by rewriting in Slope-Intercept Form.
(2) Graph each EVEN problem by finding the 'x' and 'y'--Intercepts.

1)

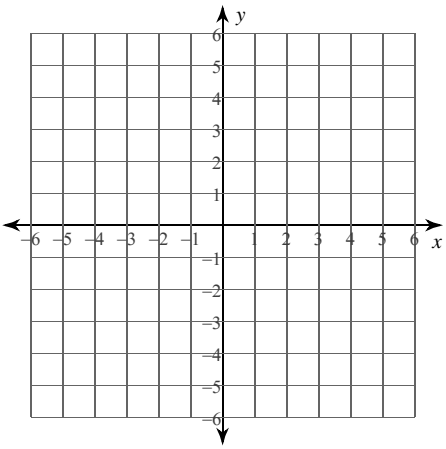

$x = -4$

2)

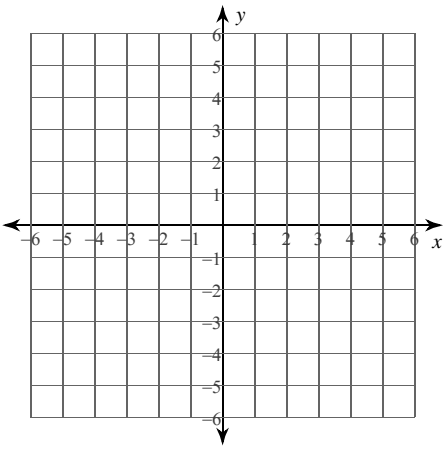

$3x + 2y = -8$

3)

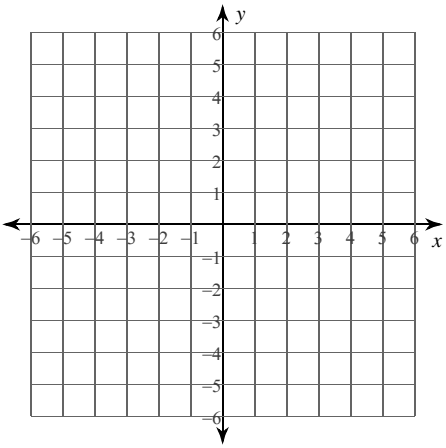

$3x - 4y = -4$

4)

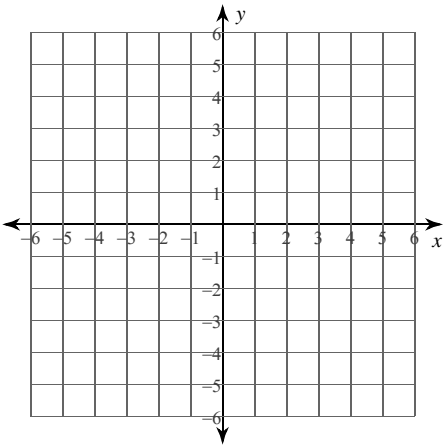

$7x - 2y = 8$

5)

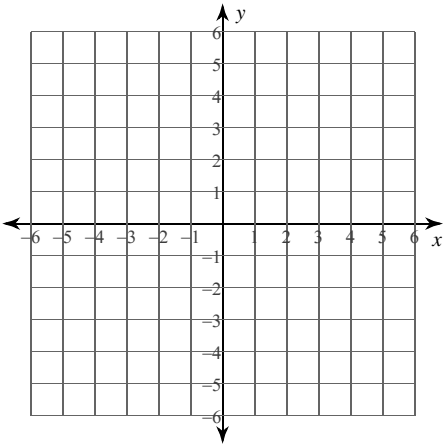

$3x + y = 2$

6)

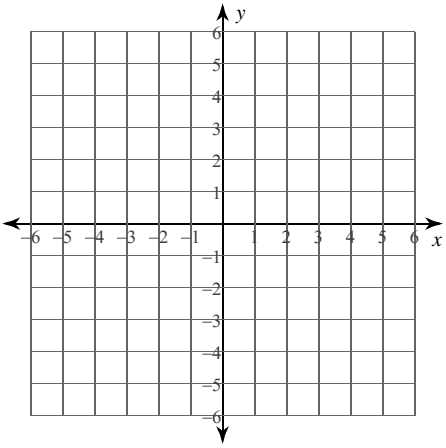

$6x + 5y = 5$

© 2017 Kuta Software LLC. All rights reserved. Made with Infinite Algebra 1.

7)

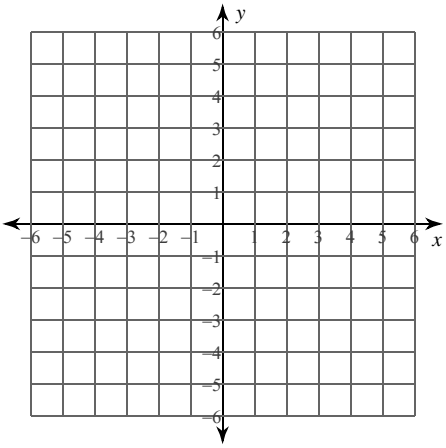

$6x + 5y = 20$

8)

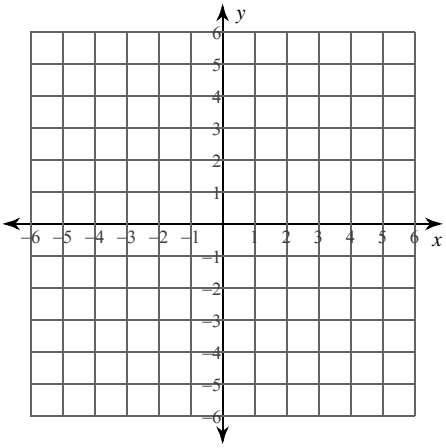

$2x + y = -4$

9)

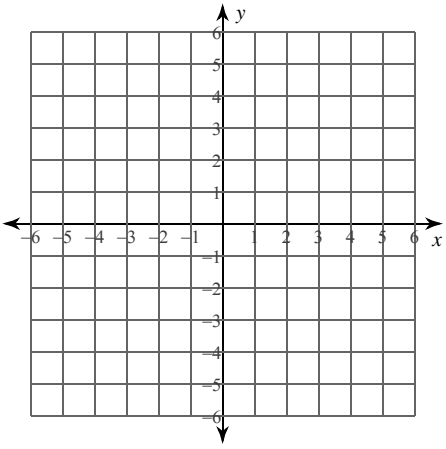

$x + y = -2$

10)

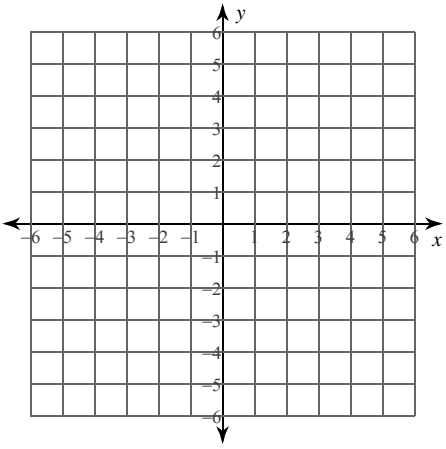

$6x + 5y = -5$

11)

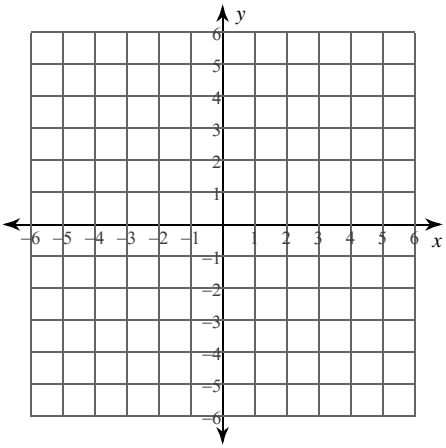

$x + y = 3$

12)

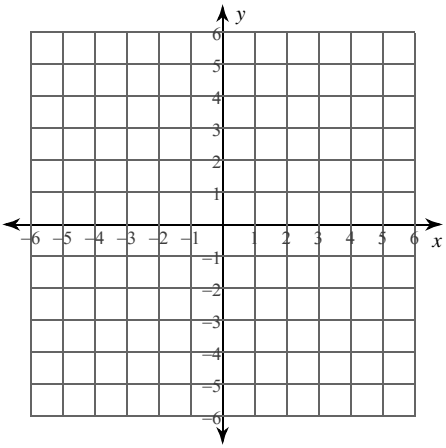

$9x + 5y = -20$

© 2017 Kuta Software LLC. All rights reserved. Made with Infinite Algebra 1.

Math 8-MLK Name_____ ID: 20

© 2017 Kuta Software LLC. All rights reserved.

Graphing Using Intercepts

Date_____ HW# 8____

(1) Graph each ODD problem by rewriting in Slope-Intercept Form.
(2) Graph each EVEN problem by finding the 'x' and 'y'--Intercepts.

1)

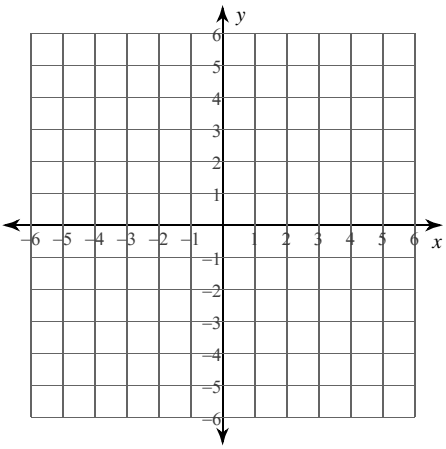

$2x - 3y = -3$

2)

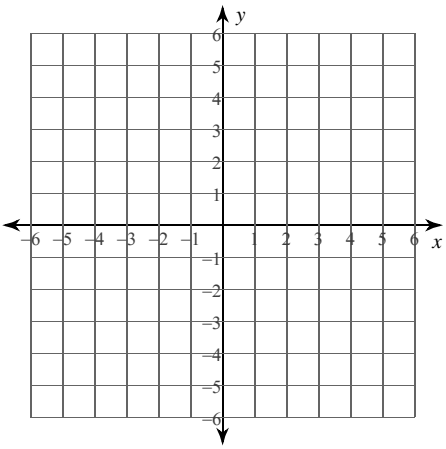

$x = 1$

3)

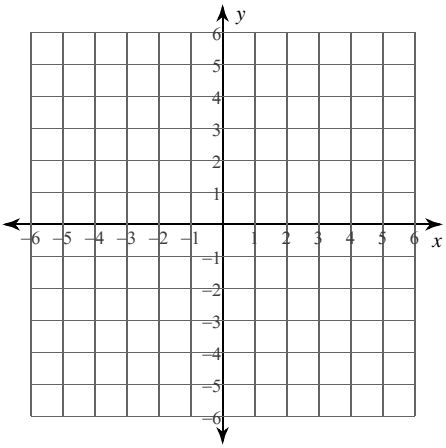

$2x + 5y = -10$

4)

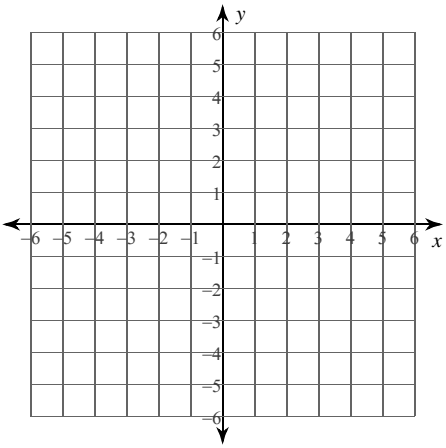

$6x + 5y = 25$

5)

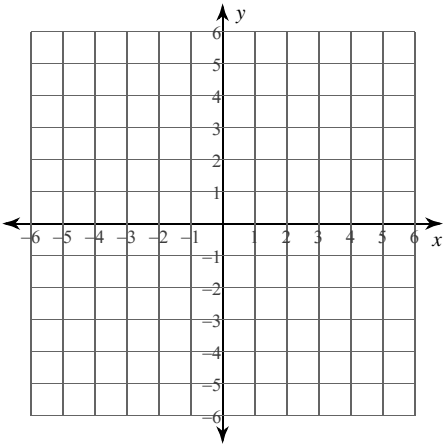

$2x + y = 4$

6)

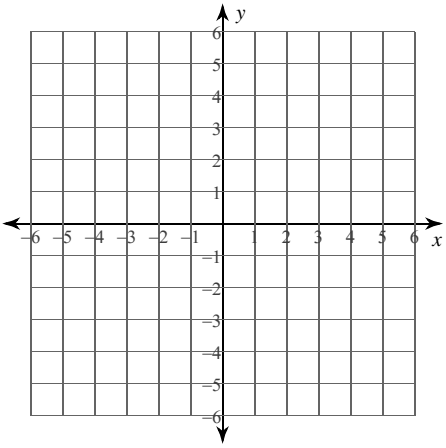

$y = -1$

© 2017 Kuta Software LLC. All rights reserved. Made with Infinite Algebra 1.

7)

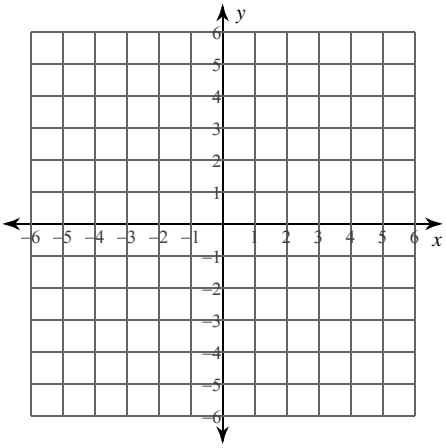

$x + y = -2$

8)

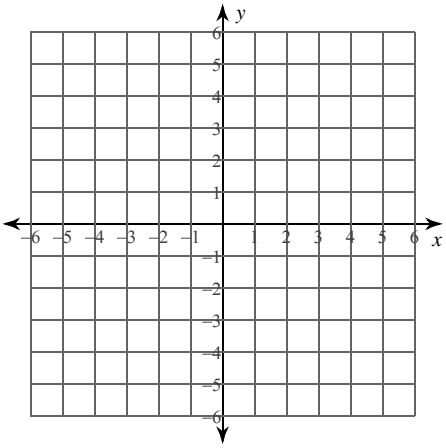

$5x + 3y = -15$

9)

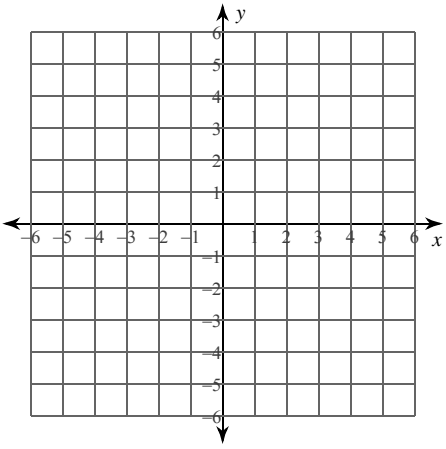

$x + y = -3$

10)

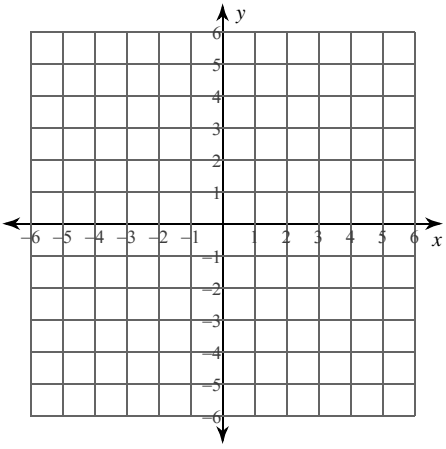

$x - y = 2$

11)

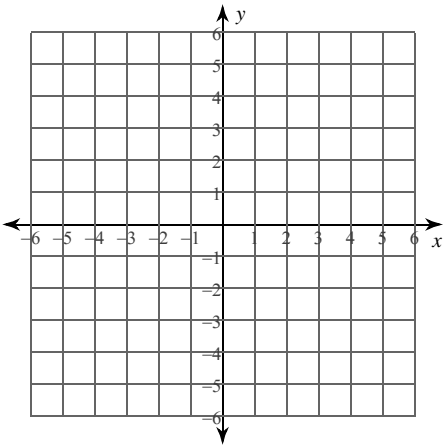

$3x + 2y = 0$

12)

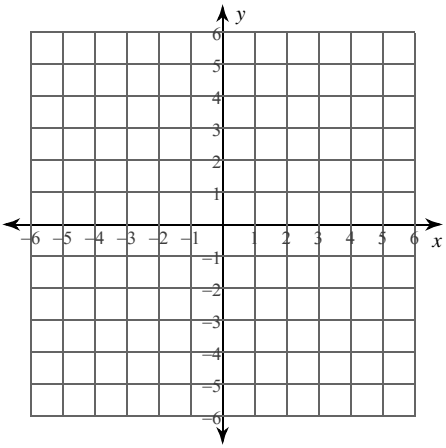

$9x + 4y = 16$

© 2017 Kuta Software LLC. All rights reserved. Made with Infinite Algebra 1.

Math 8-MLK Name_____ ID: 21

© 2017 Kuta Software LLC. All rights reserved.

Graphing Using Intercepts

Date_____ HW# 8____

(1) Graph each ODD problem by rewriting in Slope-Intercept Form.
(2) Graph each EVEN problem by finding the 'x' and 'y'--Intercepts.

1)

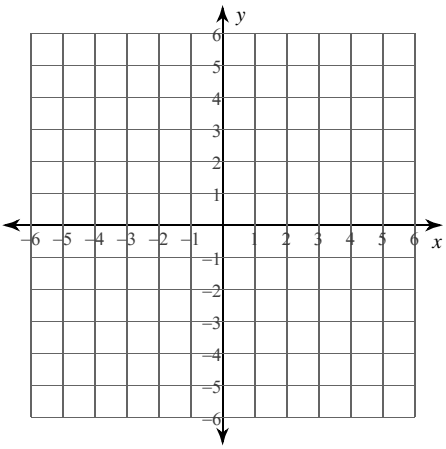

$4x - 5y = 5$

2)

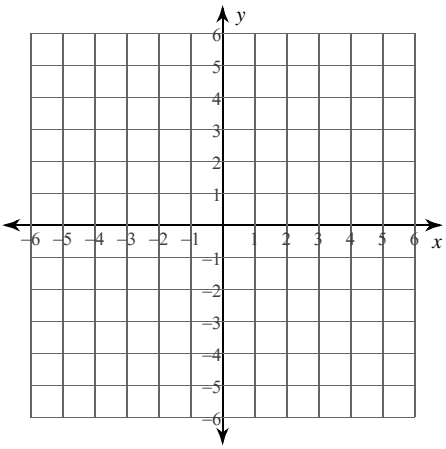

$2x - 3y = -6$

3)

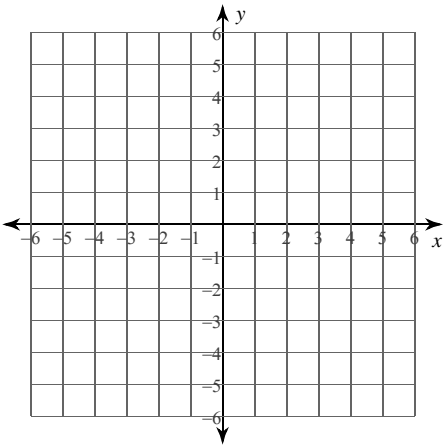

$x - y = 1$

4)

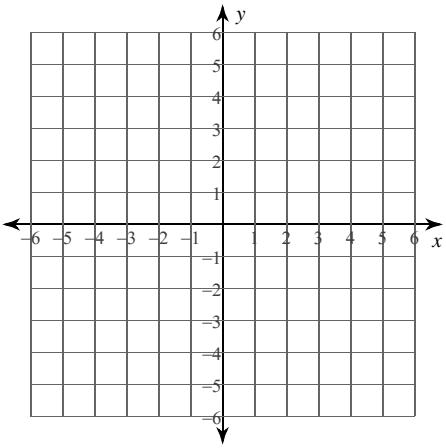

$7x - 2y = -10$

5)

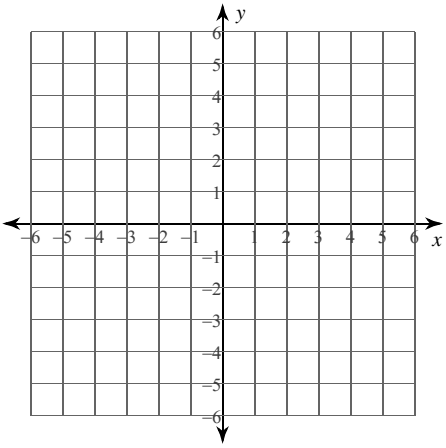

$3x + y = 4$

6)

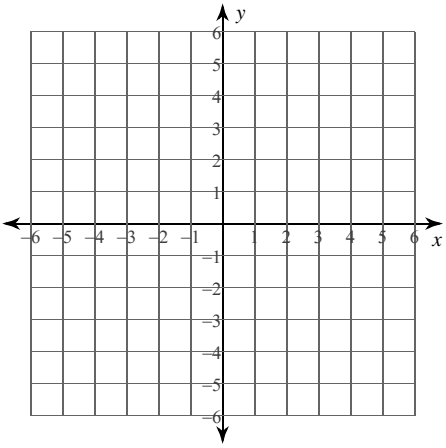

$3x + y = -1$

© 2017 Kuta Software LLC. All rights reserved. Made with Infinite Algebra 1.

7)

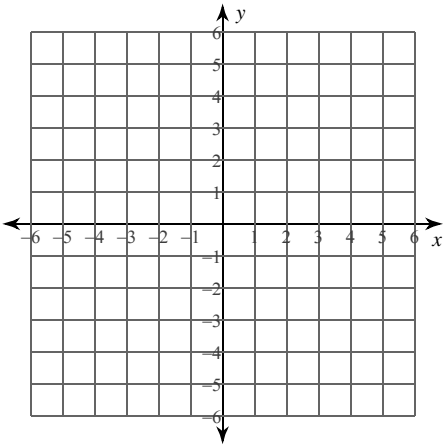

$3x + 5y = 10$

8)

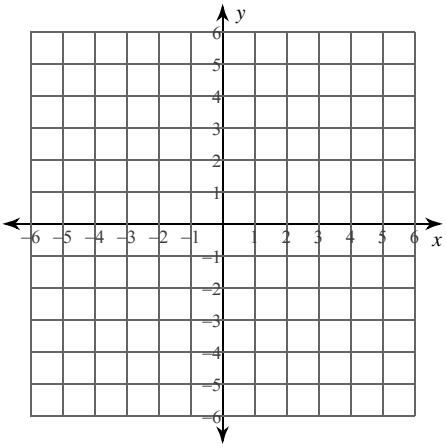

$x + y = 4$

9)

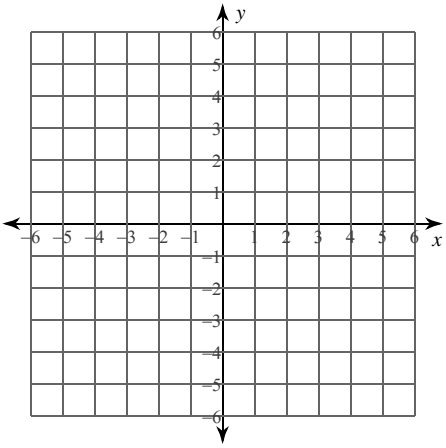

$x = -1$

10)

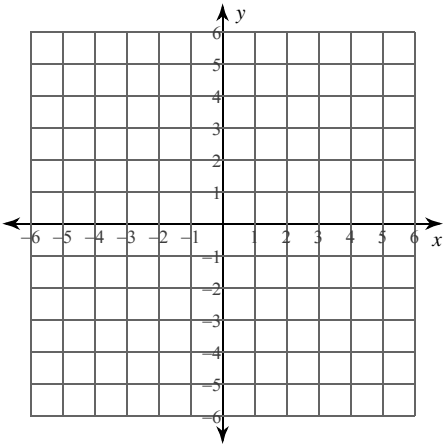

$3x + 4y = -16$

11)

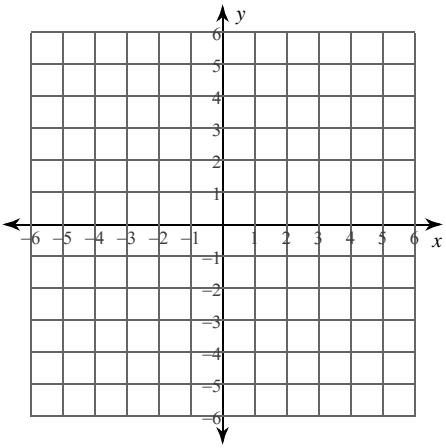

$5x + y = -5$

12)

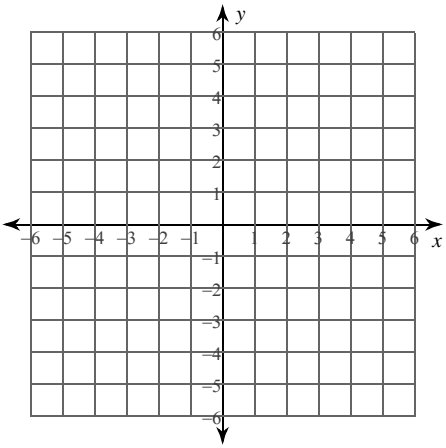

$4x - 5y = 0$

© 2017 Kuta Software LLC. All rights reserved. Made with Infinite Algebra 1.

Math 8-MLK Name_____ ID: 22

© 2017 Kuta Software LLC. All rights reserved.

Graphing Using Intercepts

Date_____ HW# 8____

(1) Graph each ODD problem by rewriting in Slope-Intercept Form.
(2) Graph each EVEN problem by finding the 'x' and 'y'--Intercepts.

1)

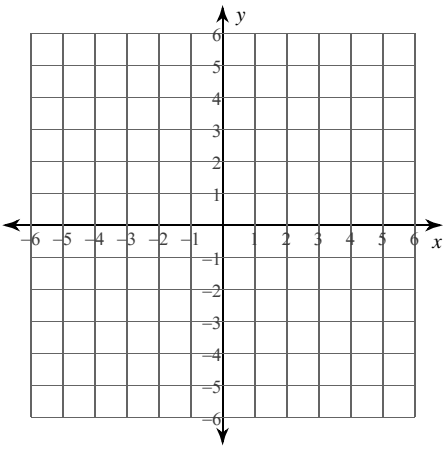

$x = -5$

2)

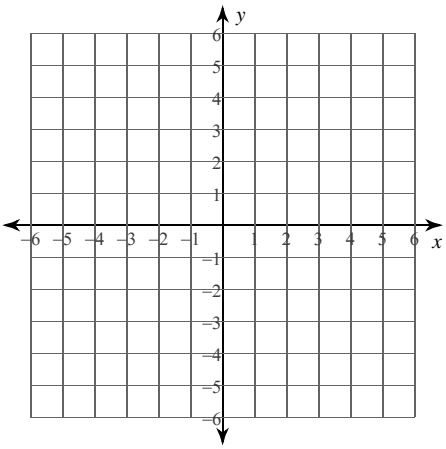

$x - y = 4$

3)

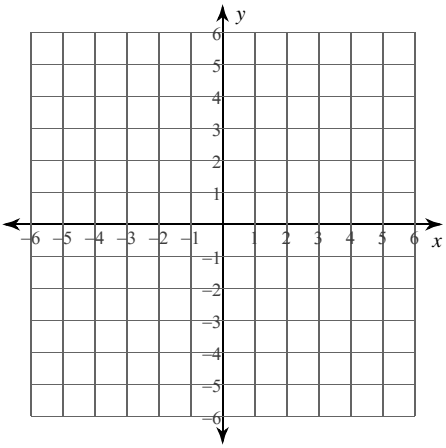

$5x - y = -3$

4)

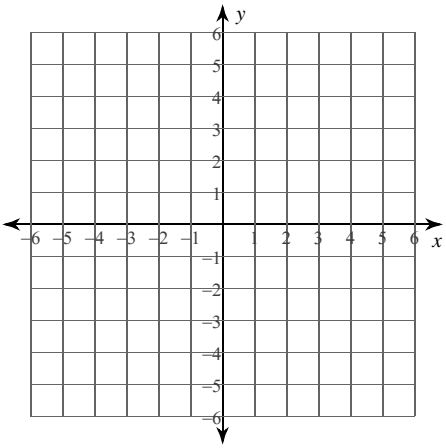

$7x - 4y = -8$

5)

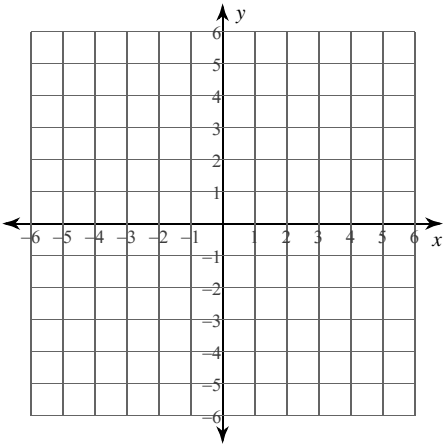

$2x - 5y = 5$

6)

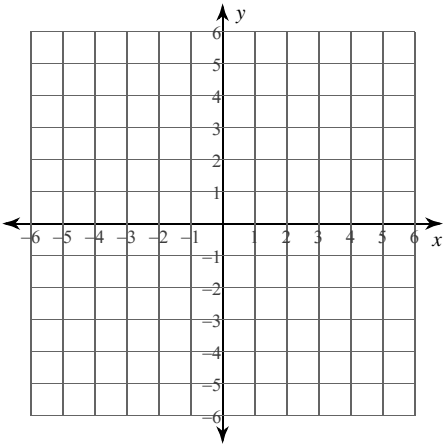

$4x + y = 2$

© 2017 Kuta Software LLC. All rights reserved. Made with Infinite Algebra 1.

7)

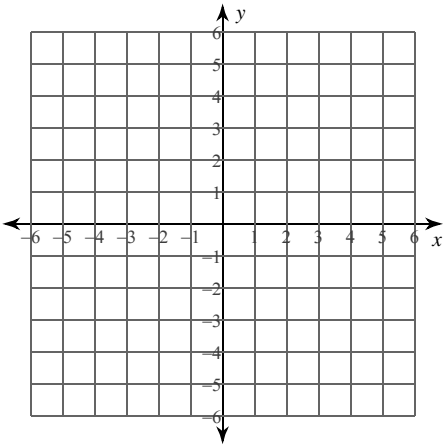

$6x + 5y = -15$

8)

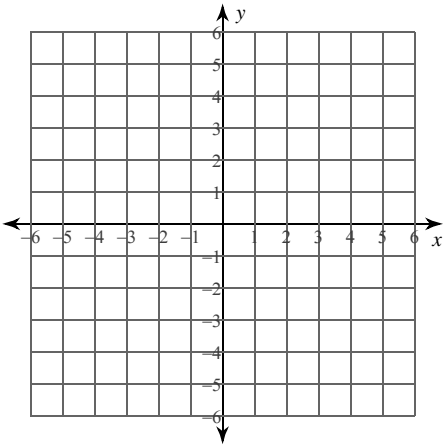

$4x + 5y = -10$

9)

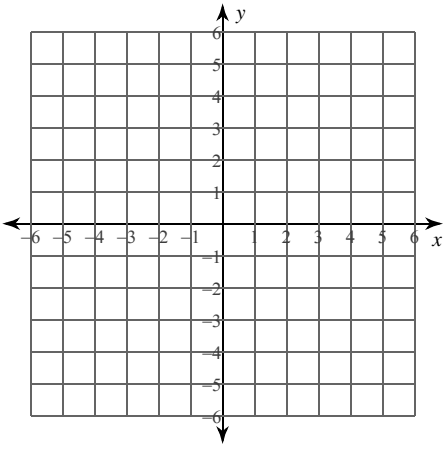

$x - 2y = -2$

10)

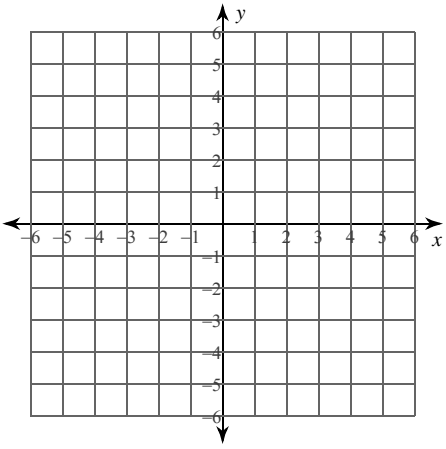

$x = -4$

11)

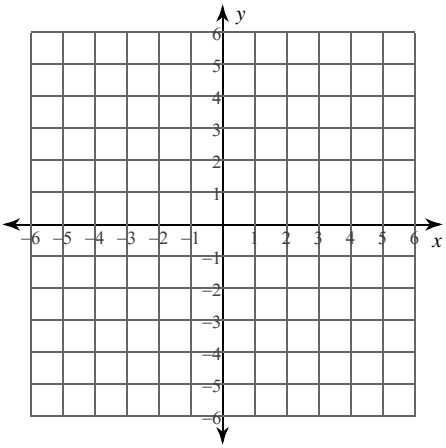

$4x - y = -4$

12)

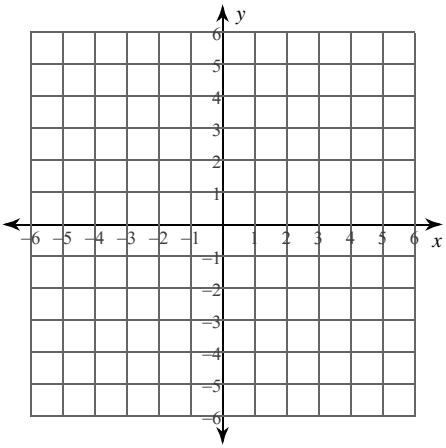

$3x - 4y = -8$

© 2017 Kuta Software LLC. All rights reserved. Made with Infinite Algebra 1.

Math 8-MLK Name_____ ID: 23

© 2017 Kuta Software LLC. All rights reserved.

Graphing Using Intercepts

Date_____ HW# 8____

(1) Graph each ODD problem by rewriting in Slope-Intercept Form.
(2) Graph each EVEN problem by finding the 'x' and 'y'--Intercepts.

1)

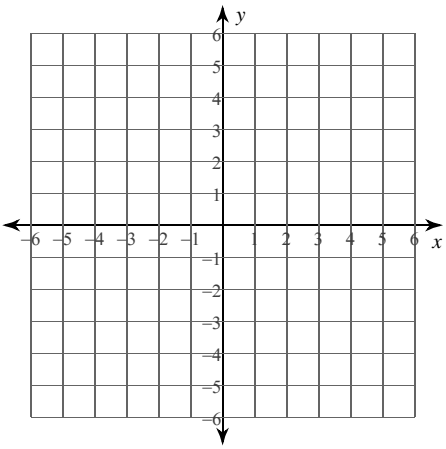

$y = -1$

2)

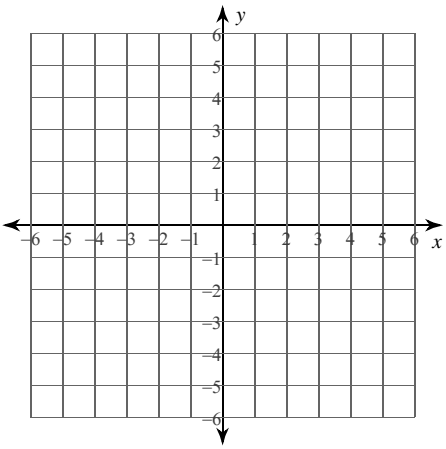

$7x + 2y = -6$

3)

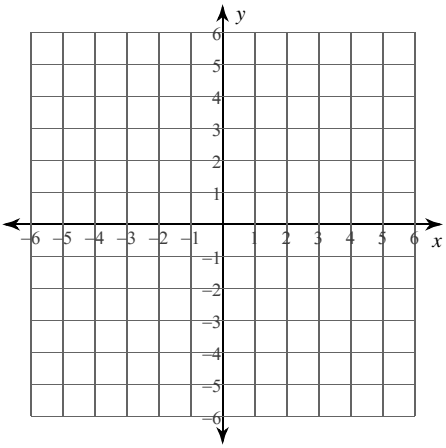

$9x + 2y = -10$

4)

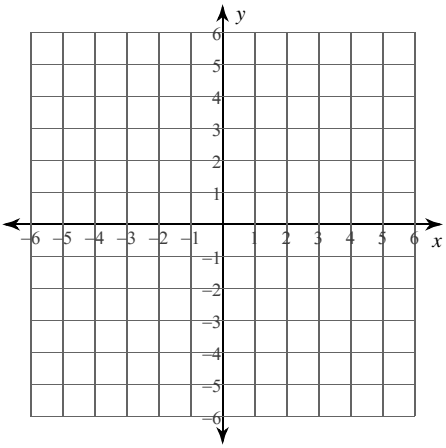

$2x - y = -5$

5)

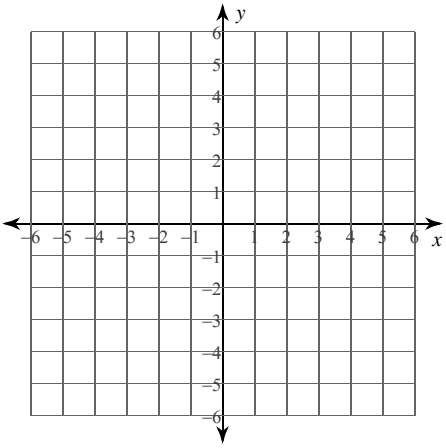

$2x - y = 1$

6)

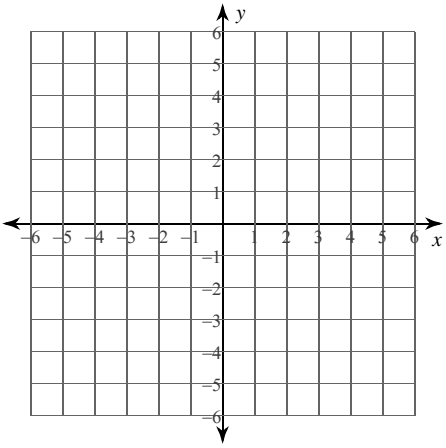

$5x + 3y = 0$

© 2017 Kuta Software LLC. All rights reserved. Made with Infinite Algebra 1.

7)

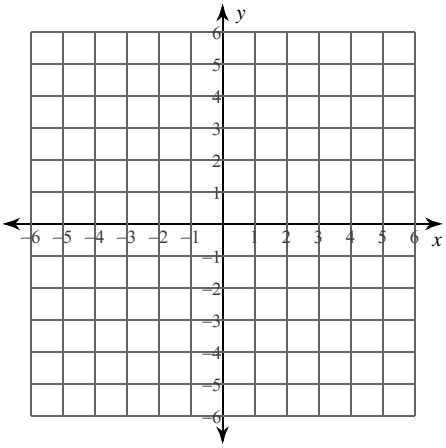

$5x + 2y = -10$

8)

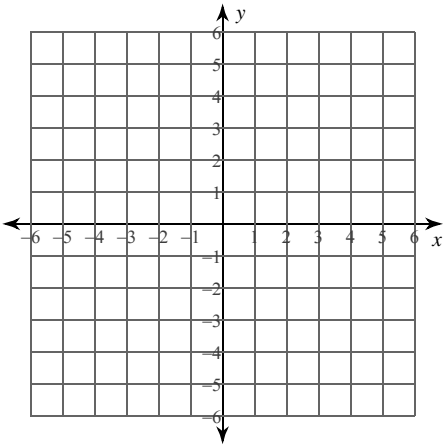

$4x - 5y = 10$

9)

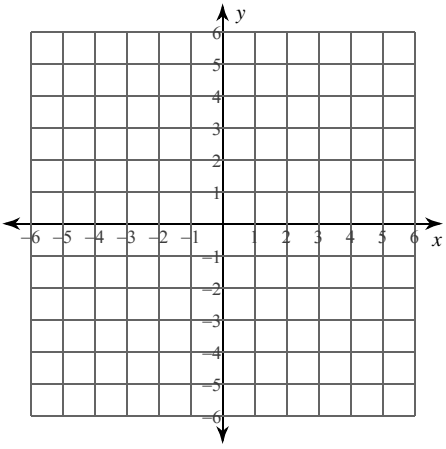

$x + y = 2$

10)

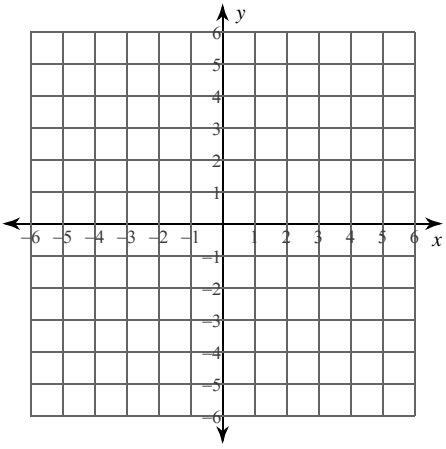

$7x - y = 5$

11)

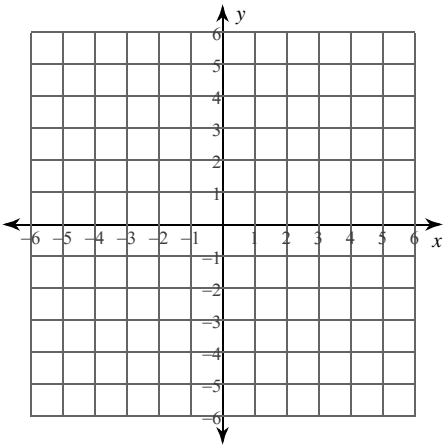

$x - y = -3$

12)

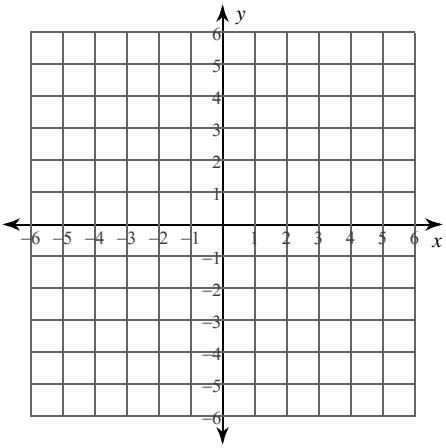

$5x + 2y = 6$

© 2017 Kuta Software LLC. All rights reserved. Made with Infinite Algebra 1.

Math 8-MLK Name_____ ID: 24

© 2017 Kuta Software LLC. All rights reserved.

Graphing Using Intercepts

Date_____ HW# 8____

(1) Graph each ODD problem by rewriting in Slope-Intercept Form.
(2) Graph each EVEN problem by finding the 'x' and 'y'--Intercepts.

1)

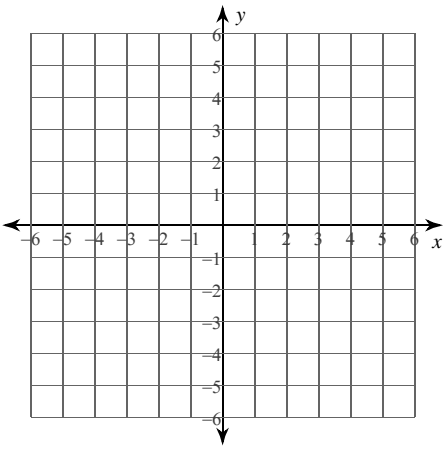

$x - 5y = -15$

2)

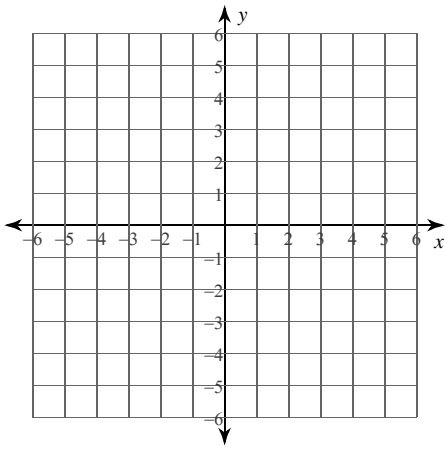

$6x + y = -4$

3)

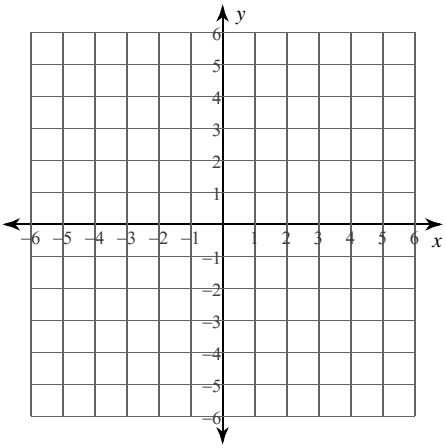

$6x - 5y = 25$

4)

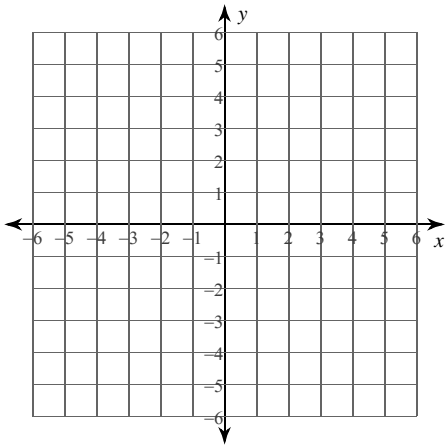

$x = -1$

5)

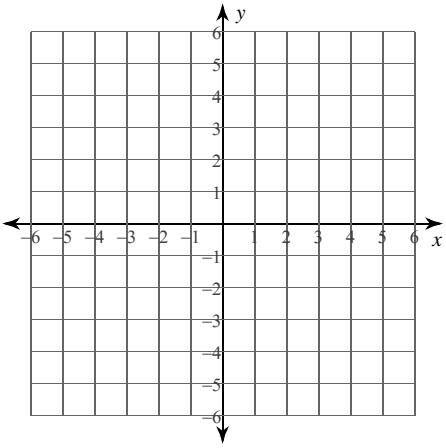

$4x + 3y = -15$

6)

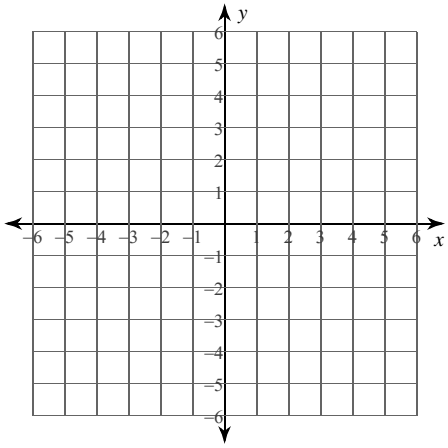

$3x + 2y = -2$

© 2017 Kuta Software LLC. All rights reserved. Made with Infinite Algebra 1.

7)

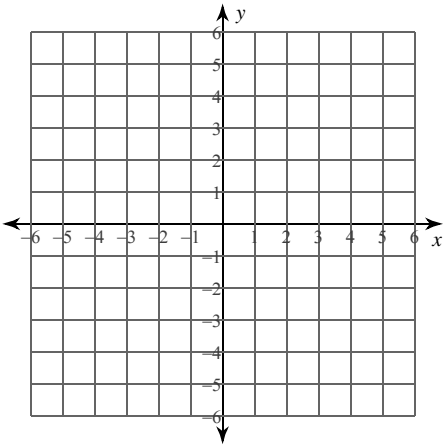

$x + 5y = 5$

8)

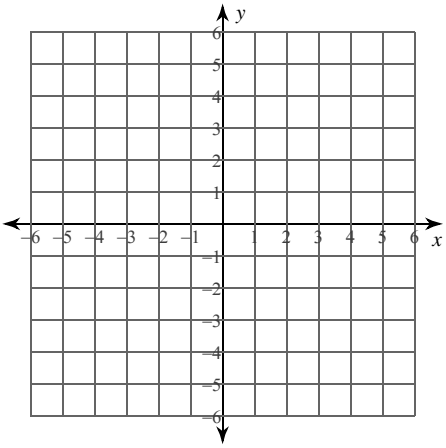

$x - 3y = -12$

9)

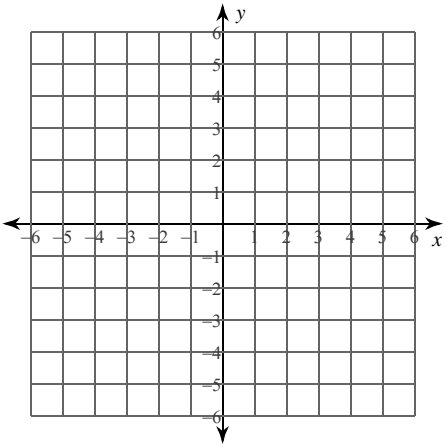

$5x - 3y = 6$

10)

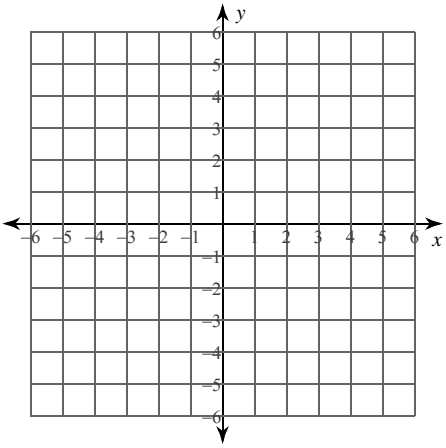

$x = 0$

11)

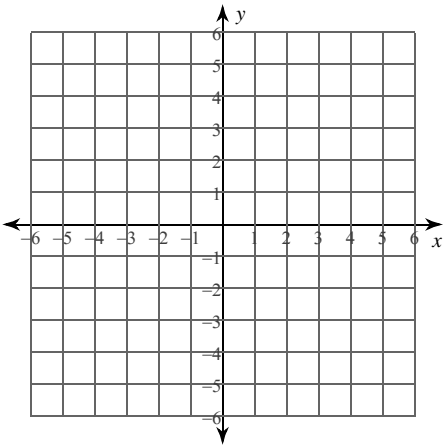

$x - 3y = -6$

12)

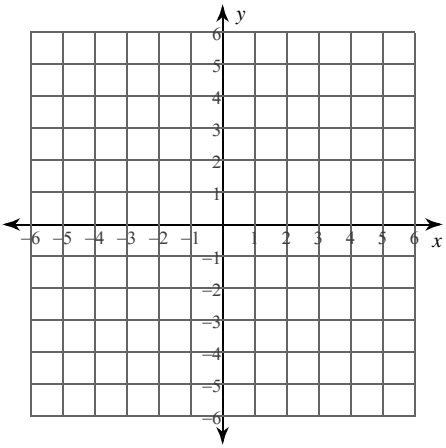

$4x + y = -5$

© 2017 Kuta Software LLC. All rights reserved. Made with Infinite Algebra 1.

Math 8-MLK Name_____ ID: 25

© 2017 Kuta Software LLC. All rights reserved.

Graphing Using Intercepts

Date_____ HW# 8____

(1) Graph each ODD problem by rewriting in Slope-Intercept Form.
(2) Graph each EVEN problem by finding the 'x' and 'y'--Intercepts.

1)

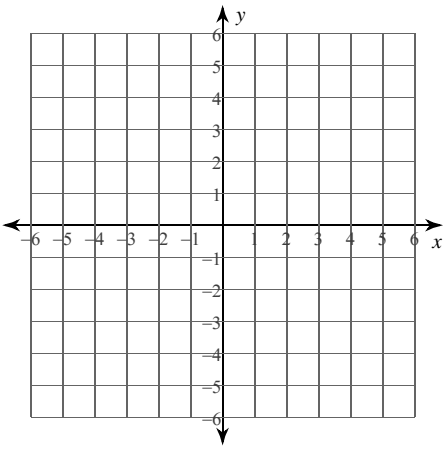

$x = -3$

2)

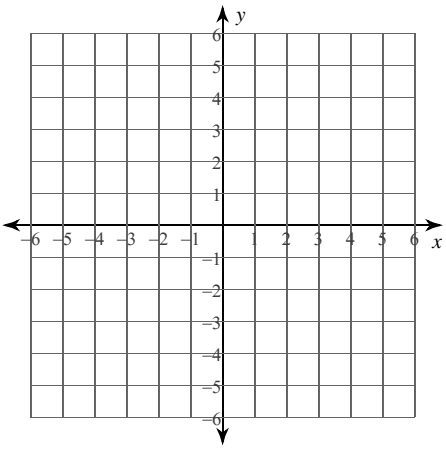

$4x + 5y = 15$

3)

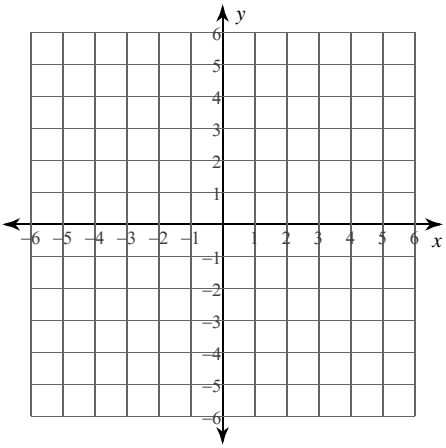

$x + y = 2$

4)

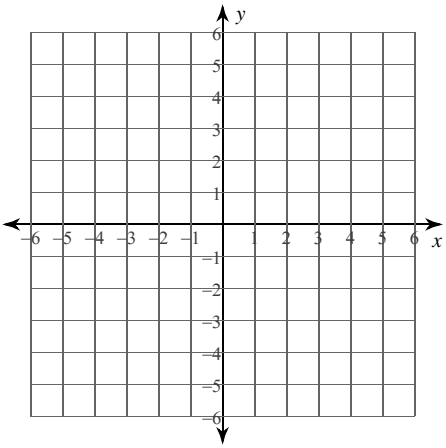

$5x - 4y = -20$

5)

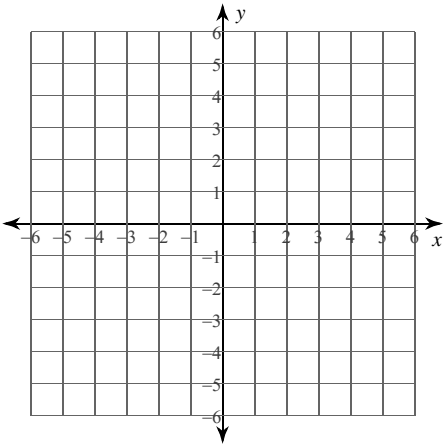

$y = 2$

6)

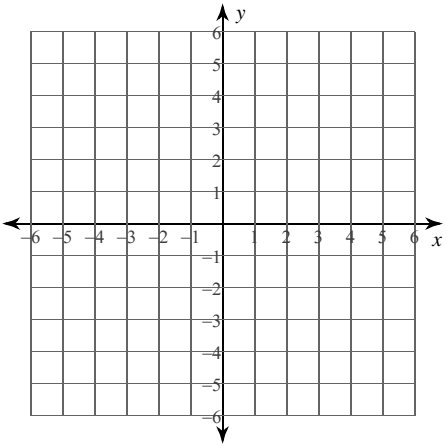

$3x + y = 2$

© 2017 Kuta Software LLC. All rights reserved. Made with Infinite Algebra 1.

7)

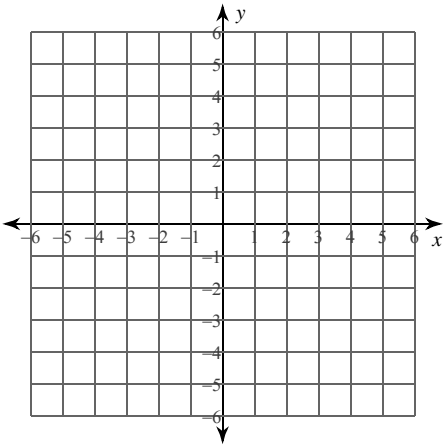

$x - y = 0$

8)

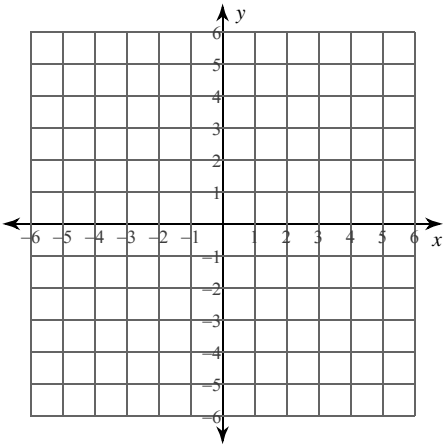

$7x - 5y = 20$

9)

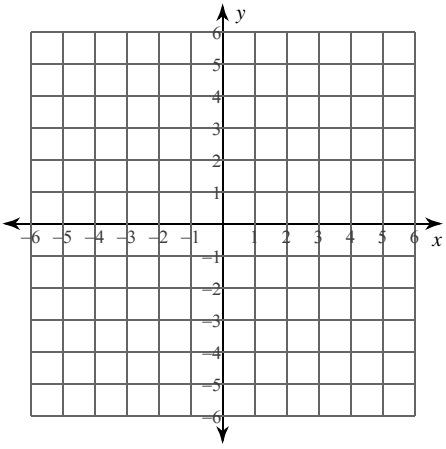

$4x + y = -3$

10)

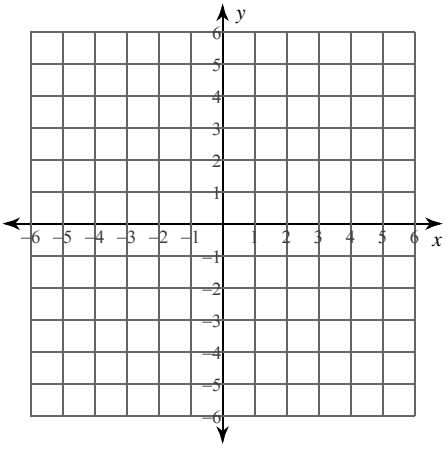

$x + y = 0$

11)

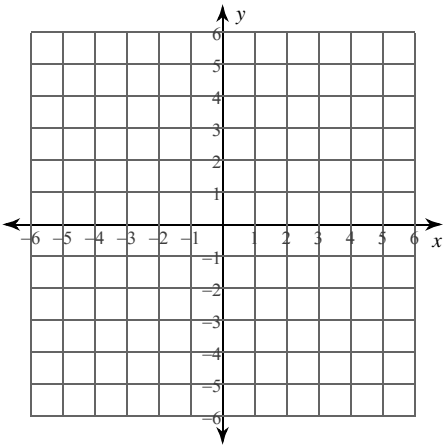

$x + y = -3$

12)

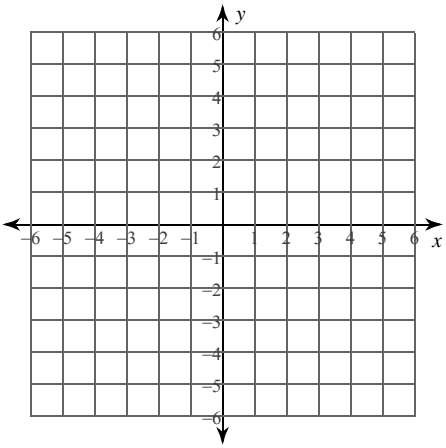

$2x - 5y = 20$

© 2017 Kuta Software LLC. All rights reserved. Made with Infinite Algebra 1.

Math 8-MLK Name_____ ID: 26

© 2017 Kuta Software LLC. All rights reserved.

Graphing Using Intercepts

Date_____ HW# 8____

(1) Graph each ODD problem by rewriting in Slope-Intercept Form.
(2) Graph each EVEN problem by finding the 'x' and 'y'--Intercepts.

1)

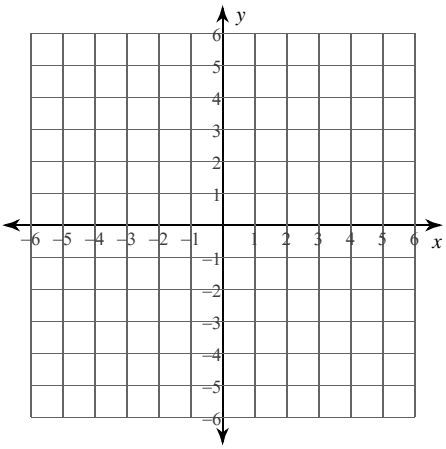

$2x - 3y = 12$

2)

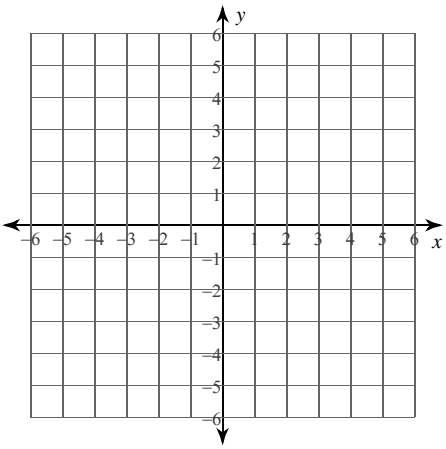

$4x - 3y = 15$

3)

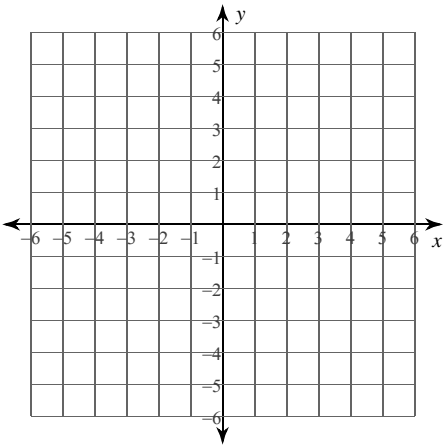

$x = -3$

4)

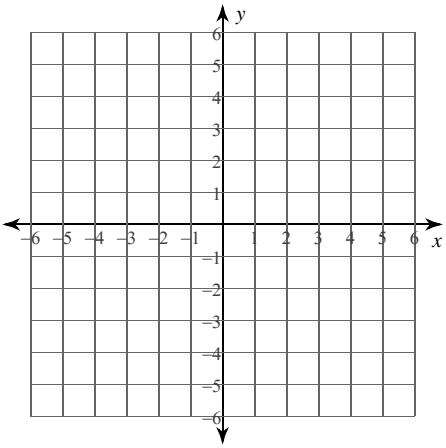

$4x + y = -1$

5)

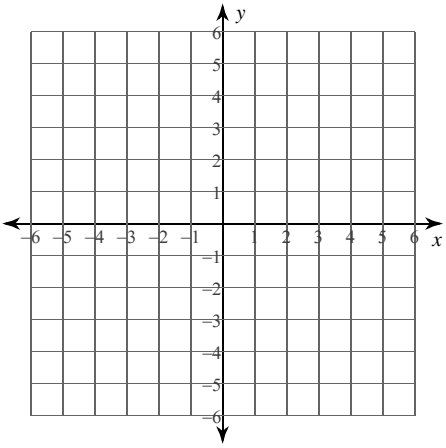

$x - 4y = 8$

6)

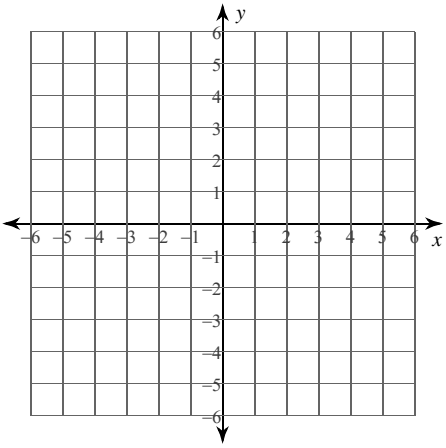

$y = -2$

© 2017 Kuta Software LLC. All rights reserved. Made with Infinite Algebra 1.

7)

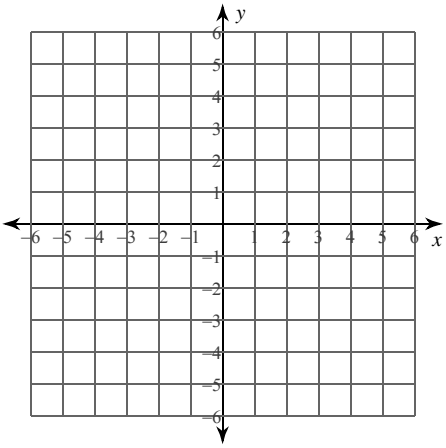

$x - y = -1$

8)

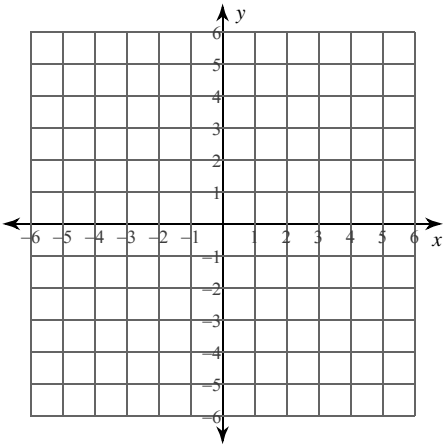

$x - y = 3$

9)

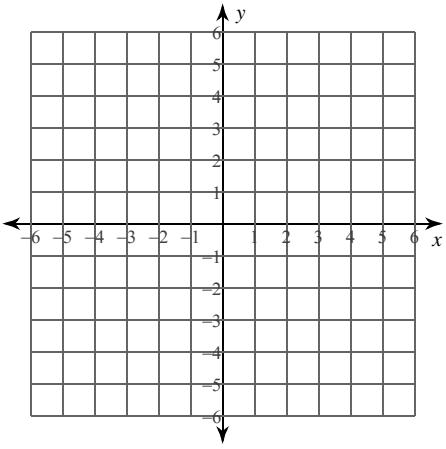

$y = 3$

10)

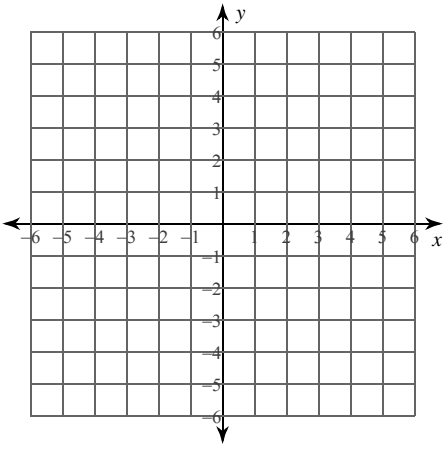

$4x + y = 5$

11)

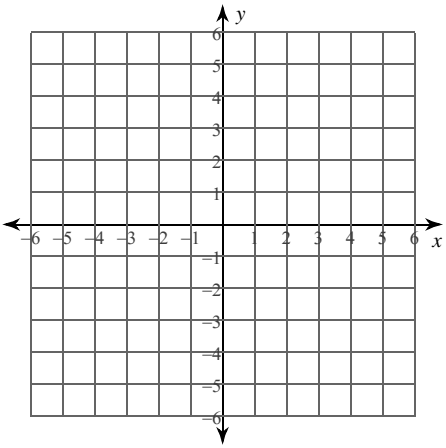

$3x + y = 0$

12)

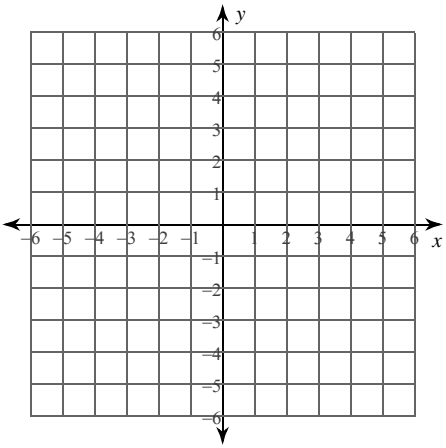

$5x - y = 0$

© 2017 Kuta Software LLC. All rights reserved. Made with Infinite Algebra 1.

Math 8-MLK Name_____ ID: 27

© 2017 Kuta Software LLC. All rights reserved.

Graphing Using Intercepts

Date_____ HW# 8____

(1) Graph each ODD problem by rewriting in Slope-Intercept Form.
(2) Graph each EVEN problem by finding the 'x' and 'y'--Intercepts.

1)

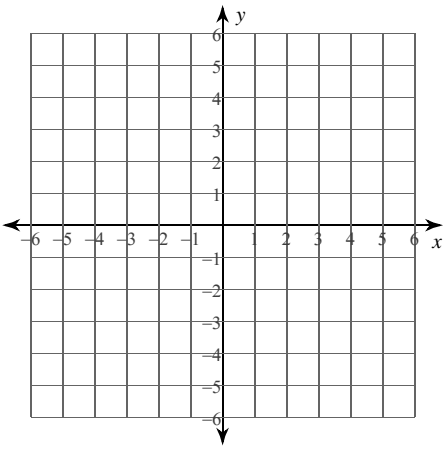

$6x - y = -4$

2)

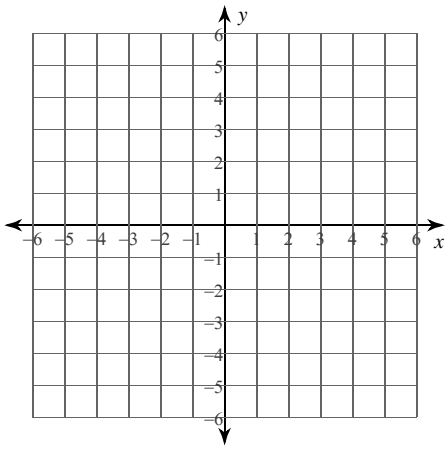

$x - y = -2$

3)

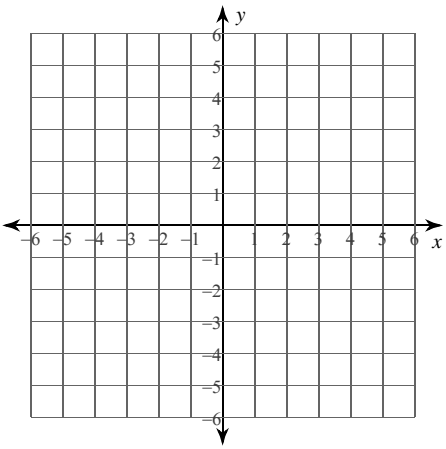

$3x - y = 0$

4)

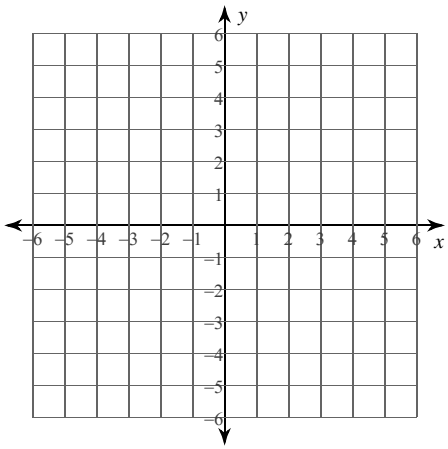

$3x + 5y = 0$

5)

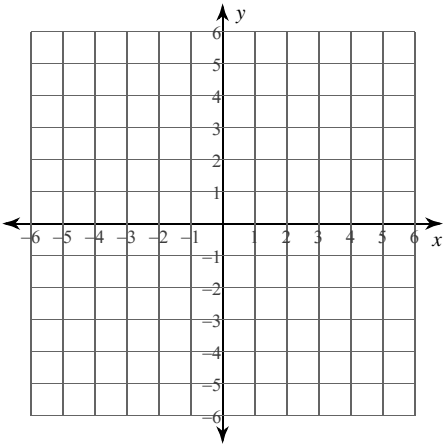

$3x - 5y = -10$

6)

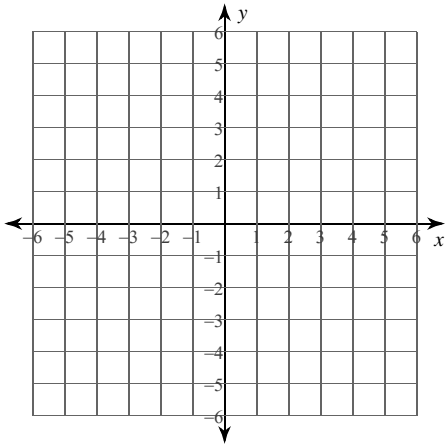

$x + 5y = -5$

© 2017 Kuta Software LLC. All rights reserved. Made with Infinite Algebra 1.

7)

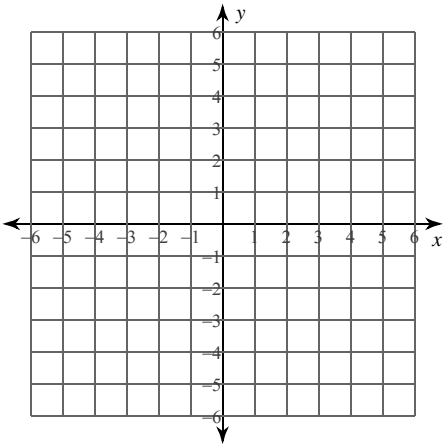

$x + y = -3$

8)

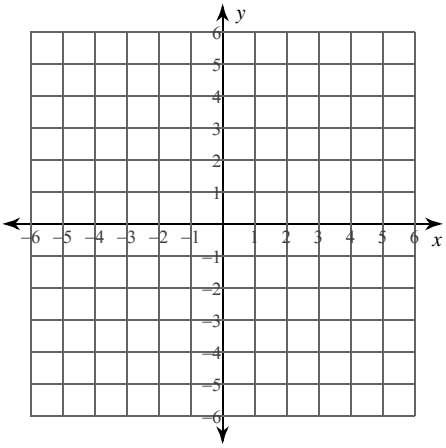

$x - 2y = 0$

9)

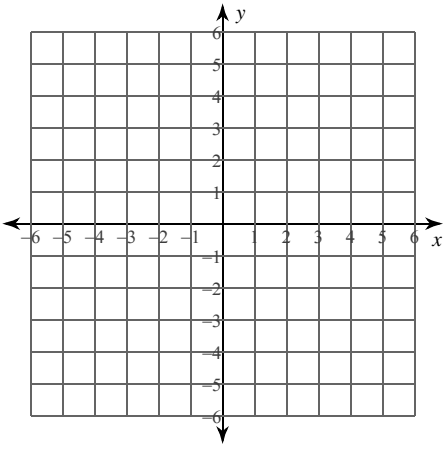

$x + y = -4$

10)

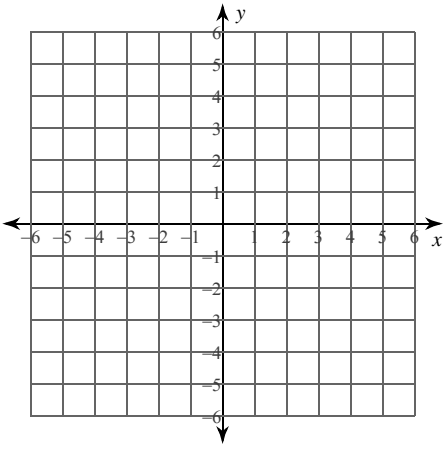

$2x + y = -5$

11)

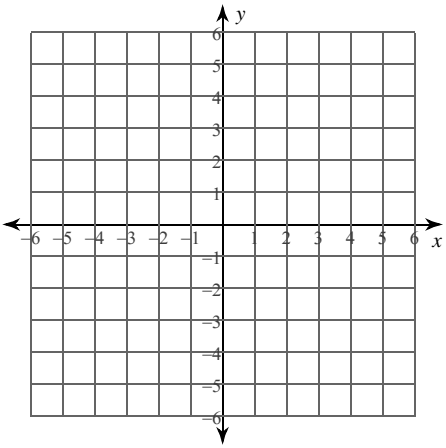

$2x + y = -4$

12)

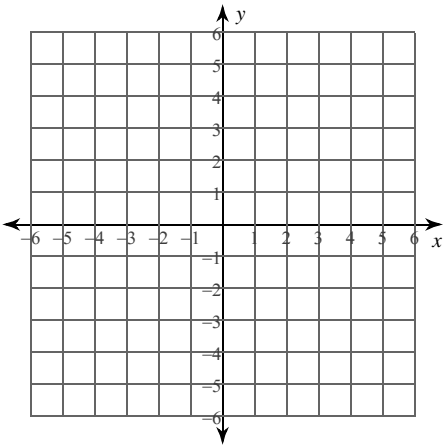

$x + 2y = 2$

© 2017 Kuta Software LLC. All rights reserved. Made with Infinite Algebra 1.

Math 8-MLK Name_____ ID: 28

© 2017 Kuta Software LLC. All rights reserved.

Graphing Using Intercepts

Date_____ HW# 8____

(1) Graph each ODD problem by rewriting in Slope-Intercept Form.
(2) Graph each EVEN problem by finding the 'x' and 'y'--Intercepts.

1)

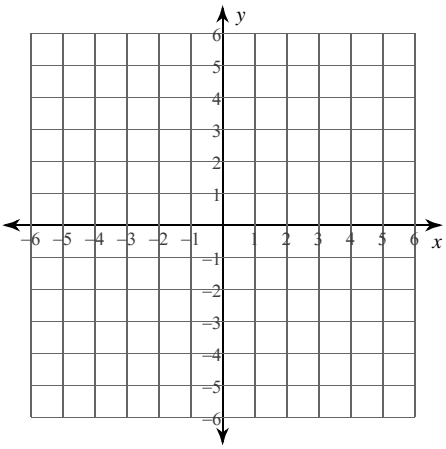

$5x - 2y = 6$

2)

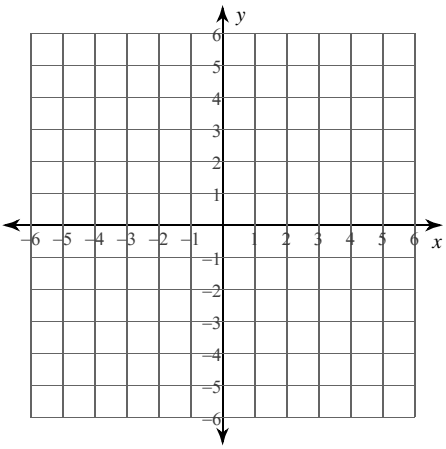

$x - 4y = -4$

3)

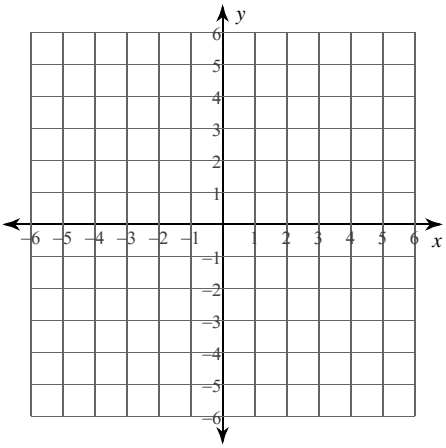

$y = 2$

4)

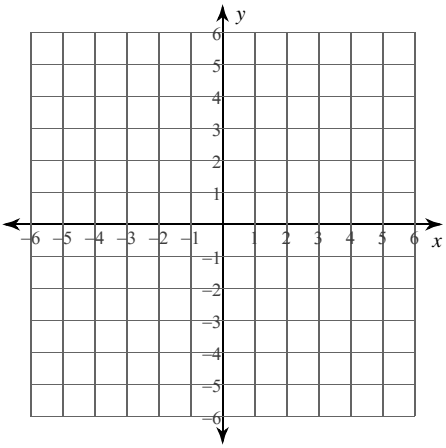

$4x - y = -4$

5)

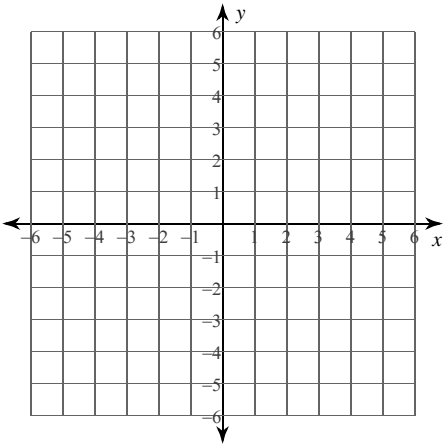

$x - 3y = 3$

6)

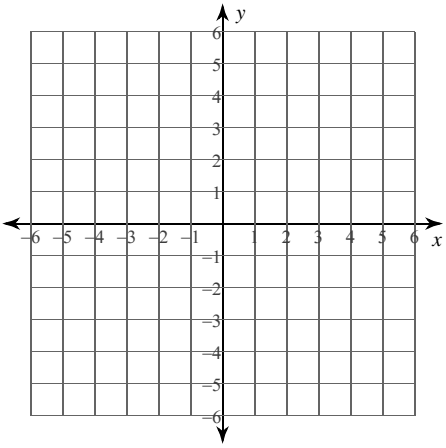

$x + 2y = 10$

© 2017 Kuta Software LLC. All rights reserved. Made with Infinite Algebra 1.

7)

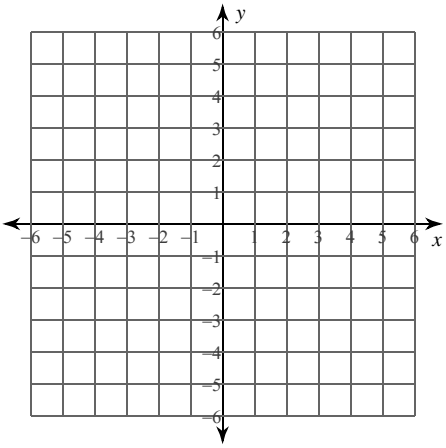

$5x + 4y = -8$

8)

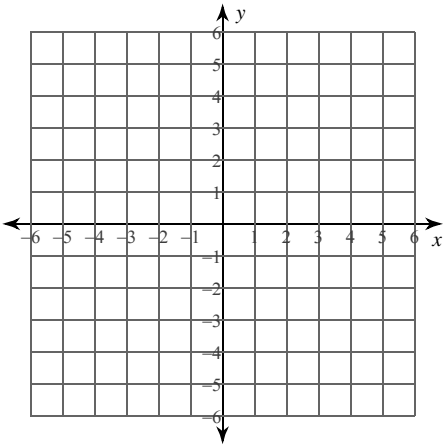

$5x - y = -5$

9)

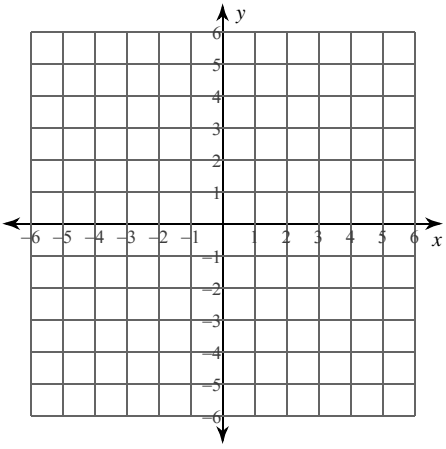

$7x - y = -4$

10)

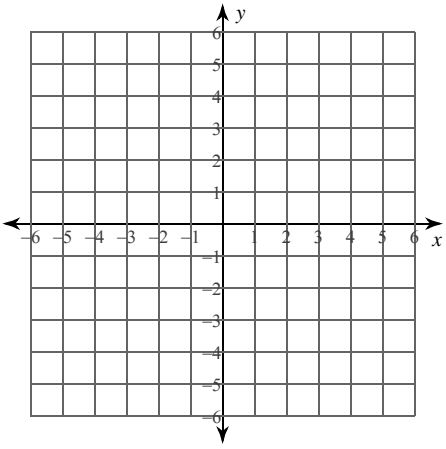

$x + y = 1$

11)

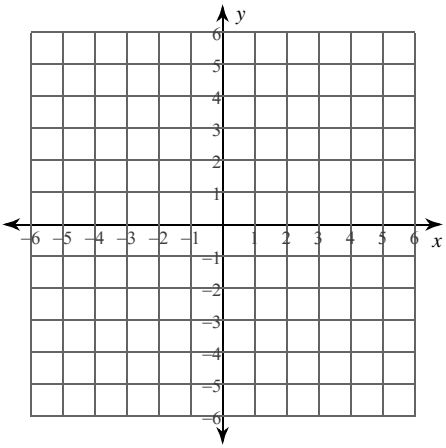

$x - y = 1$

12)

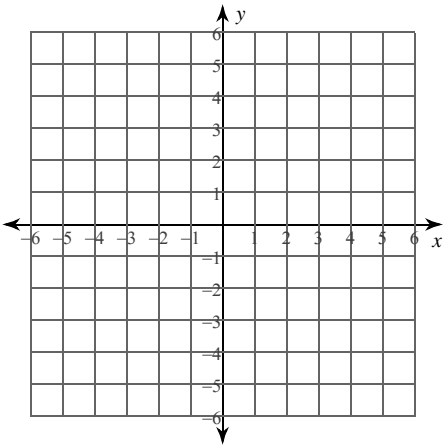

$y = 1$

© 2017 Kuta Software LLC. All rights reserved. Made with Infinite Algebra 1.

Math 8-MLK Name_____ ID: 29

© 2017 Kuta Software LLC. All rights reserved.

Graphing Using Intercepts

Date_____ HW# 8____

(1) Graph each ODD problem by rewriting in Slope-Intercept Form.
(2) Graph each EVEN problem by finding the 'x' and 'y'--Intercepts.

1)

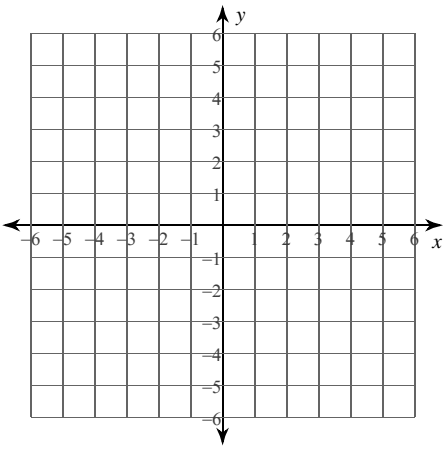

$5x - 2y = -10$

2)

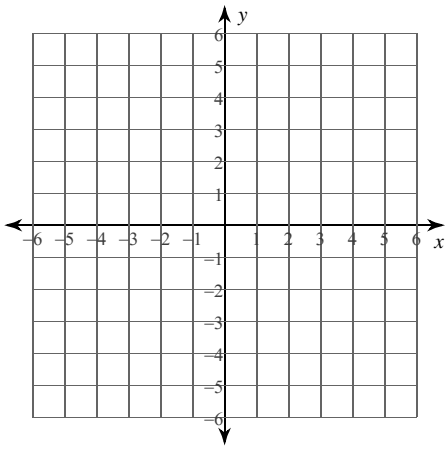

$4x - 3y = 12$

3)

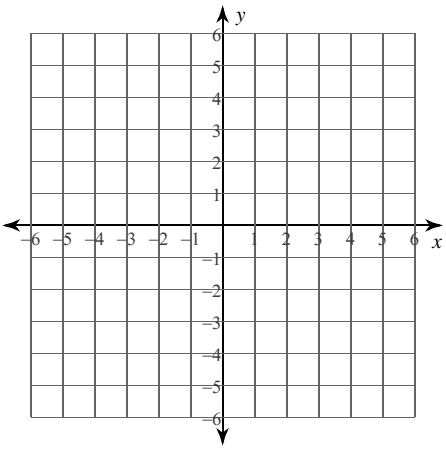

$x - 3y = 12$

4)

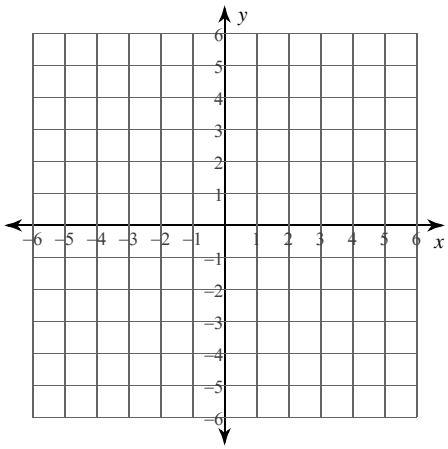

$3x - 5y = -25$

5)

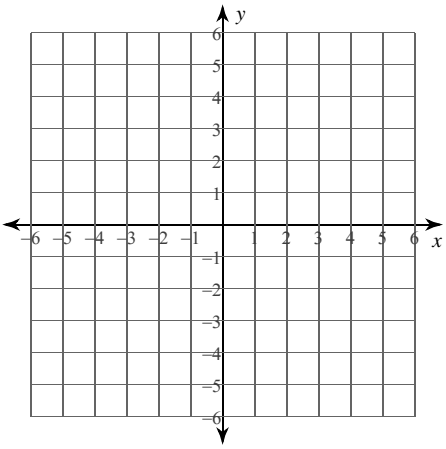

$x - 5y = 0$

6)

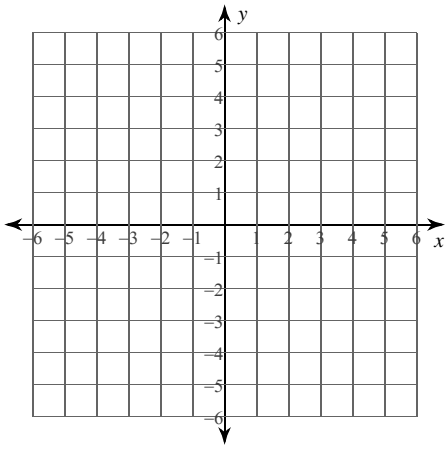

$x - y = 0$

© 2017 Kuta Software LLC. All rights reserved. Made with Infinite Algebra 1.

7)

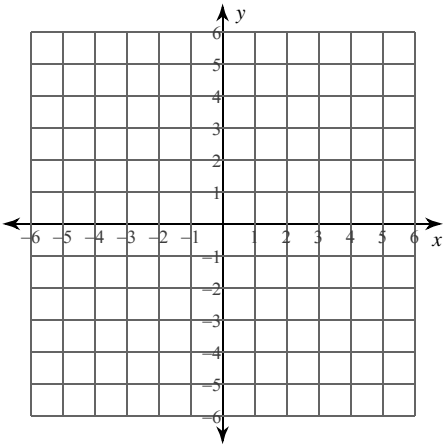

$3x - 2y = -4$

8)

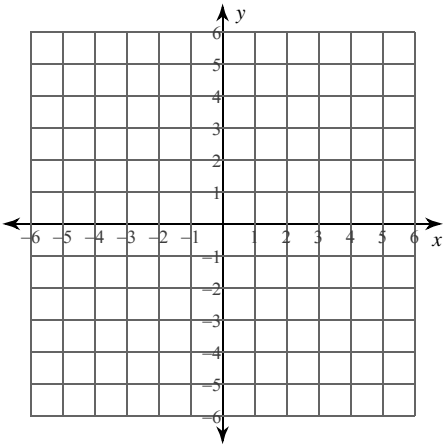

$4x + y = 4$

9)

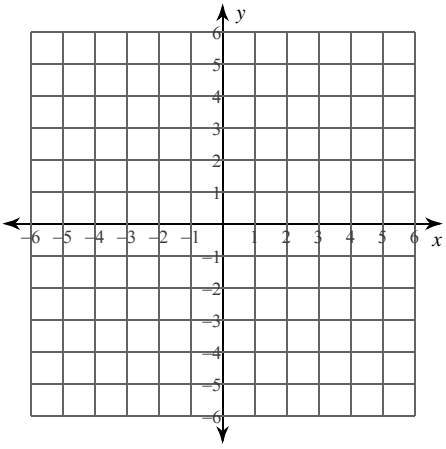

$x - y = 4$

10)

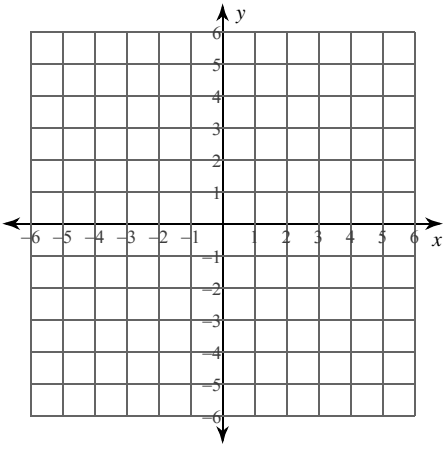

$x = 0$

11)

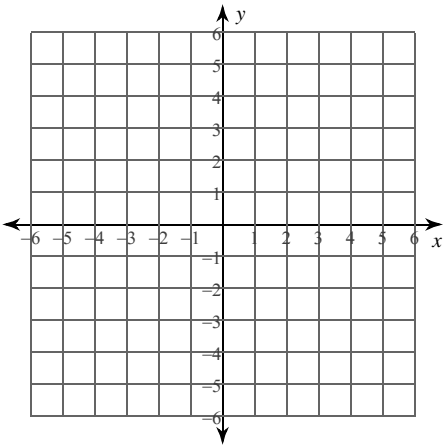

$y = 4$

12)

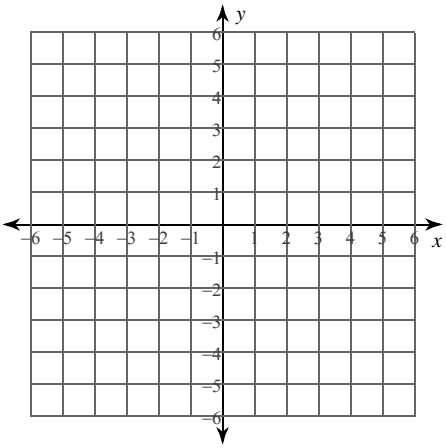

$7x - 2y = -10$

© 2017 Kuta Software LLC. All rights reserved. Made with Infinite Algebra 1.

Math 8-MLK Name_____ ID: 30

© 2017 Kuta Software LLC. All rights reserved.

Graphing Using Intercepts

Date_____ HW# 8____

(1) Graph each ODD problem by rewriting in Slope-Intercept Form.
(2) Graph each EVEN problem by finding the 'x' and 'y'--Intercepts.

1)

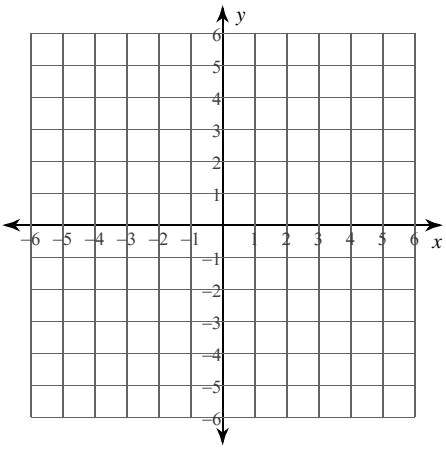

$4x - 3y = 12$

2)

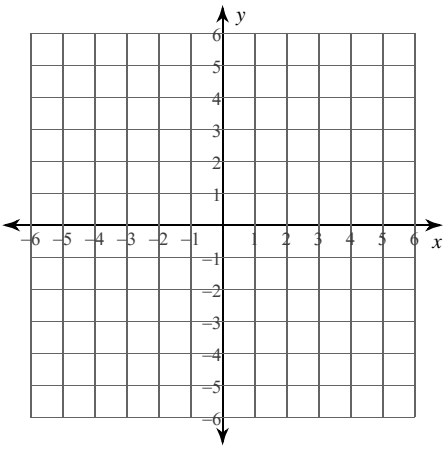

$x - y = -4$

3)

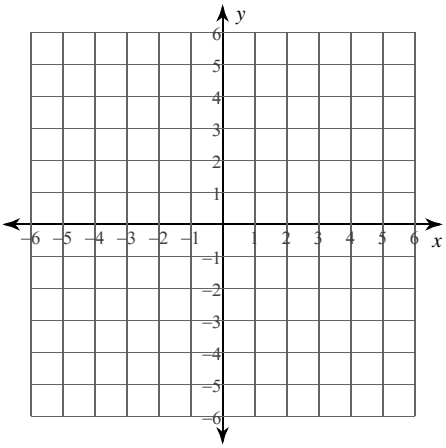

$3x - 4y = -8$

4)

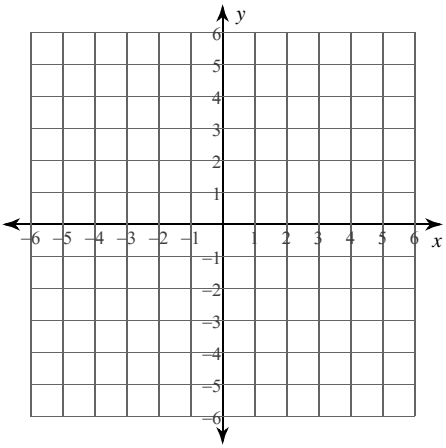

$5x - 4y = -8$

5)

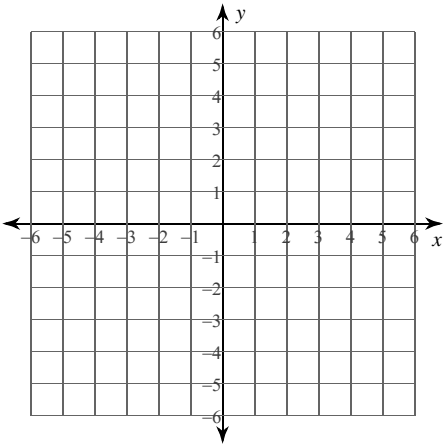

$x + y = -2$

6)

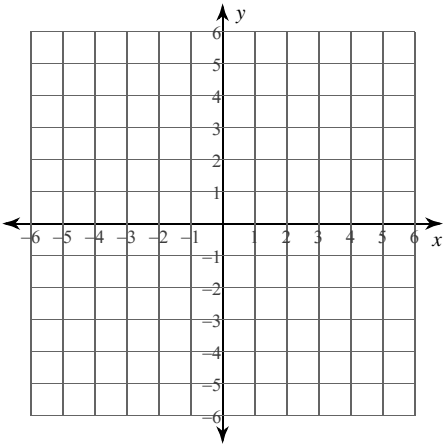

$3x - 4y = 4$

© 2017 Kuta Software LLC. All rights reserved. Made with Infinite Algebra 1.

7)

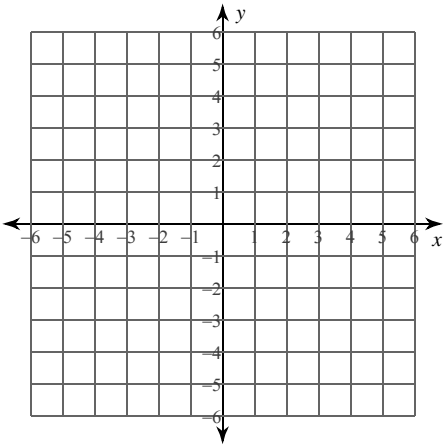

$x - y = 2$

8)

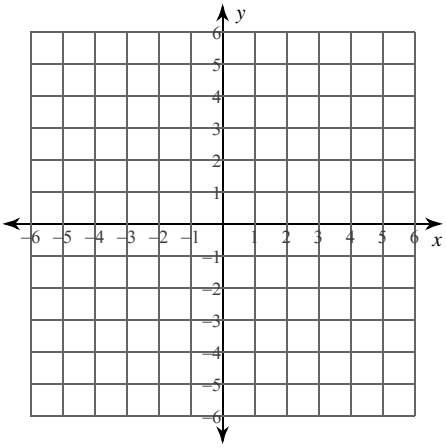

$y = -3$

9)

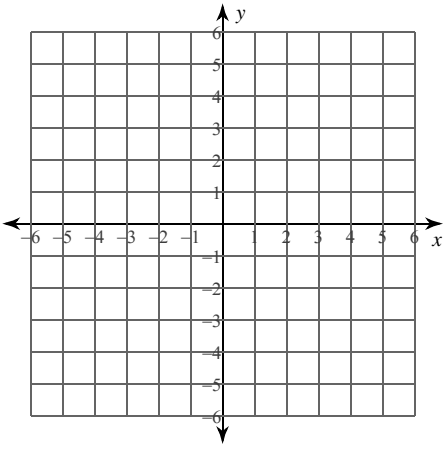

$x - y = 5$

10)

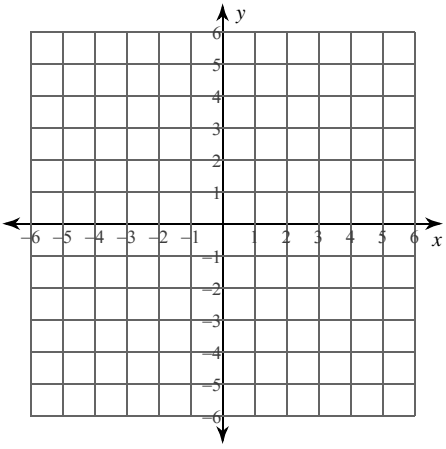

$3x - 2y = 6$

11)

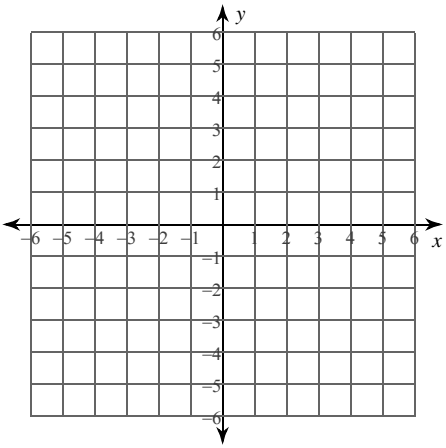

$x + y = 5$

12)

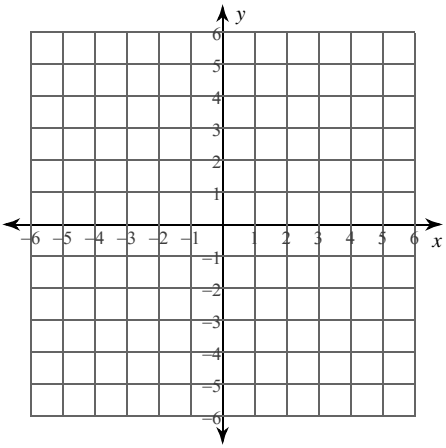

$x - y = -1$

© 2017 Kuta Software LLC. All rights reserved. Made with Infinite Algebra 1.